NAME: _____

Turramurra North
PUBLIC SCHOOL – 1914

EXPERIENCE TODAY INSPIRE TOMORROW

# Learning from Home

## Unit: 9

## Stage 2

# Year 3 and Year 4

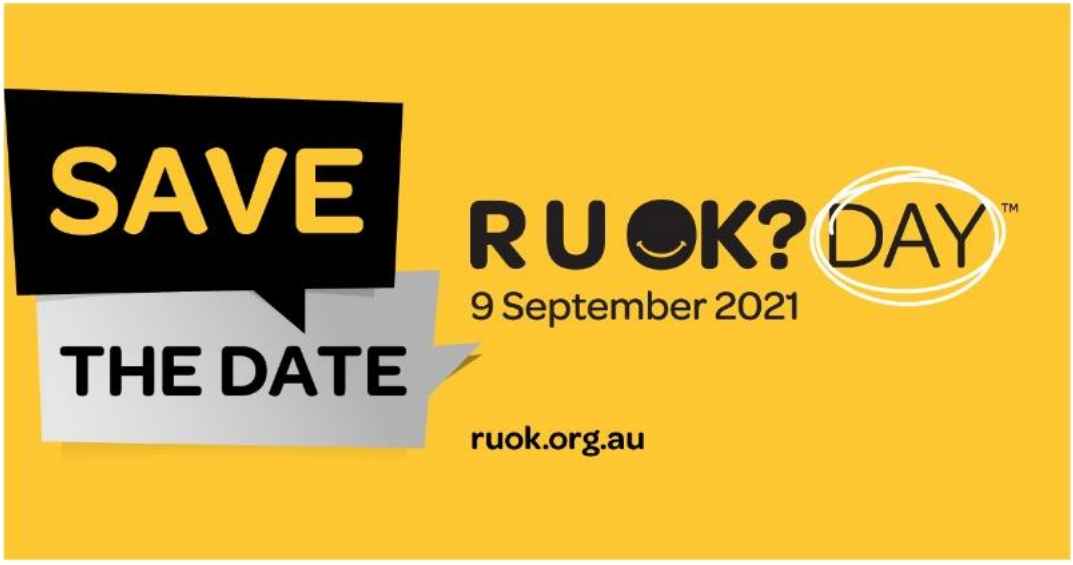


## Term 3 Week 9 2021

# Websites for Learning

- TNPS school website: https://turramurrn-p.schools.nsw.gov.au for our Learning From Home Packages.
- Department of Education *Learning from Home*: https://education.nsw.gov.au/teaching-and-learning/curriculum/learning-from-home

Should you need to contact your child's teacher please use the following emails:

| | | |
|---|---|---|
| 3R | Alex Atterton | alexandra.redford1@det.nsw.edu.au |
| 3H | Madi Hyde | Madison.hyde3@det.nsw.edu.au |
| 4H | Alex Hahlos | alexander.hahlos1@det.nsw.edu.au |

## R U OK? DAY

- How to be a Good Friend and ask R U OK? (K-6) https://www.youtube.com/embed/KEKhTSagJ3I
- Together it's OK! https://www.youtube.com/embed/09qk0lXTfi4
- Smiling Mind https://www.smilingmind.com.au/

## NEWS / EDUCATION

- Education Live videos https://education.nsw.gov.au/teaching-and-learning/learning-from-home/learning-at-home
- Squiz kids -https://www.squizkids.com.au/ A news podcast for 8-12 year olds.
- Scripture and ethics https://education.nsw.gov.au/covid-19/advice-for-families/schools-in-greater-sydney1#School7 Scroll down to the next heading SRE/SEE and click on the links for your child's appropriate scripture/ethics link

## ENGLISH

- Reading Eggs https://readingeggs.com.au/ login etc
- Typing club https://www.typingclub.com/ each class have their own links and students use their school log ins
- Visual writing prompts http://visualprompts.weebly.com/001.html a range of prompts for writing
- The School Magazine https://theschoolmagazine.com.au/explore - A collection of plays, poems, stories and comics.
- Premier's Reading Challenge 2021 Book List. https://online.det.nsw.edu.au/prc/booklist/home.html
- Wordshake https://learnenglishkids.britishcouncil.org/games/wordshake how many words can you find in 3 mins?
- Free Rice Word Game https://freerice.com/categories/english-vocabulary

## MATHEMATICS

- Mathletics https://www.mathletics.com/au/ Students have their Login details
- ABCya Number Games https://www.abcya.com/grades/4/numbers
- Transum https://www.transum.org/ Maths activities, puzzles, problems, visual aids, investigations and lots more.
- Figure This https://figurethis.nctm.org/index.html Maths challenges for kids and their families
- Funbrain – MathsZone https://www.funbrain.com/math-zone offers maths games
- Kids Maths Games https://www.kidsmathgamesonline.com/ offers maths games
- Math Game Time https://www.mathgametime.com/ offers maths games

## SCIENCE AND TECHNOLOGY

- Scratch https://scratch.mit.edu/ coding platform
- Sydney Observatory https://www.maas.museum/sydney-observatory/
- Hubble https://hubblesite.org/resource-gallery/learning-resources
- Windows to the Universe https://www.windows2universe.org/
- Questacon at home https://www.questacon.edu.au/discover/questaconathome Questacon activities

## HSIE – HISTORY AND GEOGRAPHY

- ABC Splash – Space https://education.abc.net.au/home#!/topic/496370/space-and-our-solar-system
- Ducksters https://www.ducksters.com
- Nature lesson in Bobbin Head NP https://sites.google.com/education.nsw.gov.au/lessons-in-nature/home

## CREATIVE ARTS

- The Arty Teacher https://theartyteacher.com/online-art-games-for-the-art-classroom/ games and online lessons.
- Sydney Opera house for kids https://www.sydneyoperahouse.com/digital/for-the-kids.html

## PERSONAL DEVELOPMENT / HEALTH / PHYSICAL EDUCATION

- Health Activities and articles https://kidshealth.org/en/kids/
- PE workouts to do at home https://darebee.com/workouts.html
- Cyber Safety- Your Personal Information Online https://www.esafety.gov.au/educators/classroom-resources/hectors-world/your-personal-information-online

# 4H Zoom Classes
# WEEK 9 TERM 3 2021

**PLEASE NOTE THE CHANGE FOR *Wellbeing Wednesday*.**

- **On Wednesday students will participate in a range of wellbeing activities outlined in their Learning from Home package.**

| | Zoom Meeting ID | | Zoom Meeting Password | |
|---|---|---|---|---|
| | Morning am | Afternoon pm | Morning am | Afternoon pm |
| Monday 6/9/21<br>Tuesday 7/9/21<br>Thursday 9/9/21<br>Friday 10/9/21 | 681 4731 3480 | 651 8452 2910 | 462833 | 028948 |
| Wednesday 8/9/21 | Wellbeing activities as outlined in the Learning from Home Pack<br>(No Zoom classes today) | | | |

Students need to access Zoom via https://nsweducation.zoom.us/ and are required to use their **DoE student portal login** to gain access. **The DoE user ID and DoE password will be the same as last week.**

**Monday 6/9/21, Tuesday 7/9/21, Thursday 9/9/21, Friday 10/9/21**

| Time | Class |
|---|---|
| 9.30am | KK & KW & 5T & 6B |
| 10.30am | 1F & 1W & 2M & 2R |
| 11.30am | 3R & 3H & 4H |
| 12.15pm | KK & KW & 5T & 6B |
| 1.30pm | 1F & 1W & 2M & 2R |
| 2.15pm | 3R & 3H & 4H |

# Week 9 Term 3 – Learning from Home Stage 2 Year 3 and 4

You may need help from a parent/carer and possibly resources from your teacher.

**Two activities have been selected for feedback. They are highlighted on the timetable. The feedback tasks will be shared via Seesaw. See the task for more details.**

| | Monday | Tuesday | Wednesday | Thursday | Friday |
|---|---|---|---|---|---|
| **Morning** | **Spelling**<br>**Reading**<br>**Writing** | **Spelling**<br>**Reading**<br>**Writing** | **Spelling**<br>**Reading**<br>**Writing** | **Spelling**<br>**Reading**<br>**Writing** | **Spelling**<br>**Reading**<br>**Writing** |
| **Break** | Break | Break | Break | Break | Break |
| **Middle** | **ZOOM 11:30am**<br>**Mathematics** | **ZOOM 11:30am**<br>**Mathematics** | **No ZOOM**<br>**Mathematics** | **ZOOM 11:30am**<br>**Mathematics** | **ZOOM 11:30am**<br>**Mathematics** |
| **Break** | Break | Break | Break | Break | Break |
| **Afternoon** | **Science**<br>**ZOOM 2:15pm** | **Art**<br>**ZOOM 2:15pm** | **Wellbeing Time**<br>**No ZOOM** | **PDHPE**<br>**ZOOM 2:15pm** | **Funday**<br>**ZOOM 2:15pm** |

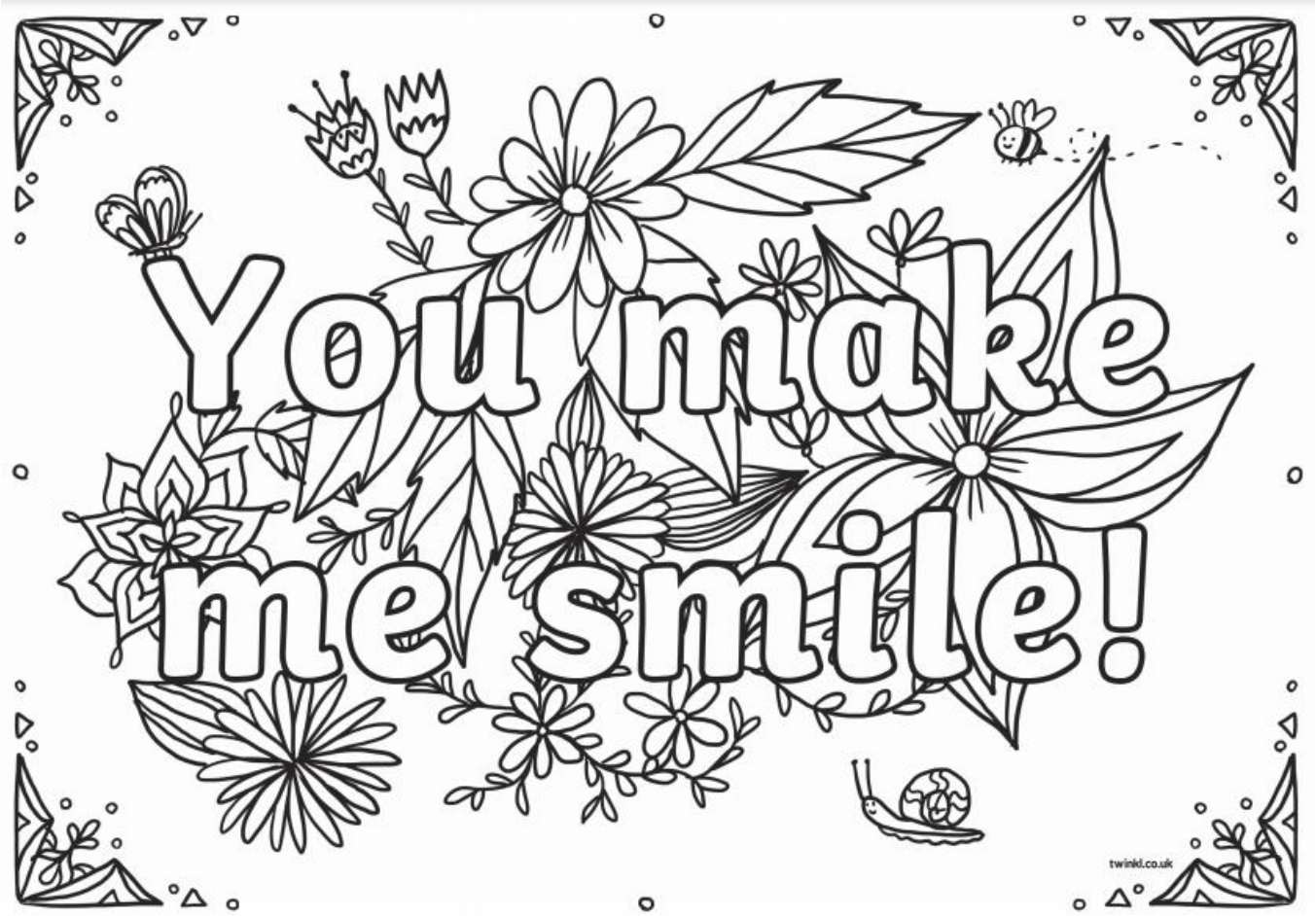

# Week 9 Term 3 – Spelling

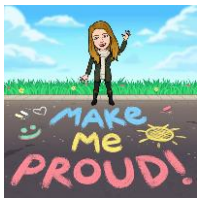


## Year 3 Spelling Words

| **oo u**<br>b**oo**k b**u**sh | | *based on weekly focus in other KLAs* |
|---|---|---|
| **Core:** | **Extension:** | **Theme** |
| look | brook | podcast |
| good | bullet | structure |
| took | bulletin | topic |
| book | bulldozer | theme |
| put | bullock | record |
| pull | butcher | patterns |
| full | childhood | odd |
| foot | cushion | even |
| could | driftwood | diagram |
| would | footpath | symbol |
| should | kookaburra | |
| push | lambswool | **Demon** |
| bush | likelihood | likelihood |
| putting | neighbourhood | sootiness |
| goodbye | pudding | bullying |
| woman | pulley | fulfilment |
| wood | sugar | cooperate |
| hook | understood | buffoonery |
| shook | wolf | tandoori |
| stood | woollen | pincushion |
| couldn't | | misunderstood |
| wouldn't | | seismologist |
| shouldn't | | |
| unhook | | |
| wooden | | |

## Year 4 Spelling Words

| **oo u**<br>b**oo**k b**u**sh | | *based on weekly focus in other KLAs* |
|---|---|---|
| **Core:** | **Extension:** | **Theme** |
| pull | ambush | podcast |
| pulling | bulldozer | structure |
| push | bulletin | topic |
| pushing | bullion | theme |
| bush | bullocky | record |
| could | bushel | patterns |
| would | butcher | odd |
| should | courier | even |
| stood | cuckoo | diagram |
| hood | cushion | symbol |
| crook | footloose | |
| woman | fulfilment | **Demon** |
| couldn't | kookaburra | cooperation |
| wouldn't | likelihood | pulleys |
| shouldn't | rookery | courier |
| wooden | rookie | chequebook |
| goodbye | sugar | wolverine |
| cookbook | understood | tortoise |
| footpath | whoosh | cushioned |
| bookcase | wolves | macaroon |
| bushfire | | reciprocity |
| babyhood | | maroon |
| childhood | | |
| manhood | | |
| womanhood | | |

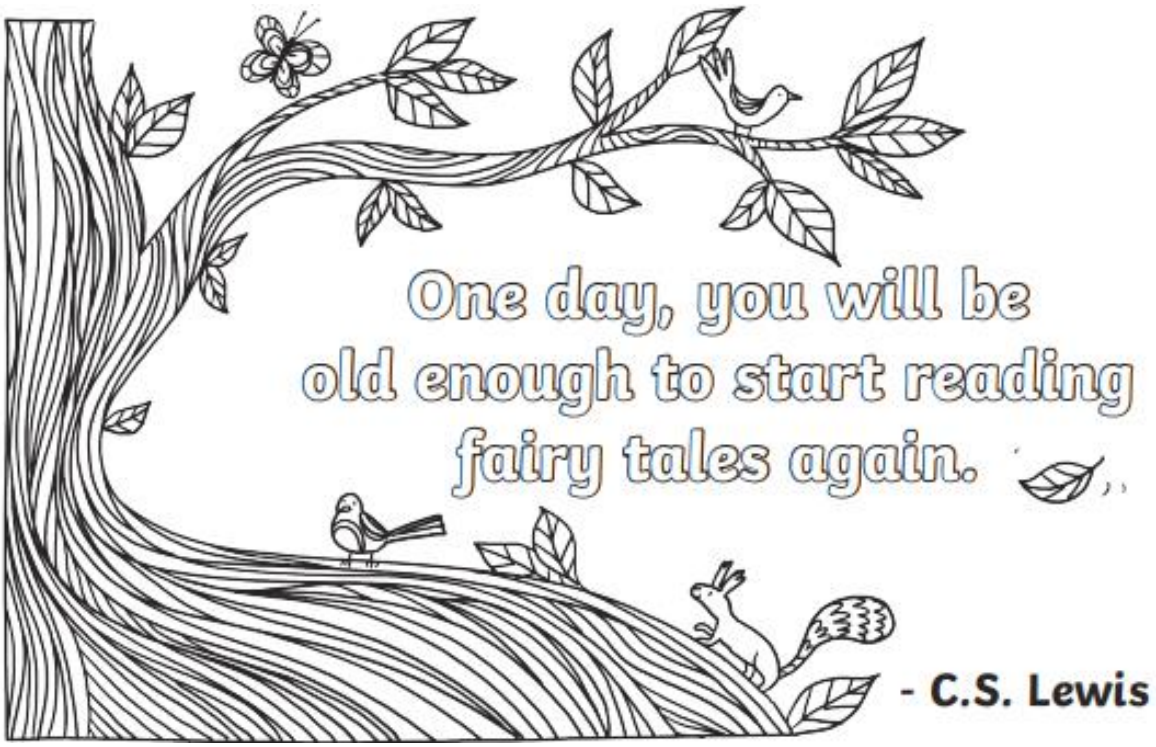

# MONDAY - English

## Spelling

- Ask a family member to **pre-test** you from the weekly spelling lists. If a family member can't help you, choose words that you find tricky.
- **Choose** up to 15 spelling words to create your personal list from the words that you spelt incorrectly in the pre-test.
- Complete the Core Word Find-a-Word. Words are taken from the Year 3 and Year 4 Core Lists.

| | | | | | | | | | | | | | | | | | | | | | | |
|---|---|---|---|---|---|---|---|---|---|---|---|---|---|---|---|---|---|---|---|---|---|---|
| X | S | U | L | N | K | W | O | K | O | O | H | S | W | O | U | L | D | N | T | W | G | P |
| X | U | G | N | I | T | T | U | P | H | F | N | A | M | O | W | P | Q | A | W | Z | N | U |
| G | N | W | O | O | D | P | T | N | D | L | U | O | W | I | X | A | S | Y | O | T | E | T |
| O | H | R | M | T | D | P | U | Y | D | C | J | K | O | O | R | C | M | M | U | S | D | F |
| O | O | B | W | N | O | W | U | L | O | F | H | W | P | S | T | O | O | D | L | H | O | U |
| D | O | U | T | D | O | X | O | L | L | G | N | I | H | S | U | P | Y | Y | D | O | O | L |
| B | K | S | N | L | G | R | Z | M | L | I | E | I | L | B | B | T | L | Q | F | U | W | L |
| Y | Q | H | D | U | B | U | S | H | A | D | N | J | Z | D | I | A | O | X | A | L | T | J |
| E | D | F | L | O | N | A | M | O | W | N | Y | G | J | K | H | K | B | O | C | D | L | F |
| T | O | I | U | H | W | H | P | U | S | H | H | R | S | B | S | O | K | Y | K | J | L | O |
| N | O | R | O | S | E | O | V | N | E | D | O | O | W | O | K | O | O | H | H | K | U | O |
| D | H | E | C | G | D | O | O | T | S | Q | V | X | O | B | U | S | H | D | A | O | P | T |
| L | N | B | O | O | K | C | A | S | E | C | O | U | L | D | K | O | O | B | K | O | O | C |
| U | A | S | L | O | O | K | T | N | D | L | U | O | H | S | I | H | O | O | D | B | G | D |
| O | M | U | Q | L | D | L | U | O | W | O | F | G | O | O | D | B | Y | E | C | R | B | R |
| C | P | U | S | H | D | L | U | O | C | N | U | H | T | A | P | T | O | O | F | O | B | D |

Find the following words in the puzzle.
Words are hidden ↑ ↓ → ← and ↘ .

| | | | | |
|---|---|---|---|---|
| BABYHOOD | COULDN'T | HOOK | PUTTING | WOMANHOOD |
| BOOK | CROOK | LOOK | SHOOK | WOOD |
| BOOKCASE | FOOT | MANHOOD | SHOULD | WOODEN |
| BUSH | FOOTPATH | PULL | SHOULDN'T | WOULD |
| BUSHFIRE | FULL | PULLING | STOOD | WOULDN'T |
| CHILDHOOD | GOOD | PUSH | TOOK | |
| COOKBOOK | GOODBYE | PUSHING | UNHOOK | |
| COULD | HOOD | PUT | WOMAN | |

# Reading

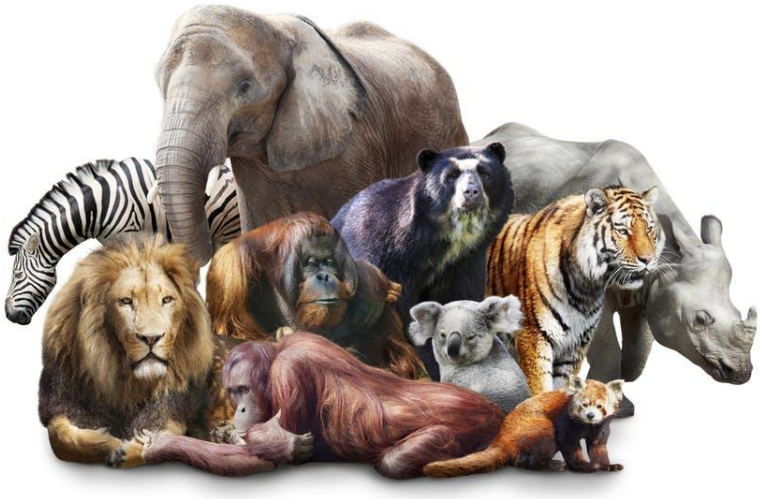

- **Read → Mammals** and use the words to fill in the missing information.
  Choose either Sheet A **or** Sheet B

  **Optional:** choose a fast finisher activity to complete. You can post this on Seesaw.

**Here are some words to <u>practise</u> before you read**

| | | | | |
|---|---|---|---|---|
| **mammals** | **vertebrates** | **infants** | **Monotremes** | **Placental** |
| **Marsupial** | **pouch** | **Monotreme** | **Four-chambered** | **intelligent** |

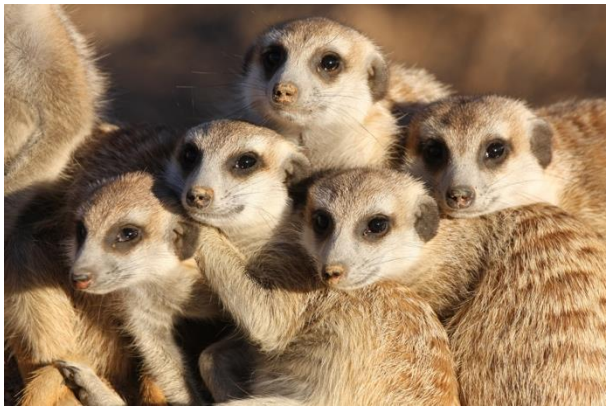

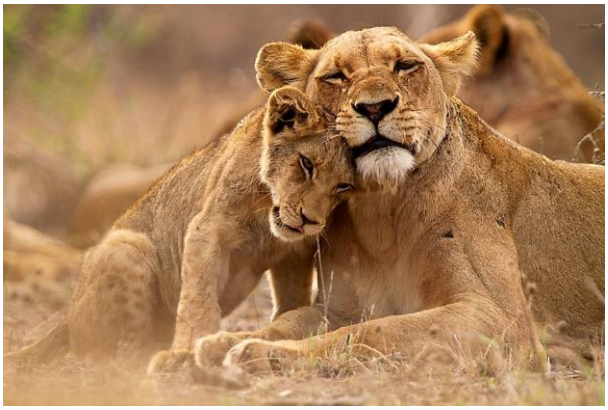

Sheet A

# Mammals

Use the following words to fill in the missing information. You have been given the beginning letter of each of the missing words.

| | | | | |
|---|---|---|---|---|
| skin | live | pouch | breathe | warm-blooded |
| babies | feed | developed | water | growing |

All mammals are w_____ vertebrates, which means they all have a backbone. They all f_____ on milk from their mothers when they are infants, they're all hairy, except for the mammals that live in w_____, they all have lungs to b_____ and all, except for the monotremes, give birth to live young.

There are three main groups of mammals on the earth:

- Placental mammals: They have l_____ births of fully developed b_____.
- Marsupial mammals: They have live births but the baby is not fully d_____ and needs to finish g_____ in the mother's p_____, where they drink her milk.
- Monotreme mammals: They are egg-laying mammals who still feed their babies milk, which is licked from their s_____.

## Did you know?

- Most mammals are hairy.
- Mammals look after their babies until they are old enough to look after themselves.
- All mammals have a backbone, a four-chambered heart and breathe air through lungs.
- Mammals are more intelligent than other groups of animals.
- All mammals are fed on their mother's milk when they are babies.
- Mammals are warm-blooded. Most mammals keep their body temperature at around 36 degrees.

## Fast Finisher Activities

- Use the word 'mammal' and create an acrostic poem. Illustrate your poem.
- Create a word search using all the words that are associated with mammals.
- Draw your favourite mammal. Write all the nouns and adjectives you would use to describe your chosen mammal.
- Write about a strange mixed-up mammal. For example, maybe a mixture of a kangaroo and a dolphin. Write about its adventures and what it would do during a normal day.

Sheet B

# Mammals

Use the words below to fill in the missing information. Only one word from each box will fit!

| | | | | |
|---|---|---|---|---|
| sleep<br>eat<br>breathe | enveloped<br>reveloped<br>developed | babies<br>Badies<br>bubies | eyes<br>feet<br>skin | trees<br>water<br>air |
| cold-blooded<br>cool-blooded<br>warm-blooded | feed<br>fed<br>food | eating<br>growing<br>reading | basket<br>purse<br>pouch | dead<br>egg<br>live |

All mammals are _____ vertebrates, which means they all have a backbone. They all _____ on milk from their mothers when they are infants, they're all hairy, except for the mammals that live in _____, they all have lungs to _____ and all, except for the monotremes, give birth to live young.

There are three main groups of mammals on the earth:

- Placental mammals: They have _____ births of fully developed _____.
- Marsupial mammals: They have live births but the baby is not fully _____ and needs to finish _____ in the mother's _____, where they drink her milk.
- Monotreme mammals: They are egg-laying mammals who still feed their babies milk, which is licked from their _____.

## Did you know?

- Most mammals are hairy.
- Mammals look after their babies until they are old enough to look after themselves.
- All mammals have a backbone, a four-chambered heart and breathe air through lungs.
- Mammals are more intelligent than other groups of animals.
- All mammals are fed on their mother's milk when they are babies.
- Mammals are warm-blooded. Most mammals keep their body temperature at around 36 degrees.

## Fast Finisher Activities

- Research different mammals. Put the mammals that you find into these categories: mammals that live in trees, mammals that live in water, mammals that live on land, mammals that live underground and mammals that fly. Try to find at least five mammals to go under each heading. Illustrate your answers.
- You want to convince your parents to buy you a pet kangaroo. Give your reasons as to why they should buy one for you. Try to be as persuasive as you can!

Space to complete the fast finisher activities

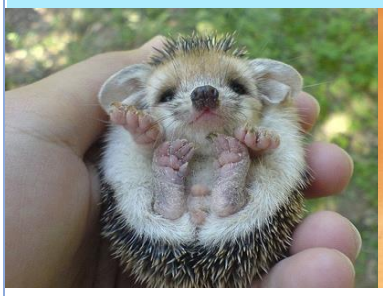
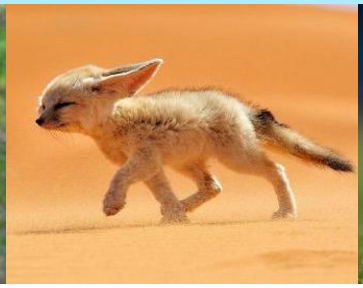
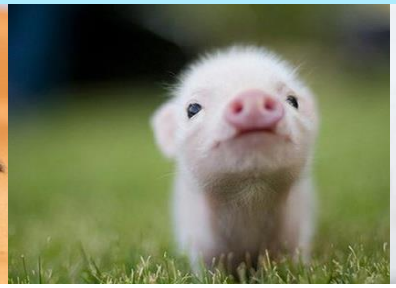
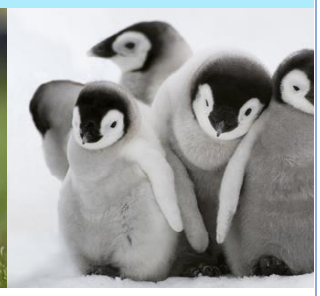

Optional

Name_____

Link the letters to make words! Each word must be 3 letters or longer.
You may not use proper nouns, abbreviations, or contractions.

# Boggle

| | | | |
|---|---|---|---|
| T | G | A | S |
| W | I | T | H |
| A | S | E | Y |
| L | E | U | G |

3 letter words = 1 point
4 letter words = 2 points
5 letter words = 3 points
6 letters or more = 5 points

My Points_____

# Writing

## Mindfulness Monday

Choose one of the activities below to complete ☺

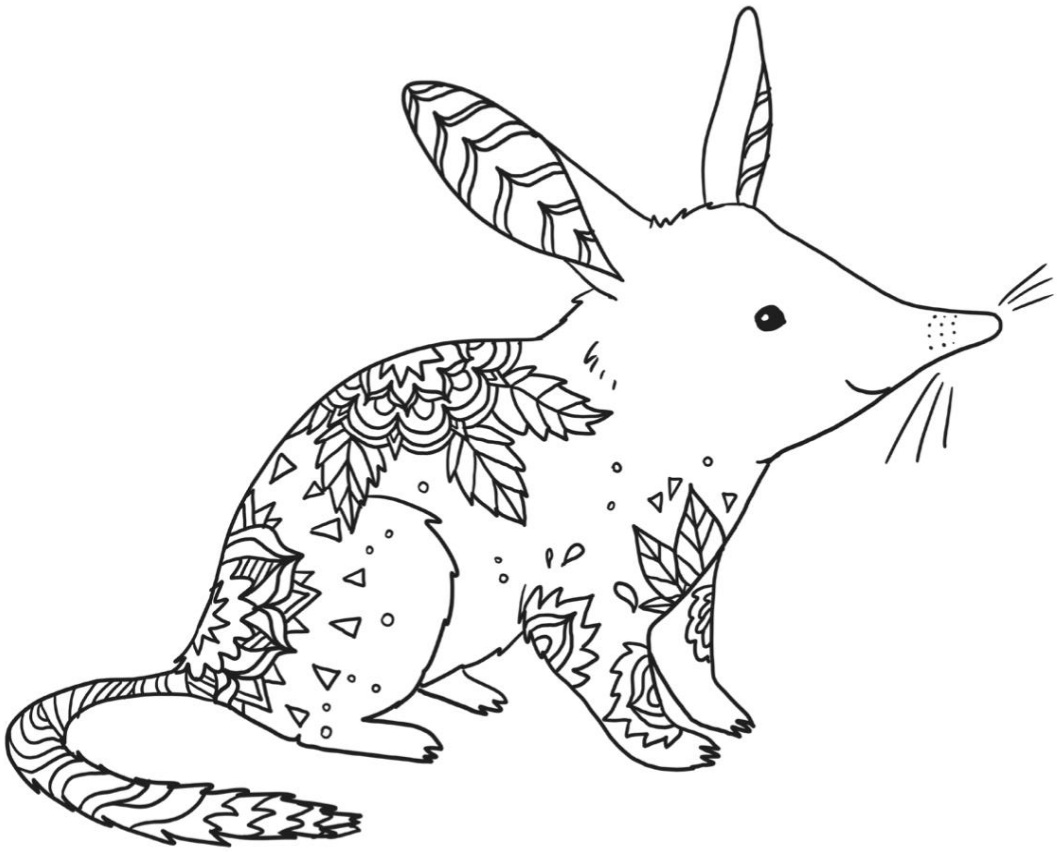

| Handwriting | Drawing | Monday Movement |
|---|---|---|
| **Handwriting time!**<br><br>Practise your neat handwriting by completing the worksheet below.<br><br>**Optional:** you can colour in the Bilby if you like | **Let's draw a Mammal!**<br><br>Choose one of the following *Art for Kids Hub* directed drawing:<br><br>- **How to draw a Cartoon Koala** https://www.youtube.com/embed/hAstcVv9lfI<br>- **How to draw a Dachshund** https://www.youtube.com/embed/j7CjkMtWJrw<br>- **How to draw a Baby Deer** https://www.youtube.com/embed/-keiXftims4<br><br>Or maybe you want to choose your own mammal to draw. | **Have you ever heard of an AMRAP?**<br><br>AMRAP stands for 'As Many Rounds As Possible.' Set a timer and challenge yourself to see how many rounds of the workout (on the next page) you can complete with that time. Choose to set your timer on green, orange or red.<br><br>**Green: 5 minutes**<br><br>**Orange: 8 minutes**<br><br>**Red: 10 minutes**<br><br> 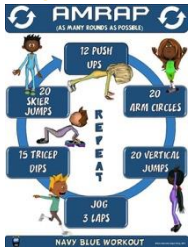 <br>**Challenge:** make up your own AMRAP for your friends to follow. Post it on Seesaw for your friends and teachers to follow. |

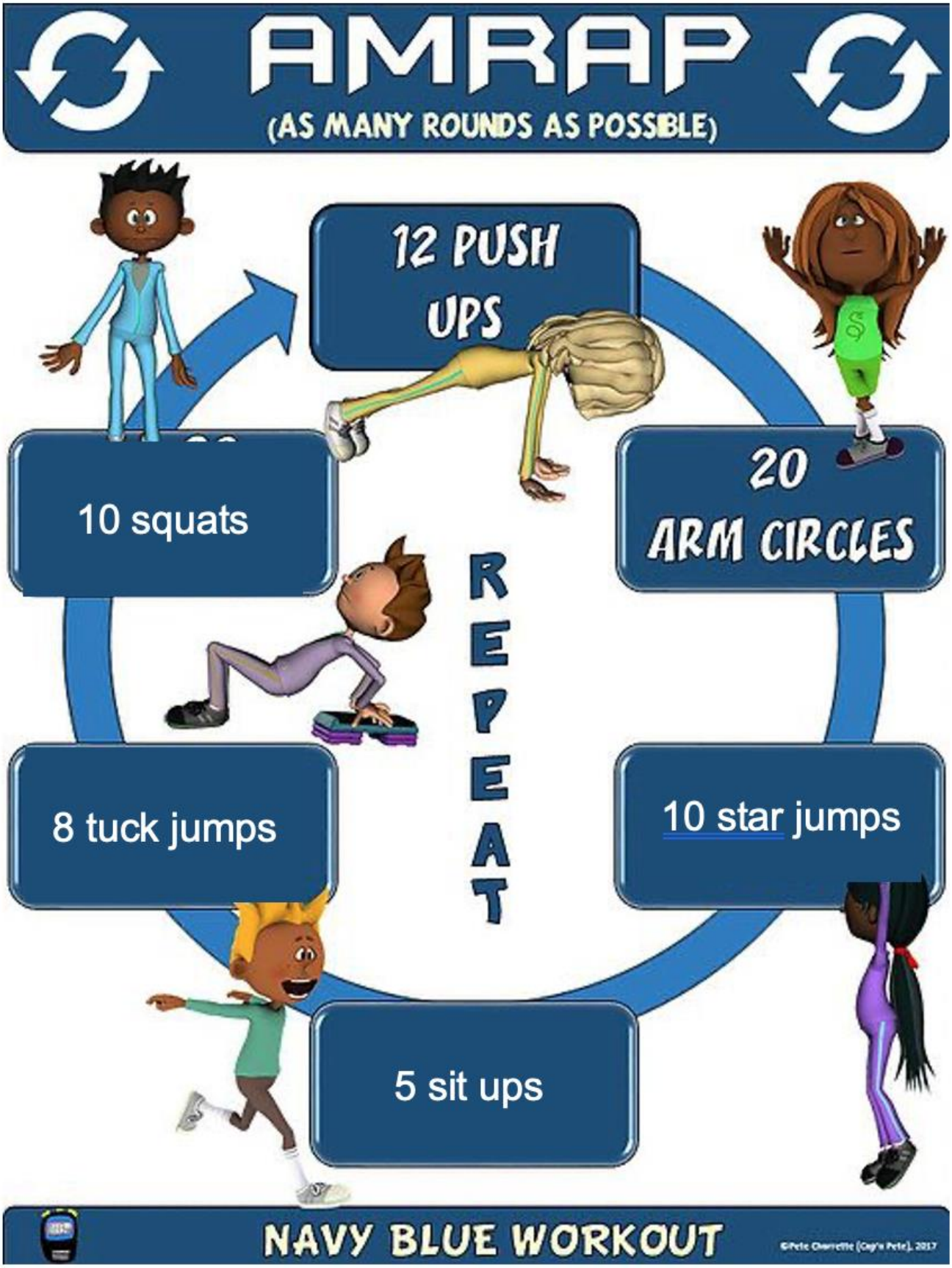
AMRAP
(AS MANY ROUNDS AS POSSIBLE)
12 PUSH UPS
20 ARM CIRCLES
10 star jumps
5 sit ups
8 tuck jumps
10 squats
REPEAT
NAVY BLUE WORKOUT
©Pete Chercelle (Cap'n Pete), 2017

# Bilby

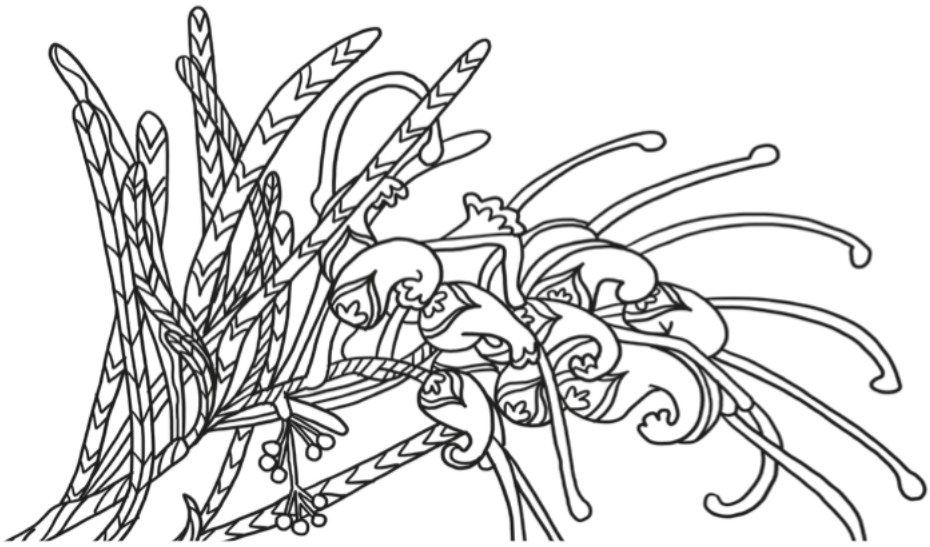

The bilby is a small marsupial found in the desert areas of north-west Western Australia, the Northern Territory and south-western Queensland. They are expert diggers, making burrows up to two metres in depth. Bilbies are omnivores and eat a wide range of food; however, they don't drink water regularly as they get the moisture they need from their food. The number of bilbies has dropped dramatically due to their habitat being destroyed and hunting. They are listed as an endangered species.

# MONDAY - Mathematics

## Minute Maths

| | |
|---|---|
| 6 × 0 = _____ | 6 × ☐ = 0 |
| 6 × 1 = _____ | 6 × ☐ = 6 |
| 6 × 2 = _____ | 6 × ☐ = 12 |
| 6 × 3 = _____ | 6 × ☐ = 18 |
| 6 × 4 = _____ | 6 × ☐ = 24 |
| 6 × 5 = _____ | 6 × ☐ = 30 |
| 6 × 6 = _____ | 6 × ☐ = 36 |
| 6 × 7 = _____ | 6 × ☐ = 42 |
| 6 × 8 = _____ | 6 × ☐ = 48 |
| 6 × 9 = _____ | 6 × ☐ = 54 |
| 6 × 10 = _____ | 6 × ☐ = 60 |
| 6 × 11 = _____ | 6 × ☐ = 66 |
| 6 × 12 = _____ | 6 × ☐ = 72 |

# What Are Growing Patterns? (Recap)

Patterns can be repeating;

- Like this

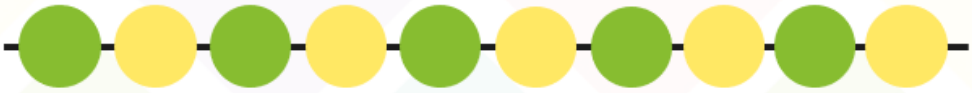

- Or this

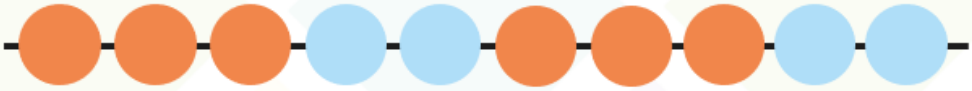

- Or this

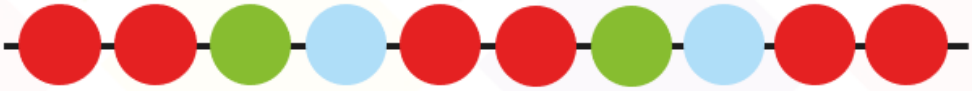

**Repeating patterns stay the same each time it repeats – nothing is added.**

# What Are Growing Patterns? (Recap)

Or patterns can grow;

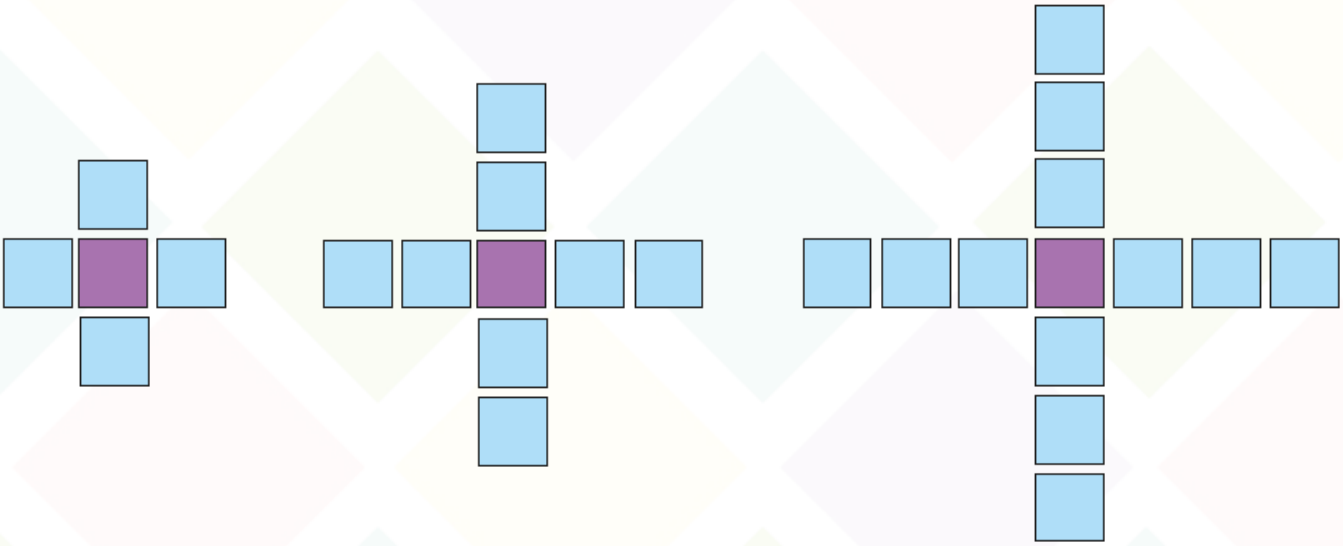

- Like this

Level 1:

## Number Patterns

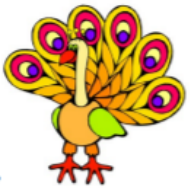

Write the numbers that come next.

1. 1, 3, 5, 7, 9, _____, _____, _____ ...

2. 2, 4, 6, 8, 10, _____, _____, _____ ...

3. 24, 34, 44, 54, _____, _____, _____ ...

4. 3, 6, 9, 12, 15, _____, _____, _____ ...

5. 35, 40, 45, 50, _____, _____, _____ ...

6. 11, 22, 33, 44, _____, _____, _____ ...

7. 9, 19, 29, 39, _____, _____, _____ ...

Level 2:

## Repeating Patterns

Look at the patterns in each row. Fill in the blanks by drawing the shapes that continue the pattern.

a. □○○□□○□○○□ ___ ___ ___

b. ⇧⇧⇩⇩⇧⇩⇧⇩⇧⇧⇩⇩⇧⇩ ___ ___ ___

c. ABACADAEAFA ___ ___ ___

d. ◊⬡○◊◊⬡⬡○○◊◊◊ ___ ___ ___

e. 123321123 32 ___ ___ ___

Level 3: Extension

# Picture Patterns

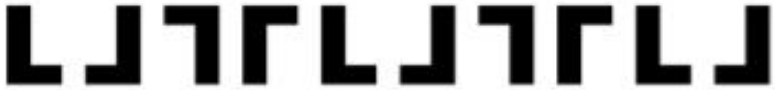

Continue the patterns and answer the questions.

_____ _____

What will the 13th shape in this pattern be? _____

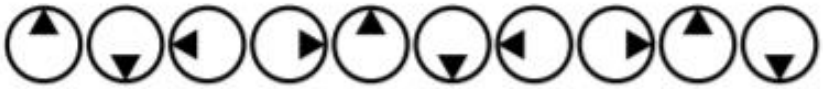

_____ _____

What will the 17th shape in this pattern be? _____

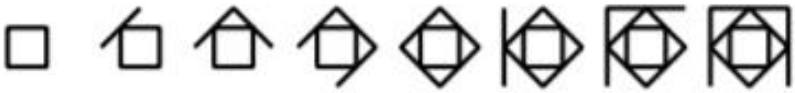

_____ _____

What will the 12th shape in this pattern be? _____

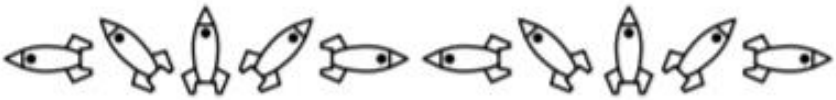

_____ _____

What will the 15th shape in this pattern be? _____

# Patterns: Zoom Lesson 11:30am till 12pm

**Success Criteria**

I can find the next term in a number pattern

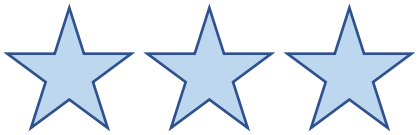

Numbers are written and counted in sequence. The sequence can:

- be infinite (go on forever) 997, 998, 999, 1000, …
- go forwards 501, 502, 503, 504, …
- go backwards 400, 399, 398, 397, …
- start at any number 877, 878, 879, 880, …
- be a skip or alternate pattern 105, 110, 115, 120, … or 1, 2, 1, 2,

**Warm up:**

## Number Patterns

1. Examine the number pattern below.

**10, 18, 26, 34, 42 ...**

Write the next three numbers in the pattern. _____, _____, _____

How do you know which numbers came next?

_____

_____

2. Examine the number pattern below.

**61, 55, 49, 43, 37 ...**

Write the next three numbers in the pattern. _____, _____, _____

How do you know which numbers came next?

_____

_____

3. Examine the number pattern below.

**56, 67, 78, 89, 100 ...**

Write the next three numbers in the pattern. _____, _____, _____

How do you know which numbers came next?

_____

_____

# Identifying Rules

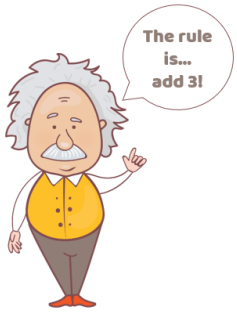


To know the **rule** in a number pattern, we need to:

- look at the next numbers in the sequence

  30 ➡ 33 ➡ 36 ➡ 39

- count the difference between the numbers

  30 —3→ 33 —3→ 36 —3→ 39

- identify if the difference between the numbers increases or decreases.

  30 —add 3→ 33 —add 3→ 36 —add 3→ 39

Use the rule to help you complete the number patterns.

14, 18, 22, _____ , _____ , _____ Rule: _____

28, 26, 24, _____ , _____ , _____ Rule: _____

65, _____ , 75, 80, _____ , _____ Rule: _____

150, 145, _____ , 135, _____ , _____ Rule: _____

36, 30, 24, _____ , _____ , _____ Rule: _____

90, _____ , 96, 99, _____ , _____ Rule: _____

201, 211, 221, _____ , _____ , _____ Rule: _____

77, 66, 55, _____ , _____ , _____ Rule: _____

**Brain Melt:**

**1,203 , 1,624 , 2,045 , 2,466 ...**

What rule does this pattern follow? _____

Write the next three numbers in the pattern. _____, _____

If the pattern continues, what will the 10th number in the sequence be? _____

## Multi-step rules

Some number patterns can be formed with two operations each time.

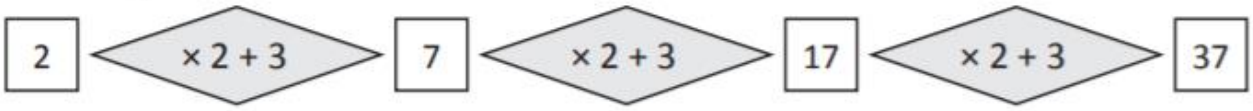

*For example:*

The rule is to multiply by 2 and add 3 each time.

**5**

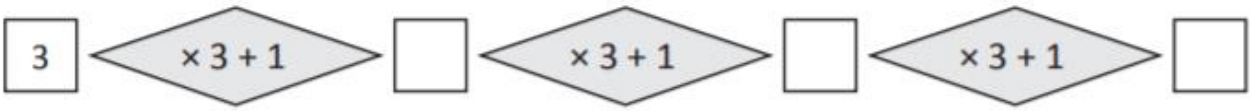

**Complete these number patterns, by following the rules written in the diamond shapes. Describe the rule underneath.**

The rule is _____

**6** **Roll a die to make the starting number. Continue the sequence by following the rule:**

**a** Rule: × 1 + 3

| | | | | | | | |
|---|---|---|---|---|---|---|---|
| | | | | | | | |

**b** Rule: × 2 + 1

| | | | | | | | |
|---|---|---|---|---|---|---|---|
| | | | | | | | |

**c** Rule: × 2 + 4

| | | | | | | | |
|---|---|---|---|---|---|---|---|
| | | | | | | | |

## Patterns Challenge:

**Look carefully at these number pattern grids. There are four rules: across, down, and along each diagonal.**

**a**

| | | | |
|---|---|---|---|
| 15 | | | |
| | 26 | 27 | |
| | | | 38 |
| | | 47 | |

**b**

| | | | |
|---|---|---|---|
| 32 | | | 41 |
| | 41 | 44 | |
| | 47 | | 53 |
| 50 | | 56 | |

# MONDAY – Science

## How does erosion change the Earth's surface?

Last week we learnt a lot about weathering which is the process where rocks are broken down by the Sun, wind and water.

Weathering can be categorised into two categories:

1. Chemical weathering: dissolving and oxidation
2. Physical weathering: water & ice, abrasion and biological (plants & animals)

**This week we are learning about erosion. Watch the videos and read the information below**

| https://www.youtube.com/embed/R-Iak3Wvh9c | https://www.youtube.com/embed/YETdZyZI6es |
|---|---|

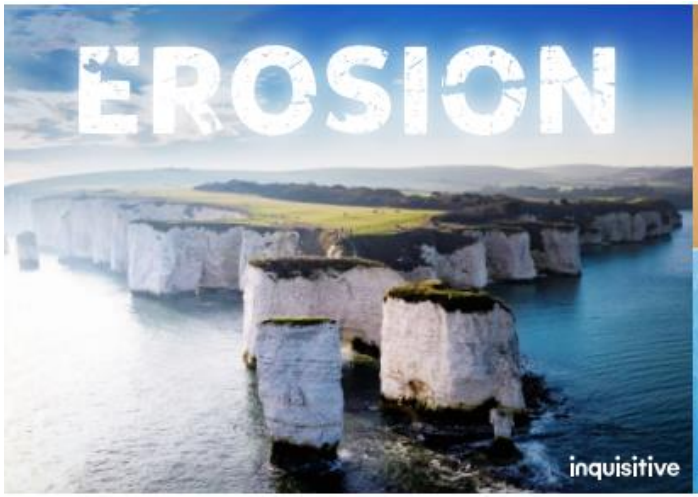


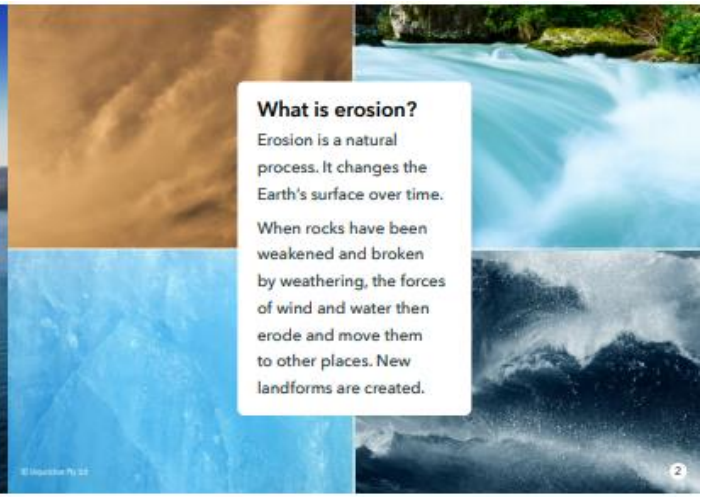


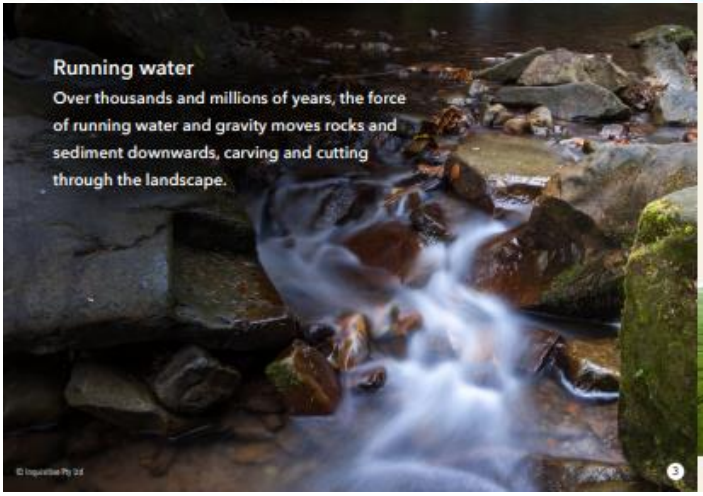


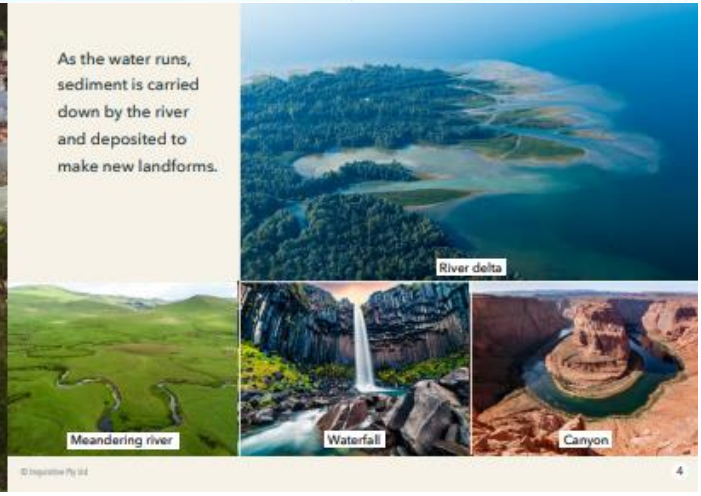

## Moving ice

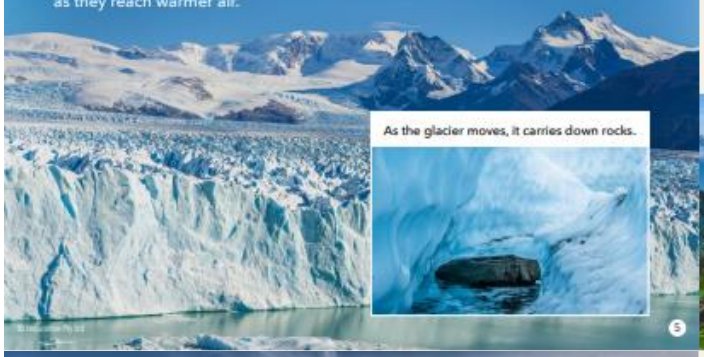

In cold, mountainous areas, falling snow hardens into solid ice creating a glacier. Gravity slowly pulls these huge pieces of ice downwards. Glaciers melt as they reach warmer air.

During very cold periods called ice ages, most of the Earth was covered in glaciers. The last ice age ended 12 000 years ago.

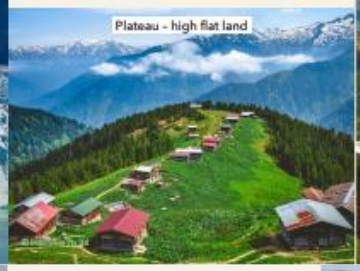

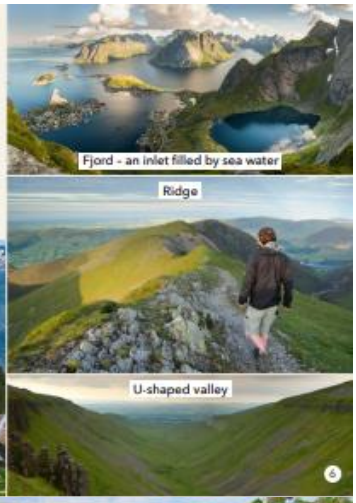

As the ice melted, new landforms were created.

## Smashing waves

A coastline is formed when the land meets the sea. Coasts are always changing. The push and pull of the tides and powerful waves erode the beaches and cliffs.

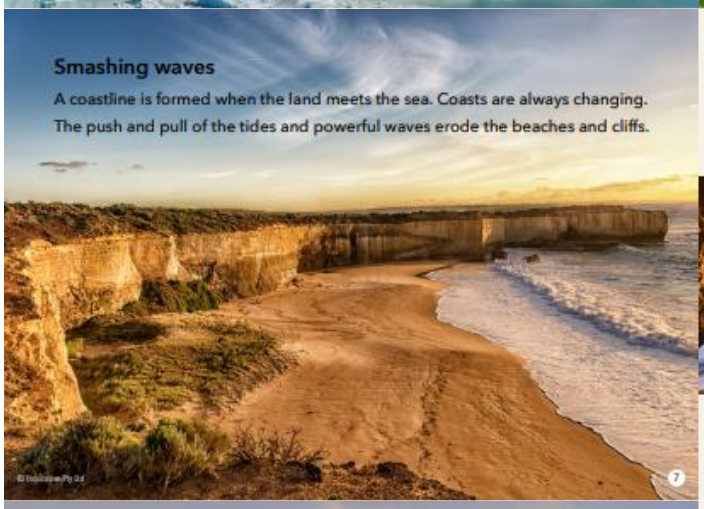



As the sea erodes the land, coastal landforms are created.

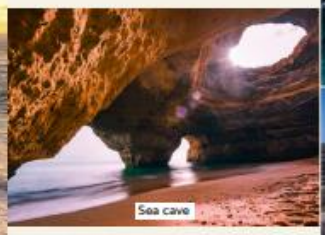


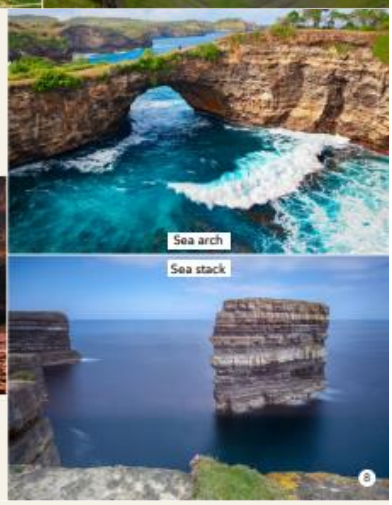




## Carving wind

Dry areas are eroded by strong winds.

Whipped up by the heat of the Sun, massive dust storms carry billions of grains of rock and sand.

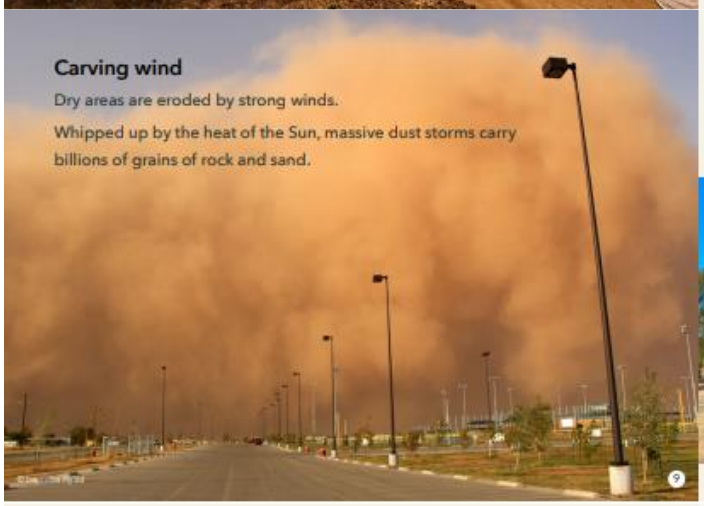



The wind shapes and carves amazing desert landforms.

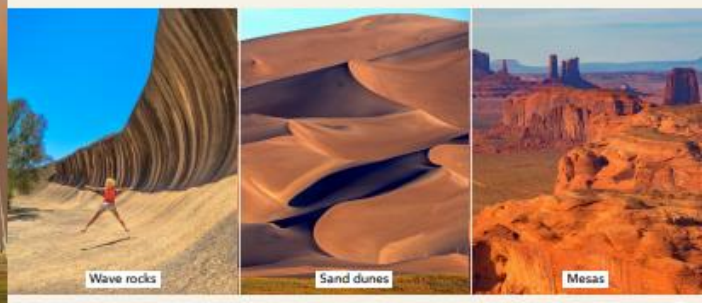




## Sudden erosion

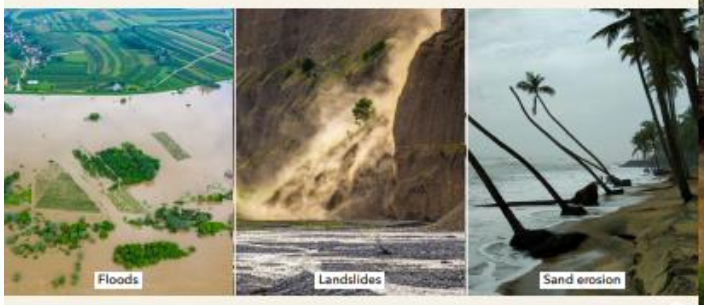

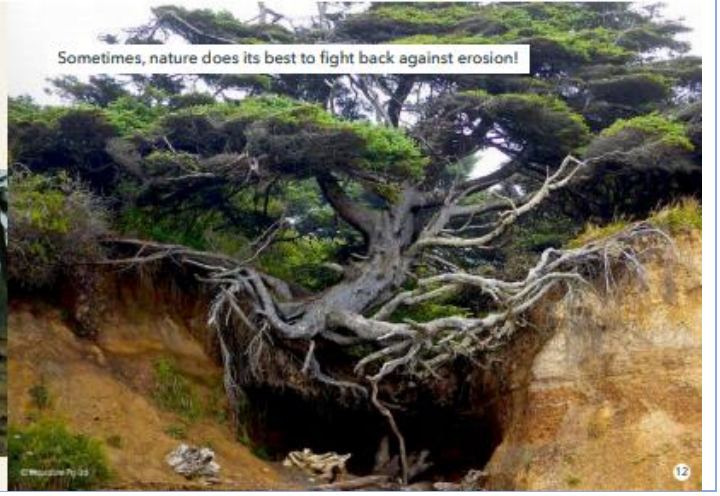

When there are storms and floods, erosion of the land can happen suddenly and dramatically.

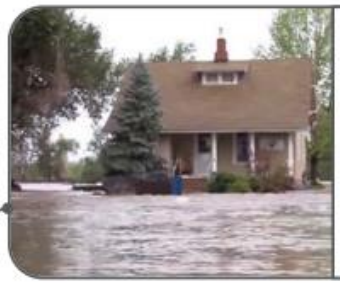

Match the labels and scenes. Describe the action and what kind of erosion it causes.

Whirly whirly

Flash flood

Landslide

Storm surge

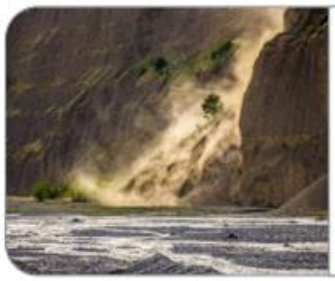

I think a flash flood is caused by a lot of rain falling quickly. It will erode away soil, rocks and plants, and can damage houses.

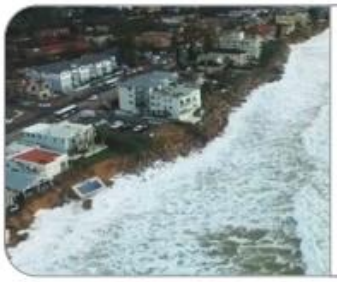

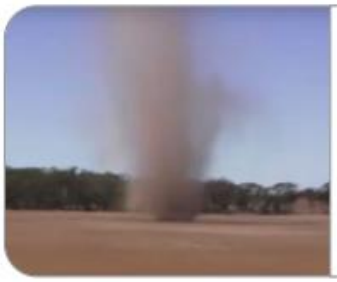

Which action do you think would cause the most change to the Earth's surface? Why?

**Optional:**

Become an erosion expert. Answer and explain two of these questions.

| | | | |
|---|---|---|---|
| Does erosion happen under the ocean? | Why does a river meander? | What makes an island? | Does erosion happen on other planets? |

Visit these websites to help you

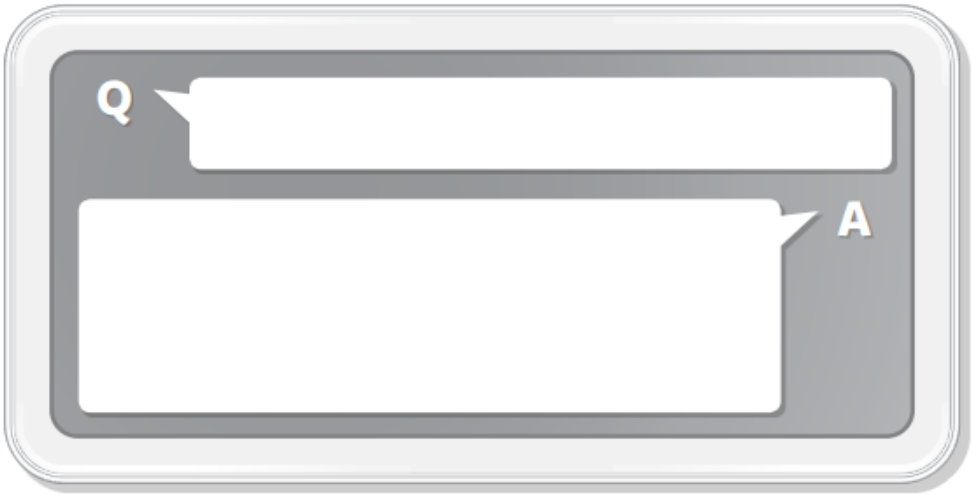


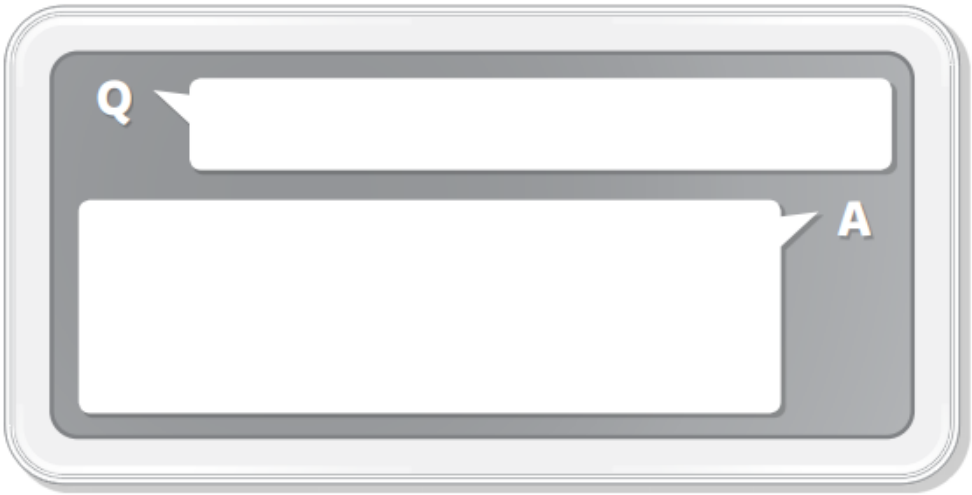

# TUESDAY - English

## Spelling

- Ask a family member to **test** you on your spelling list.
- Practise your spelling words and write a sentence that shows the meaning of the word.
  For example: opposite - the words hot and cold are **opposite** in meaning.

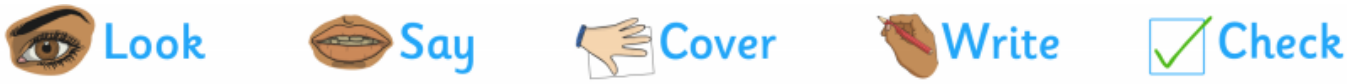

Remember to look, say, cover, write, check and correct each word.

| My Words | Practise | Sentence |
|---|---|---|
| | | |
| | | |
| | | |
| | | |
| | | |
| | | |
| | | |
| | | |
| | | |
| | | |
| | | |
| | | |
| | | |
| | | |
| | | |

- Optional task: Using as many of your spelling words as possible, write a short entertaining story that you could share with a friend or family member. **Make sure your words are spelt correctly!**

_____
_____
_____
_____
_____
_____
_____

## Reading

- **Read** one chapter of a book that you have at home. This activity can be completed at any time of the day.

### Speaking and Listening

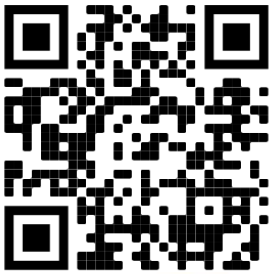

**Your task:**

1. Enjoy listening to Iggy Peck Architect by Andrea Beauty

   https://www.youtube.com/embed/18B8WMJdTCQ

### Optional: STEM activity

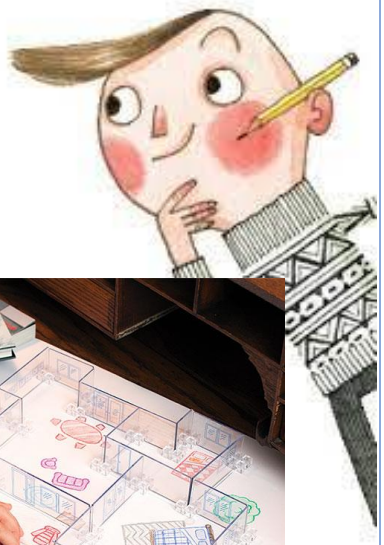

**DID YOU KNOW:** An architect is someone who loves to design, and is specifically trained to plan and design buildings.

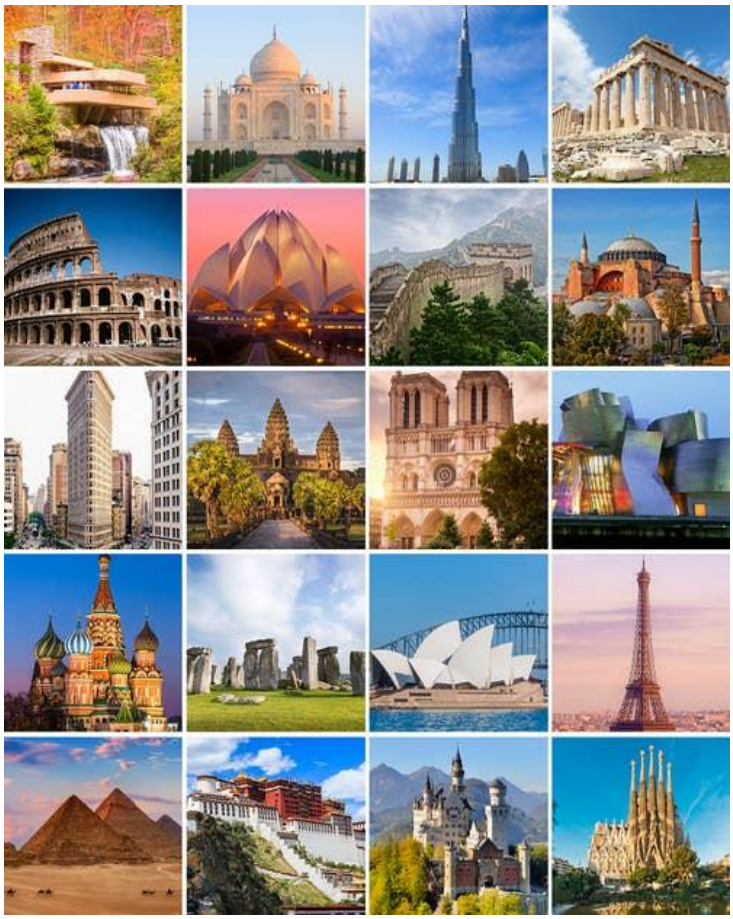

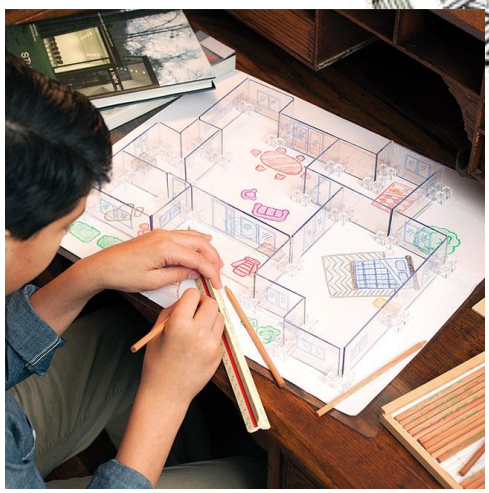

Have a look at some of these famous buildings below.
Do you recognise any?

The design and planning phase is very important to architects to make sure their buildings are built with correct structure and aesthetics (what the building looks like).

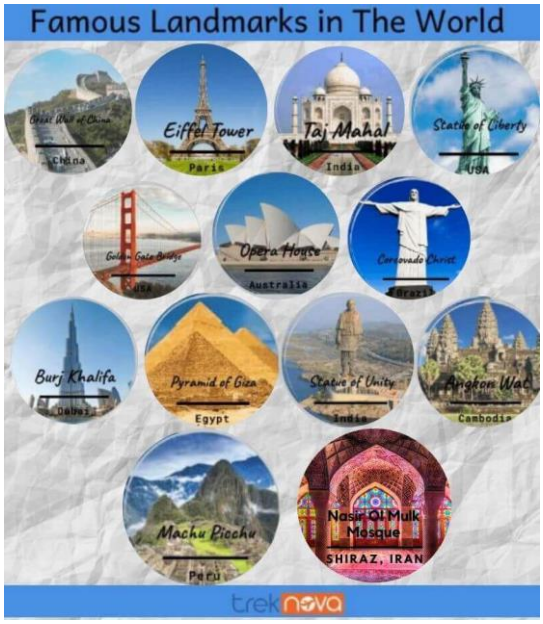

**On google, research some famous buildings**

**These could be:**

- Famous landmarks
- Schools/Museums
- Historic buildings
- Zoo's
- Strange buildings
- Mansions
- Castles
- Tree house
- Minecraft homes

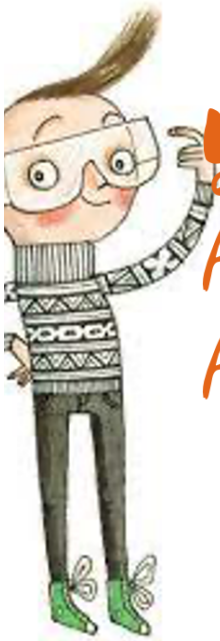

**Think about their design**

- What do they look like?
- What shapes are they made out of?
- What types of materials have been used?
- What makes them so special/important to their environment?

# Your task: Architect Adventure

- Using materials you have at home, plan, design and create a building.
- You could attempt to replicate (copy) a building that already exists e.g. The Eiffel Tower, or you could design your own.
- Use the 'Design Plan' sheet on the next page to plan your masterpiece.
- Use materials that you can find from home to create your building. You do not need to go and purchase anything, be creative. E.g. spaghetti and marshmallows, Lego, tooth picks, toilet rolls, empty milk bottles, straws, blutac, leaves, sticks etc…
- Optional: share your masterpiece on Seesaw!

# Design Plan

## 1. The Challenge

## 2. Brainstorm

## 3. The Plan

## 4. Ideas for Improvement

# Writing

## This week we are planning, writing, and recording our own podcast!

**Learning Objective**

- We are learning to write an introduction to our podcast

**Success Criteria**

- I can write an introduction for my podcast to hook the audience ☺ ☺ ☺

It's time to introduce your podcast to the world, but first, you have to write the introduction.
It's an exciting time! You have a podcast idea, you are committed to the launch, and now it's time to tell the world what your show is about.

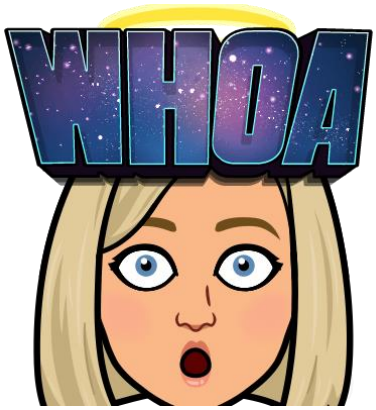

**The key elements that you want to include in an introduction are:**

- Name of the show
- What the show is about (in one line)
- Why you should listen
- Names of the hosts

Your task:
Open your podcast planner and work through pages 2-5 to write your own introduction. You can use the examples to help you write your own introduction to your podcast.

# TUESDAY - Mathematics

## Minute Maths

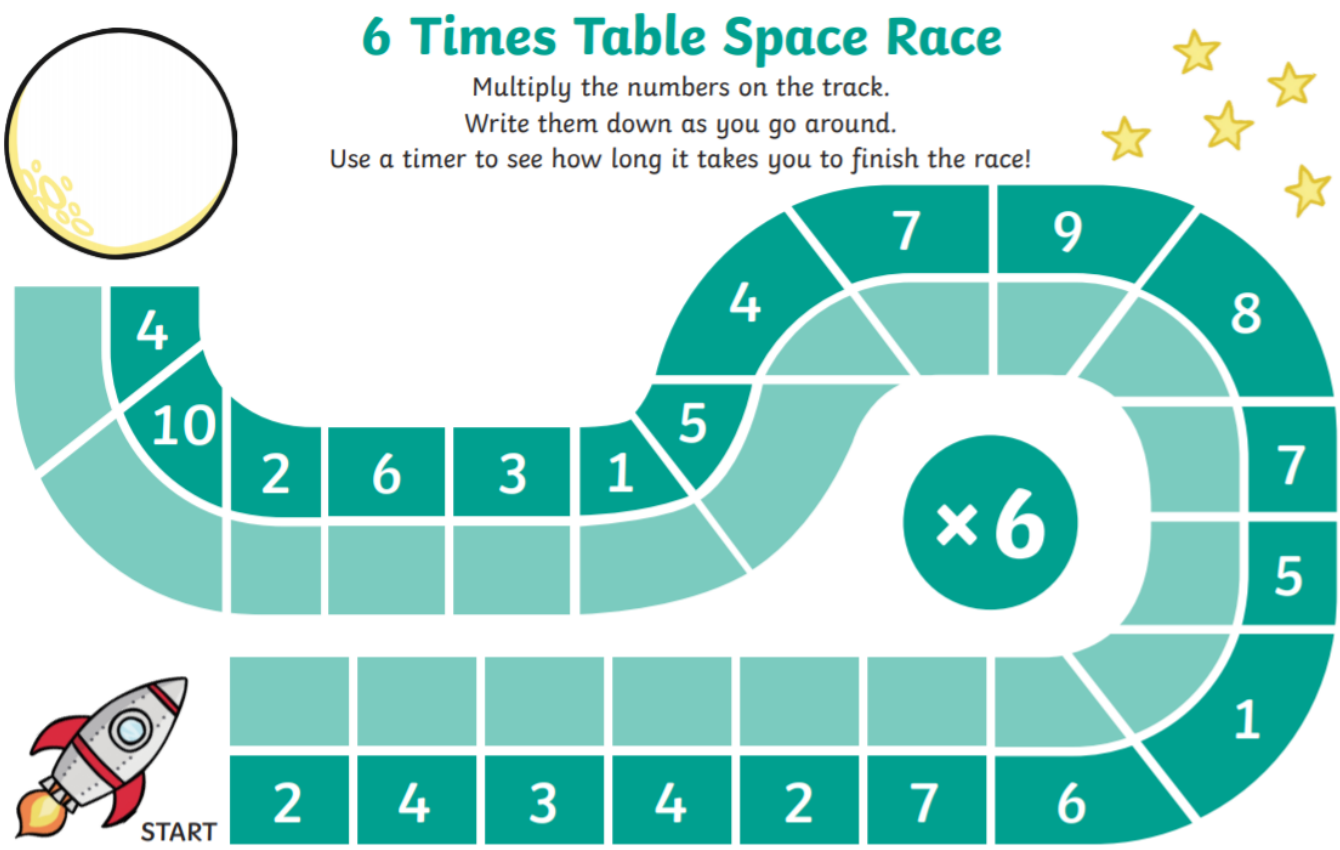

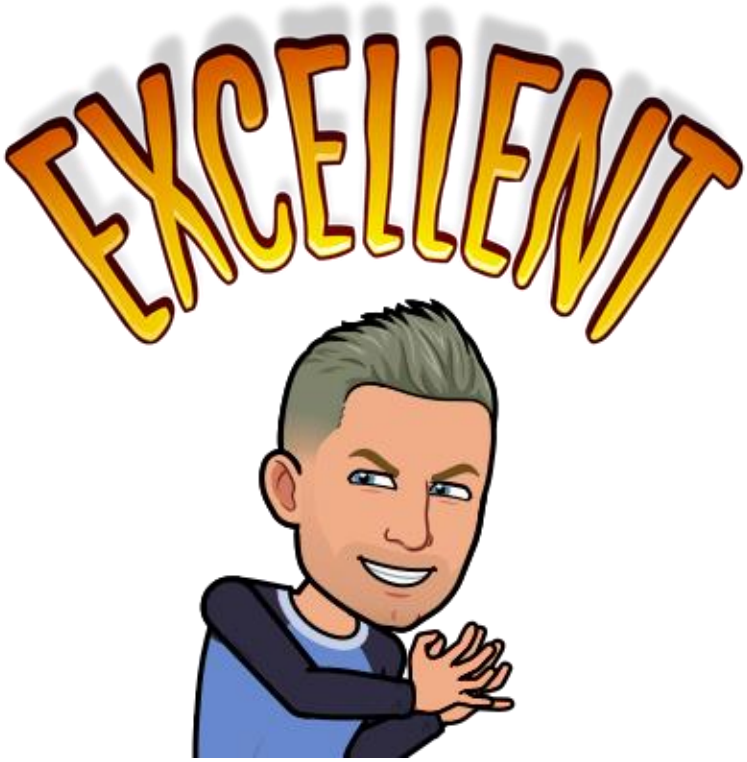

Take on the 30 second challenge

# Revision: Patterns

## Level 1: Repeating Patterns

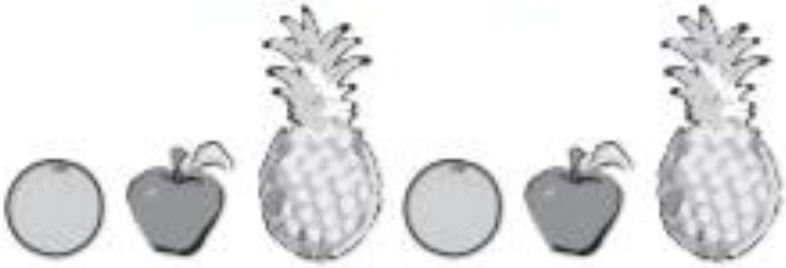

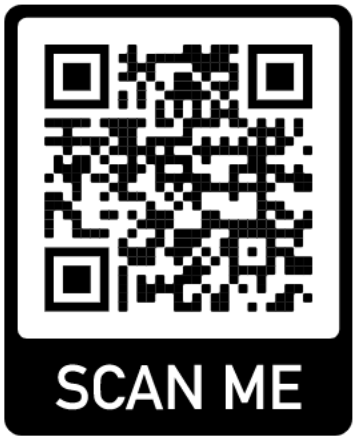

Here is a pattern made out of fruit that repeats:

**Try the Patterns Quiz**
https://www.education.com/game/patterns-quiz/

**1**

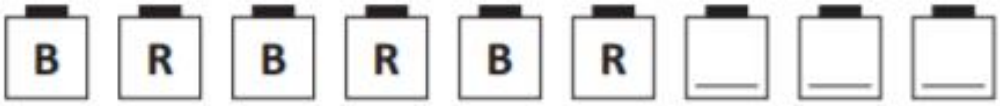

Look at this colour pattern made with cubes. What comes next? Write the letters on the blank cubes then colour them in.

B – Blue
R – Red
G – Green
Y – Yellow

**2**

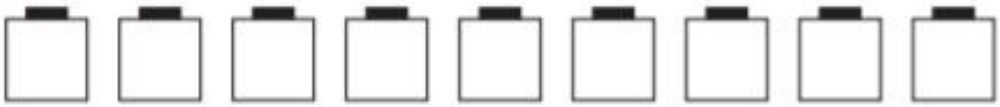

Make your own colour pattern with these cubes using colours from the box above. You can colour them or just write the letter.

**3**

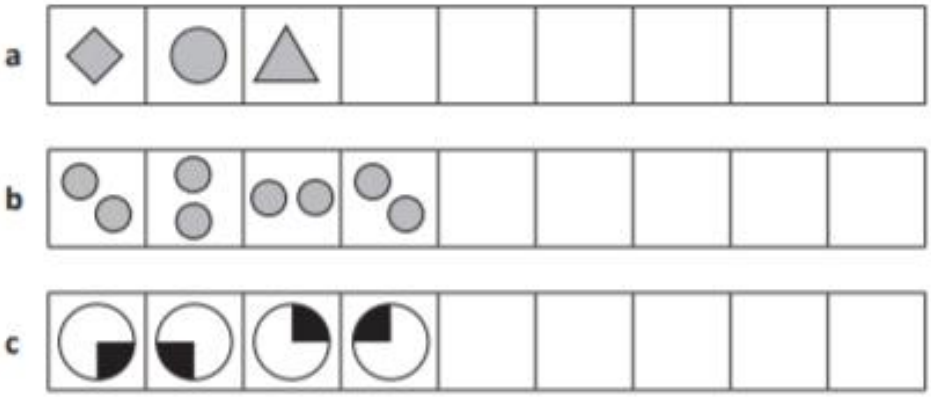

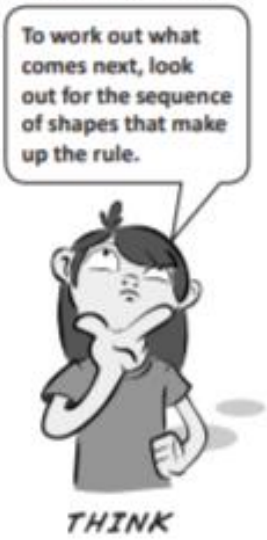

In these shape patterns, draw the missing shapes.

## Level 2: Pattern Rules

When we use number patterns in tables it can help us to predict what comes next. Look at the table below. Once we work out how the pattern works, we can predict the total number of feet for any amount of students.

This table shows us that when there is 1 child there are 2 feet.

When there are 2 children there are 4 feet and so on.

We can see that the rule for the pattern is to multiply the top row by 2 to get the bottom row each time.

| Number of children | 1 | 2 | 3 | 4 | 5 | 20 |
|---|---|---|---|---|---|---|
| Number of feet | 2 | 4 | 6 | 8 | 10 | 40 |

× 2

To find out how many feet 20 children would have, we don't need to extend the table, we can just apply the rule.

**1** **Try these number pattern tables.**

At a party, one child receives 3 chocolates. Complete the table to show how many chocolates different numbers of students receive. Show how many 20 receive.

| Number of children | 1 | 2 | 3 | 4 | 5 | 20 |
|---|---|---|---|---|---|---|
| Number of chocolates | 3 | | | | | |

**2**

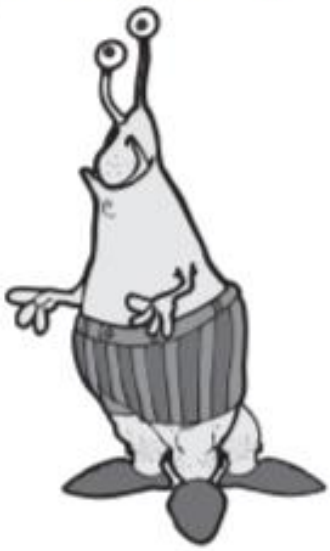

**Alfred is a type of alien from the Planet Trampolon. The surface of Planet Trampolon is like walking on a trampoline. That is why Alfred and all his race of aliens need 3 legs – for extra balance. They also have 2 antennae and 4 fingers on each hand.**

Complete the number pattern tables to show the number of different body parts for different amounts of aliens.

**a**

| Number of aliens | 1 | 2 | 3 | 4 | 20 |
|---|---|---|---|---|---|
| Number of antennae | 2 | | | | |

**b**

| Number of aliens | 1 | 2 | 3 | 4 | 20 |
|---|---|---|---|---|---|
| Number of fingers on each hand | 4 | | | | |

**c**

| Number of aliens | 1 | 2 | 3 | 4 | 20 |
|---|---|---|---|---|---|
| Number of legs | 3 | | | | |

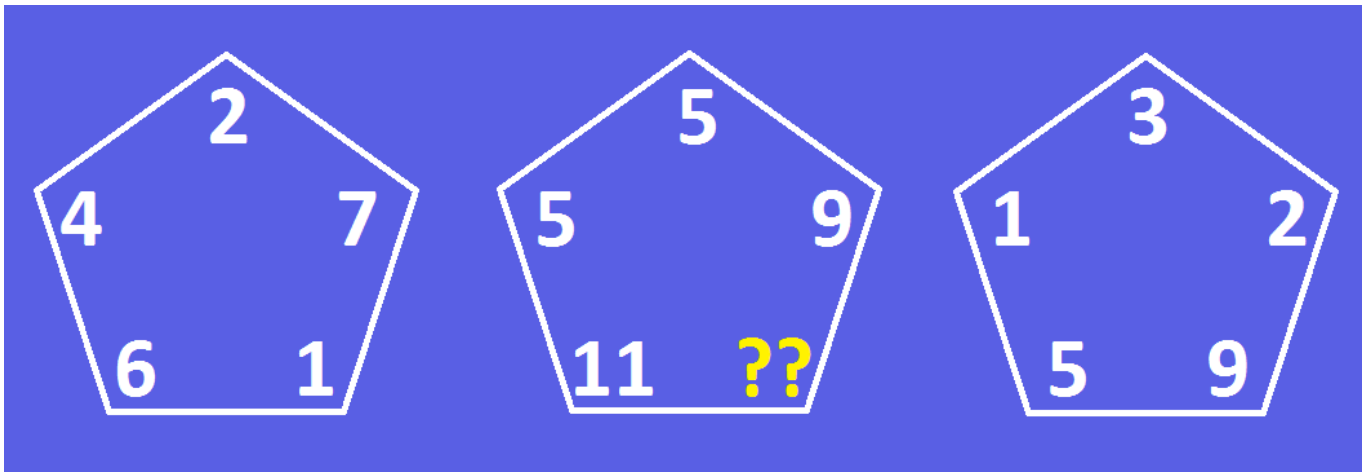

**Level 3:**

Can you work out the missing term?

**Level Brain Melt:**

Can you work out the rule and the missing term?

Post your answer on **Seesaw** and the solution will be revealed in the afternoon.

| | | |
|---|---|---|
| 2 | 11 | 20 |
| 4 | 9 | 32 |
| 7 | 8 | 49 |
| 4 | 10 | ???? |

# Patterns: Zoom Lesson 11:30am till 12pm

**Success Criteria:**

I can model, describe and record number patterns using diagrams

***

## 100 Number Square

| | | | | | | | | | |
|---|---|---|---|---|---|---|---|---|---|
| 1 | 2 | 3 | 4 | 5 | 6 | 7 | 8 | 9 | 10 |
| 11 | 12 | 13 | 14 | 15 | 16 | 17 | 18 | 19 | 20 |
| 21 | 22 | 23 | 24 | 25 | 26 | 27 | 28 | 29 | 30 |
| 31 | 32 | 33 | 34 | 35 | 36 | 37 | 38 | 39 | 40 |
| 41 | 42 | 43 | 44 | 45 | 46 | 47 | 48 | 49 | 50 |
| 51 | 52 | 53 | 54 | 55 | 56 | 57 | 58 | 59 | 60 |
| 61 | 62 | 63 | 64 | 65 | 66 | 67 | 68 | 69 | 70 |
| 71 | 72 | 73 | 74 | 75 | 76 | 77 | 78 | 79 | 80 |
| 81 | 82 | 83 | 84 | 85 | 86 | 87 | 88 | 89 | 90 |
| 91 | 92 | 93 | 94 | 95 | 96 | 97 | 98 | 99 | 100 |


## 100 Number Square

| | | | | | | | | | |
|---|---|---|---|---|---|---|---|---|---|
| 1 | 2 | 3 | 4 | 5 | 6 | 7 | 8 | 9 | 10 |
| 11 | 12 | 13 | 14 | 15 | 16 | 17 | 18 | 19 | 20 |
| 21 | 22 | 23 | 24 | 25 | 26 | 27 | 28 | 29 | 30 |
| 31 | 32 | 33 | 34 | 35 | 36 | 37 | 38 | 39 | 40 |
| 41 | 42 | 43 | 44 | 45 | 46 | 47 | 48 | 49 | 50 |
| 51 | 52 | 53 | 54 | 55 | 56 | 57 | 58 | 59 | 60 |
| 61 | 62 | 63 | 64 | 65 | 66 | 67 | 68 | 69 | 70 |
| 71 | 72 | 73 | 74 | 75 | 76 | 77 | 78 | 79 | 80 |
| 81 | 82 | 83 | 84 | 85 | 86 | 87 | 88 | 89 | 90 |
| 91 | 92 | 93 | 94 | 95 | 96 | 97 | 98 | 99 | 100 |

# 100 Number Square

| | | | | | | | | | |
|---|---|---|---|---|---|---|---|---|---|
| 1 | 2 | 3 | 4 | 5 | 6 | 7 | 8 | 9 | 10 |
| 11 | 12 | 13 | 14 | 15 | 16 | 17 | 18 | 19 | 20 |
| 21 | 22 | 23 | 24 | 25 | 26 | 27 | 28 | 29 | 30 |
| 31 | 32 | 33 | 34 | 35 | 36 | 37 | 38 | 39 | 40 |
| 41 | 42 | 43 | 44 | 45 | 46 | 47 | 48 | 49 | 50 |
| 51 | 52 | 53 | 54 | 55 | 56 | 57 | 58 | 59 | 60 |
| 61 | 62 | 63 | 64 | 65 | 66 | 67 | 68 | 69 | 70 |
| 71 | 72 | 73 | 74 | 75 | 76 | 77 | 78 | 79 | 80 |
| 81 | 82 | 83 | 84 | 85 | 86 | 87 | 88 | 89 | 90 |
| 91 | 92 | 93 | 94 | 95 | 96 | 97 | 98 | 99 | 100 |

twinkl.co.uk


# 100 Number Square

| | | | | | | | | | |
|---|---|---|---|---|---|---|---|---|---|
| 1 | 2 | 3 | 4 | 5 | 6 | 7 | 8 | 9 | 10 |
| 11 | 12 | 13 | 14 | 15 | 16 | 17 | 18 | 19 | 20 |
| 21 | 22 | 23 | 24 | 25 | 26 | 27 | 28 | 29 | 30 |
| 31 | 32 | 33 | 34 | 35 | 36 | 37 | 38 | 39 | 40 |
| 41 | 42 | 43 | 44 | 45 | 46 | 47 | 48 | 49 | 50 |
| 51 | 52 | 53 | 54 | 55 | 56 | 57 | 58 | 59 | 60 |
| 61 | 62 | 63 | 64 | 65 | 66 | 67 | 68 | 69 | 70 |
| 71 | 72 | 73 | 74 | 75 | 76 | 77 | 78 | 79 | 80 |
| 81 | 82 | 83 | 84 | 85 | 86 | 87 | 88 | 89 | 90 |
| 91 | 92 | 93 | 94 | 95 | 96 | 97 | 98 | 99 | 100 |

twinkl.co.uk

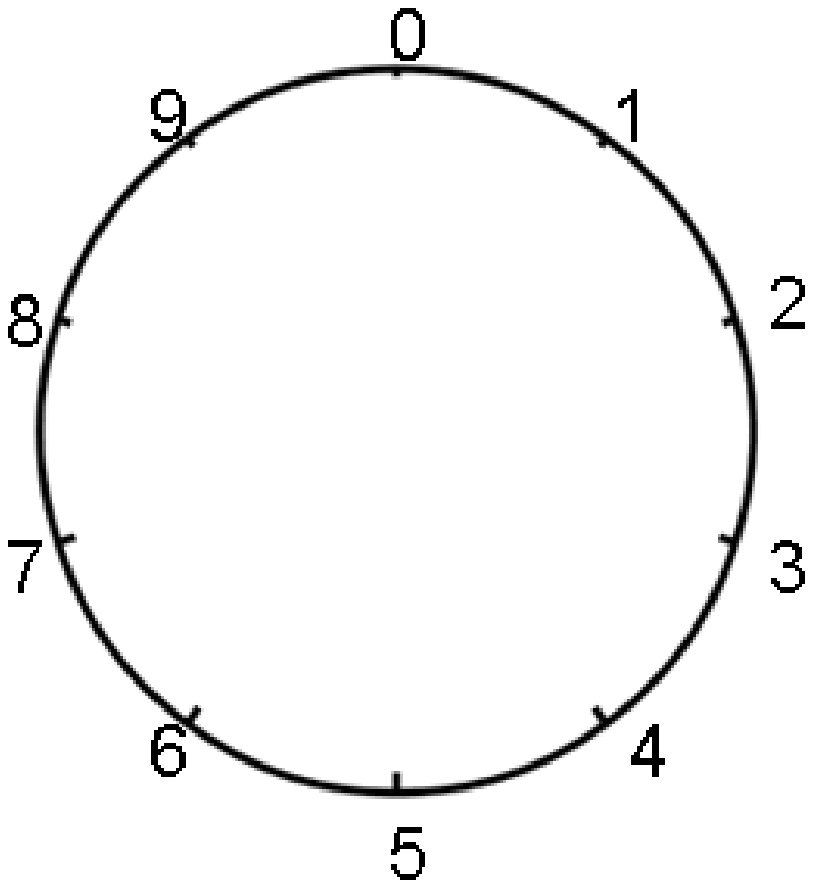

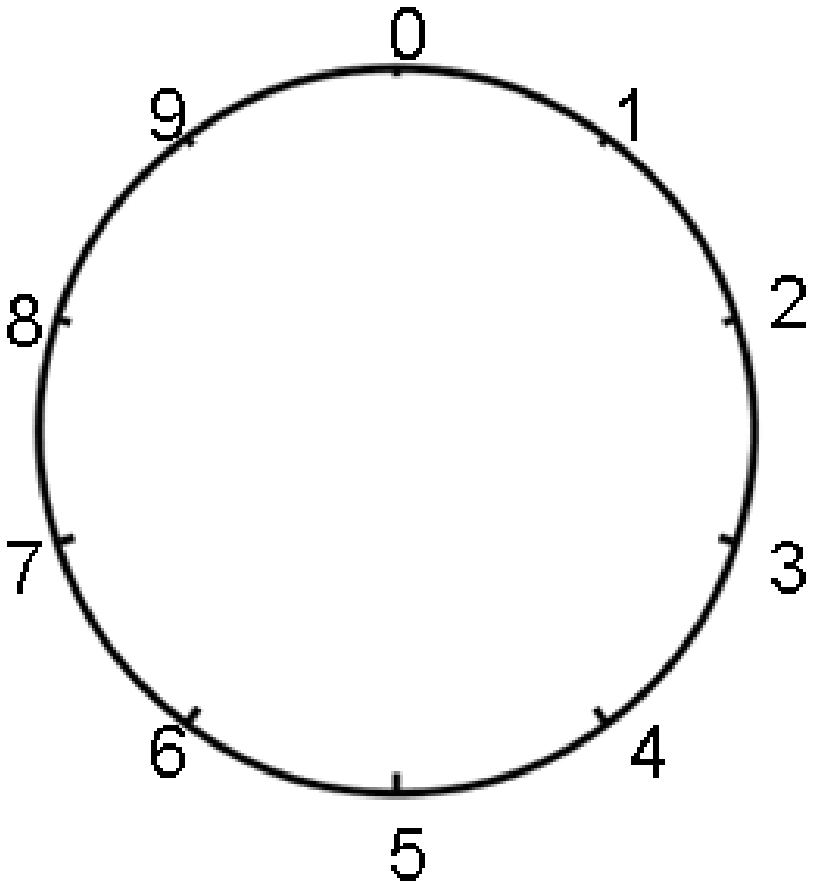

**Pattern Circles:**

# TUESDAY – Art

## Miro Inspired Birds and Imaginative Creatures

Please post a photo of your artwork onto Seesaw so we can share with Mrs Plasto – she misses seeing your fabulous creations!

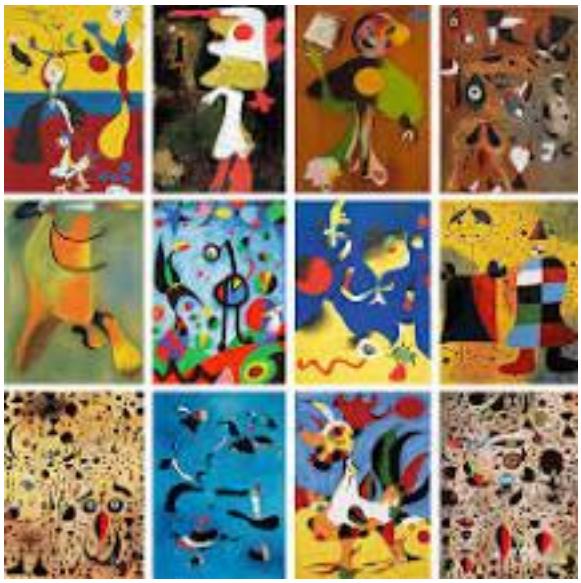

Look at the Joan Miro paintings below.

For this artwork you will need:

- Sticks from the garden
- Newspaper
- Masking tape
- Paint

Begin by scrunching up some newspaper into the approximate shape you like for the head of your creature. Tape this onto the stick and, using masking tape or more newspaper begin to mould features for your bird/creature. Stick these onto the newspaper and then wind masking tape around your shape until it is smooth. You will need to do this a few times.

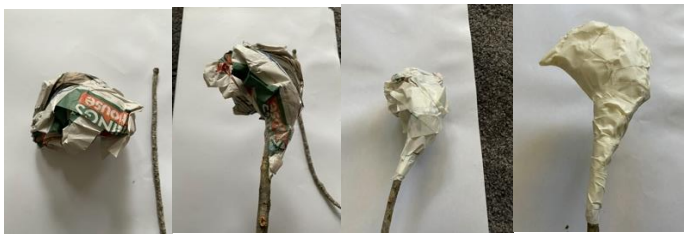

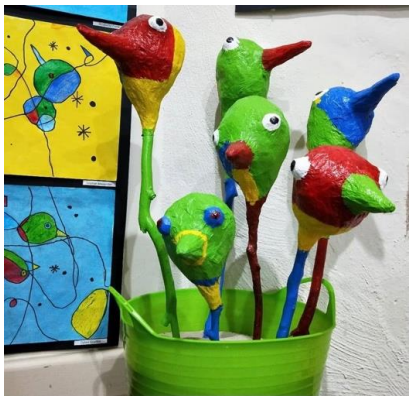

Paint your creature and stick and add details.

# WEDNESDAY - English

## Spelling

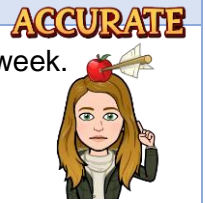


- Practise your spelling words and use a coloured pencil to show the focus sounds for this week.

For example: stir, were, word, heard, church

Remember to look, say, cover, write, check and correct each word.

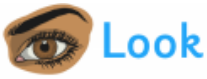


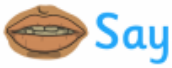


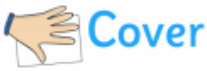


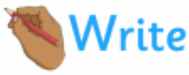


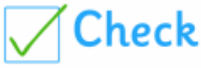


| My Words | Practise |
|---|---|
| | |
| | |
| | |
| | |
| | |
| | |
| | |
| | |
| | |
| | |
| | |
| | |
| | |
| | |
| | |

- **Optional:** Choose **one** activity to complete in the space below

| | |
|---|---|
| **Illustrations Expert**<br>Draw a picture to match the meaning of each of your words. | **Cartoon Connection**<br>Create a cartoon strip using as many spelling words as you can. |
| **Fancy Fonts**<br>Write your spelling words using fancy letters.<br>*apple*<br>**keep**<br>arrive | **Spelling Addition**<br>Vowels are worth 10 and consonants are worth 5. Write your words and then add the value of each letter in the word. E.g. cat 5+10+5 = 20 |

- Optional: Write clues for your spelling words for a family member or friend to guess
  For example: this word means the opposite of leave (arrive)

# Reading

- **Read** one chapter of a book that you have at home. This activity can be completed at any time of the day.
- Complete one of the Epic Editing worksheets**.** Choose either Sheet A or Sheet B

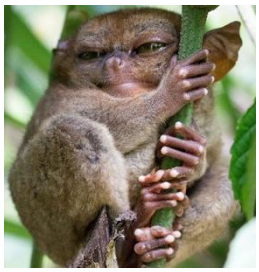

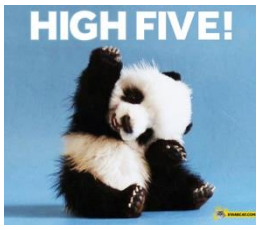

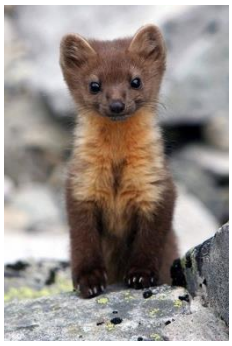

**Sheet A**

**Epic Editing – Worksheet**

**Name:** _____ **Date:** _____

## Text 15 – More Screen Time

Find the mistakes in this text. You will need to:

- find and fix 3 spelling mistakes
- add 3 capital letters
- add 2 full stops and 1 question mark.

> my family has rooles about how much time we can spend on our devices i think children should get more screen time. the home would be more peaceful becaus everyone would be busy doing there own thing Don't you agree

Write the text correctly on the lines below.

_____

_____

_____

_____

_____

_____

_____

_____

_____

Sheet B



**Name:** _____ **Date:** _____

# Text 15 – Owning a Pet

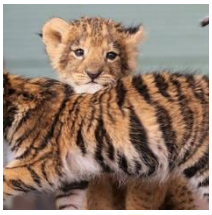

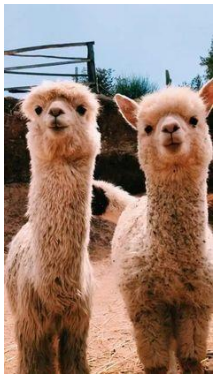

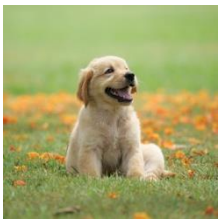

Correct the text using editing marks. There are 15 errors to find.

there are so many advantages to owning a pet

Owning a pet teach's children to be more responsable. All pets need to be fed many pets need to be bathed and groomed. Some need regular exercise.

Sometimes it can be hard for familys to find a commen hobby or an activity that thay can do together caring for a pet can bring families closest together.

pets bring joy laughter into peoples lives.

| Editing Marks | |
|---|---|
| Capital letter | ≡ |
| End punctuation | ○ ! ? |
| Insert a word | ⅄ |
| Change to lower case | / l.c. |
| Take something out | ⁊ |
| Check spelling | SP |
| New paragraph | ¶ |

**Write the text correctly on the lines below.**

_____

_____

_____

_____

_____

_____

_____

_____

_____

_____

_____

_____

_____

## Writing

### This week we are planning, writing, and recording our own podcast!

**Learning Objective**

- We are learning to write the body of my podcast

**Success Criteria**

- I can write an interesting body for my podcast ☺ ☺ ☺

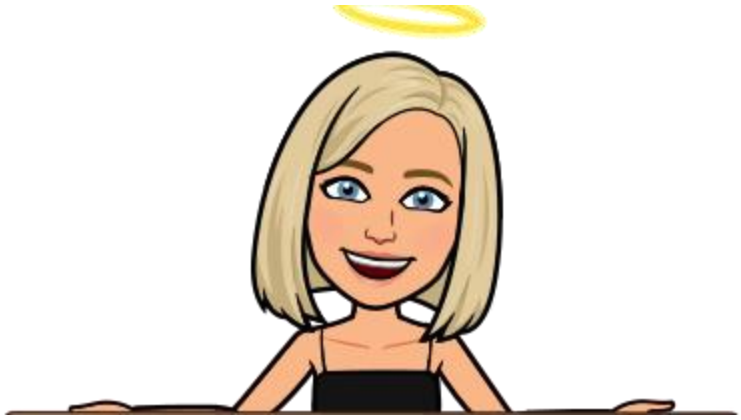

**There are three different ways to write the body for your podcast. They all follow a different structure:**

- **Conversation**
  *Two or more people discussing a topic. Imagine a conversation between you and your friends about video games, sport or books.*
- **One-on-one interview**
  *Two people. One person asking another person questions about a particular topic.*
- **1 person telling a story**
  *You as a host telling a story about something you are passionate about e.g., the biggest fish you ever caught, instructing people on how to make choc chip cookies or telling a listener about the important features in Minecraft.*

**Your task:**

1. Choose how you would like to structure your podcast.
2. Open your podcast planner and work through pages 6-12. You only need to choose one way to structure your podcast, so you do not need to write on all sheets.
   Important: In a podcast you don't have to read word for word, so if you feel comfortable using dot points, you may.

# WEDNESDAY - Mathematics

## Minute Maths

# 6 Times Table Activities

Count in 6s and colour in the grid:

| 1 | 2 | 3 | 4 | 5 | 6 | 7 | 8 | 9 | 10 | 11 | 12 |
|---|---|---|---|---|---|---|---|---|---|---|---|
| 13 | 14 | 15 | 16 | 17 | 18 | 19 | 20 | 21 | 22 | 23 | 24 |
| 25 | 26 | 27 | 28 | 29 | 30 | 31 | 32 | 33 | 34 | 35 | 36 |
| 37 | 38 | 39 | 40 | 41 | 42 | 43 | 44 | 45 | 46 | 47 | 48 |
| 49 | 50 | 51 | 52 | 53 | 54 | 55 | 56 | 57 | 58 | 59 | 60 |
| 61 | 62 | 63 | 64 | 65 | 66 | 67 | 68 | 69 | 70 | 71 | 72 |
| 73 | 74 | 75 | 76 | 77 | 78 | 79 | 80 | 81 | 82 | 83 | 84 |
| 85 | 86 | 87 | 88 | 89 | 90 | 91 | 92 | 93 | 94 | 95 | 96 |
| 97 | 98 | 99 | 100 | 101 | 102 | 103 | 104 | 105 | 106 | 107 | 108 |
| 109 | 110 | 111 | 112 | 113 | 114 | 115 | 116 | 117 | 118 | 119 | 120 |
| 121 | 122 | 123 | 124 | 125 | 126 | 127 | 128 | 129 | 130 | 131 | 132 |
| 133 | 134 | 135 | 136 | 137 | 138 | 139 | 140 | 141 | 142 | 143 | 144 |

Work out these answers:

a) 2 x 6 = _____

b) 12 x 6 = _____

c) 5 x 6 = _____

d) 8 x 6 = _____

e) 7 x 6 = _____

f) 6 x 6 = _____

How many blocks are there?

a) 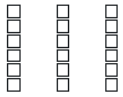 _____ x _____ = ____

b) 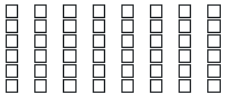 _____ x _____ = ____

c) 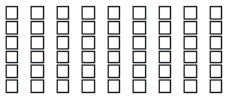 _____ x _____ = ____

1.

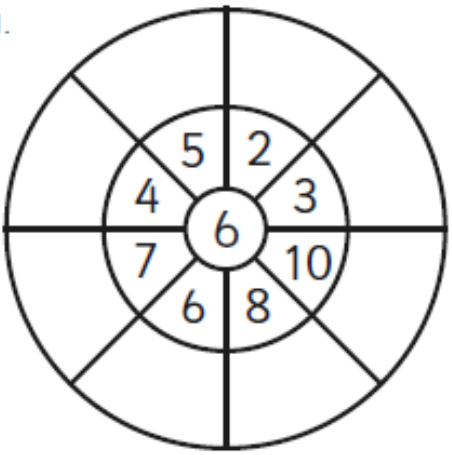


2.

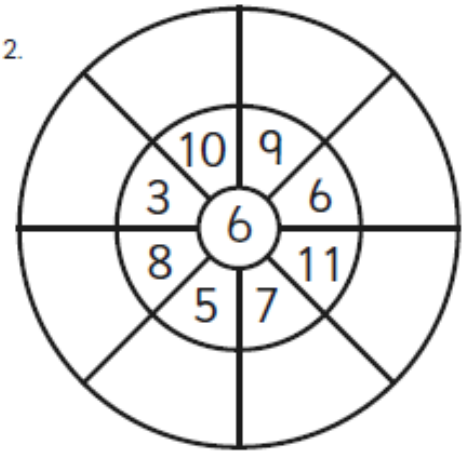


4.

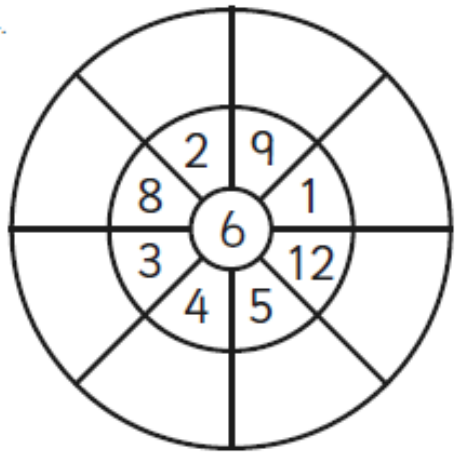


5.

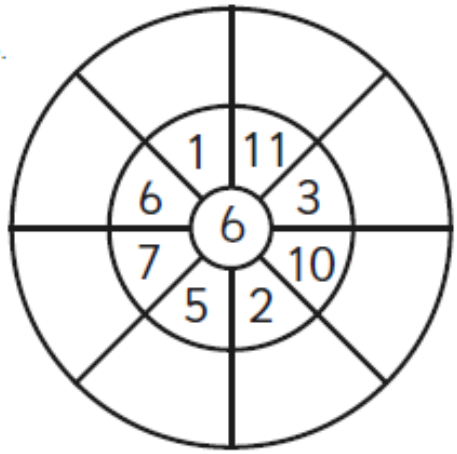

## Revision: Patterns

# Patterns Kahoot: Challenge

**You can play as many times as you like, highest score in each class gets to choose a game to play during Zoom Time.**

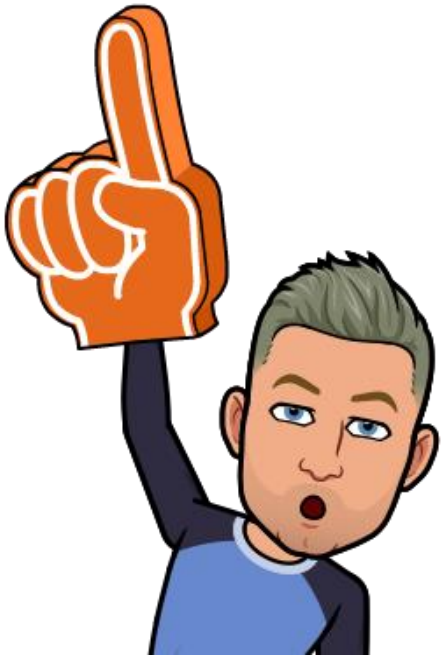

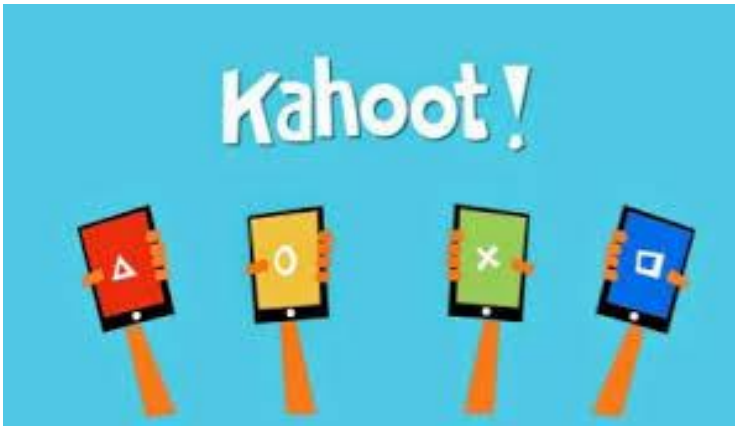

SCAN ME

**Game PIN:** 09538760

https://kahoot.it/challenge/09538760?challenge-id=90e47ba5-1229-46cb-8960-f05451077e88_1630470236771

## Patterns with odd and even numbers:

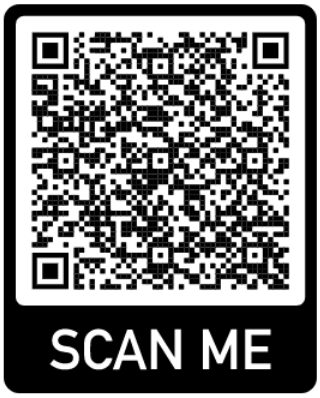


**Watch the video to learn about patterns in odd and even numbers.**
https://www.khanacademy.org/math/cc-third-grade-math/arithmetic-patterns-and-problem-solving/imp-patterns-in-arithmetic/v/patterns-in-hundreds-chart

Investigate this question by making estimates and then checking your guess by completing two different number problems for each operation.

| Number Problem | Answer Estimation (Circle whether you think the answer will be an odd or even number) | Example | Odd or Even? | Was my guess correct? |
|---|---|---|---|---|
| Odd + Odd = | (Odd) Even | 7 + 3 = 10 | Even | No |
| Odd + Odd = | Odd Even | | | |
| Odd + Even = | Odd Even | | | |
| Odd + Even = | Odd Even | | | |
| Even + Even = | Odd Even | | | |
| Even + Even = | Odd Even | | | |
| Odd - Odd = | Odd Even | | | |
| Odd - Odd = | Odd Even | | | |
| Odd - Even = | Odd Even | | | |
| Odd - Even = | Odd Even | | | |
| Even - Even = | Odd Even | | | |

| | | | | |
|---|---|---|---|---|
| Even - Even = | Odd Even | | | |
| Odd × Odd = | Odd Even | | | |
| Odd × Odd = | Odd Even | | | |
| Odd × Even = | Odd Even | | | |
| Odd × Even = | Odd Even | | | |
| Even × Even = | Odd Even | | | |
| Even × Even = | Odd Even | | | |
| Odd ÷ Odd = | Odd Even | | | |
| Odd ÷ Odd = | Odd Even | | | |
| Odd ÷ Even = | Odd Even | | | |
| Odd ÷ Even = | Odd Even | | | |
| Even ÷ Even = | Odd Even | | | |
| Even ÷ Even = | Odd Even | | | |

**Challenge Question:**

**Each of these kids wrote the first 3 numbers of a skip counting pattern of 6, starting at different numbers. Each kid's sequence goes down the column. Imagine the sequence continues.**

| Mel | Brianna | Brad | Gen | Jo | Kate |
|---|---|---|---|---|---|
| 1 | 2 | 3 | 4 | 5 | 6 |
| 7 | 8 | 9 | 10 | 11 | 12 |
| 13 | 14 | 15 | 16 | 17 | 18 |

**a** Who had the number 42 in their column? _____

**b** Who had the number 50 in their column? _____

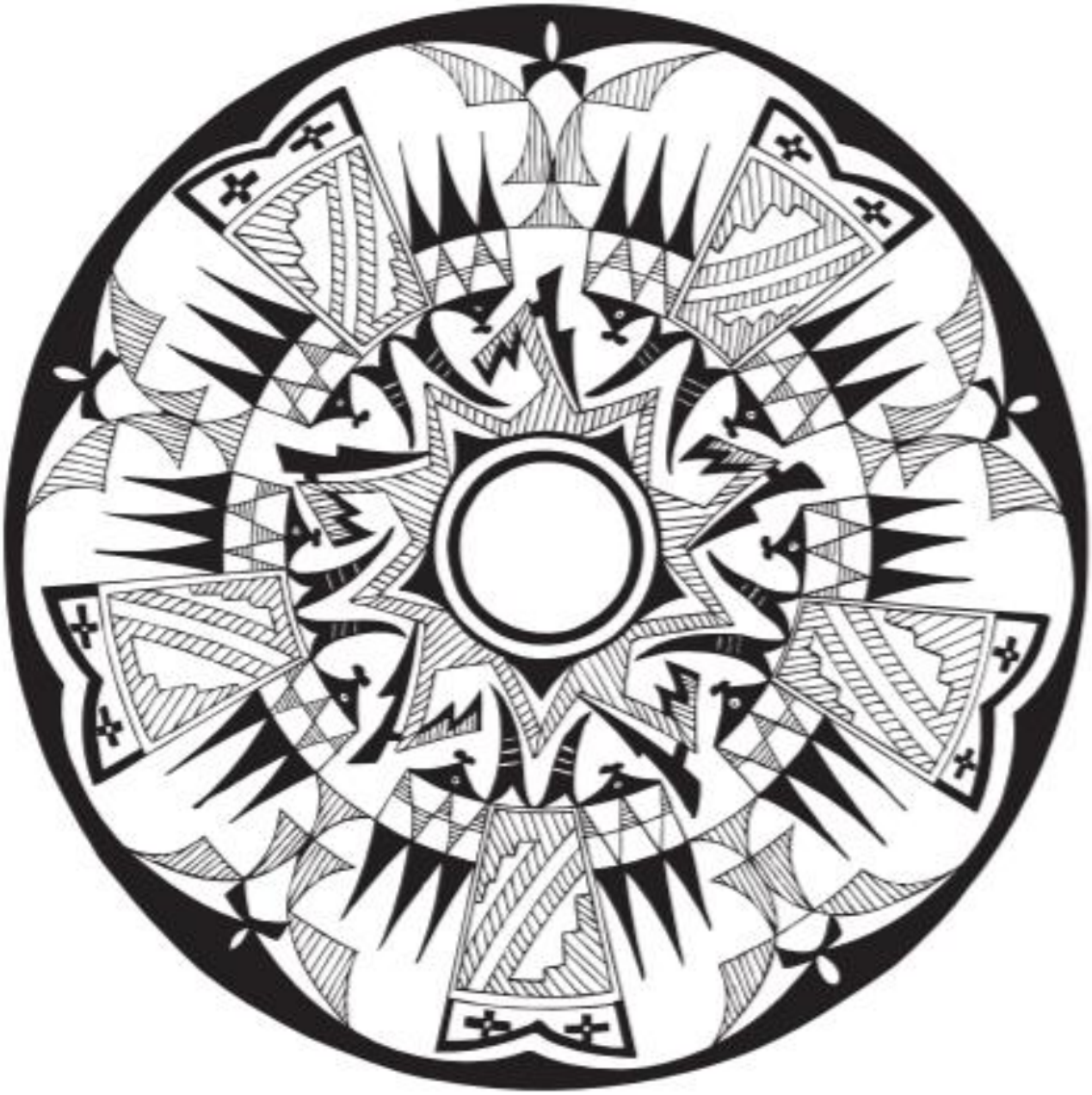

Colour in the pottery design utilising your knowledge of patterns

# Native American Patterns

This pattern was used in the bottom of a pottery serving bowl in the Acoma Pueblo in New Mexico.

These were sometimes colorful, but mostly in muted earth tones.

# WEDNESDAY – Wellbeing Time

**Use this time to focus on your wellbeing.**

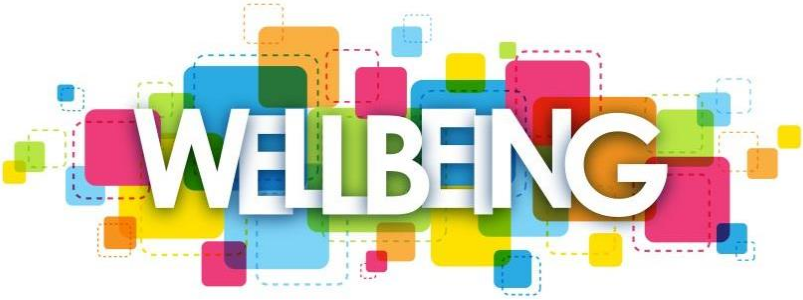


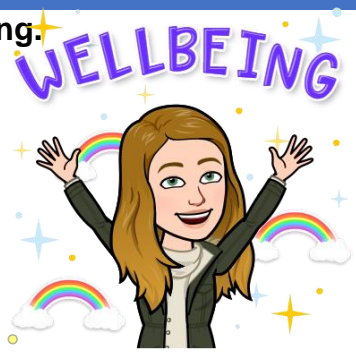


**Choose an activity from the ideas below or think of something that you enjoy doing.**

Try to choose an activity that is away from the screen to give your eyes a rest.

**Feel free to share your choice of wellbeing with a post on Seesaw!**

**6 Hold a photo session.** Use a camera or a mobile phone to take some snaps. What will you photograph? Your pets or toys perhaps?

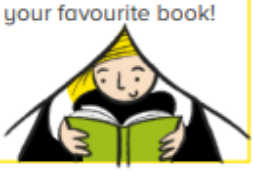

**7 Build a reading den.** Find somewhere cosy, snuggle up and read your favourite book!

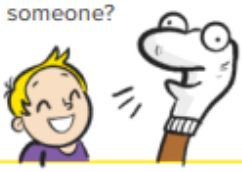

**8 Use an old sock to create a puppet.** Can you put on a puppet show for someone?

**9 Make a list of all the electrical items in each room of your home.** Can you come up with any ideas to use less electricity?

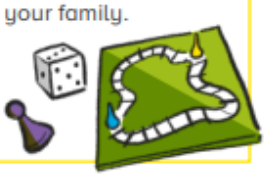

**10 Design and make a homemade board game** and play it with your family.

**6 Make some jewellery.** Use anything you can find around the house. Strips of wrapping paper or rolled up magazines make great beads!

**7 Paper aeroplane challenge!** Make a paper aeroplane and see how far you can fly it! Can you make a target and try to aim for it?

**8 Fingerprint art!** Use only your fingertips and paint to create a picture.

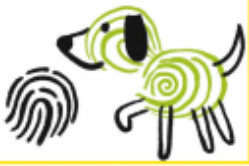

**9 Make a bookmark to use when you're reading.**

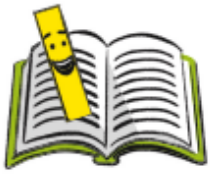

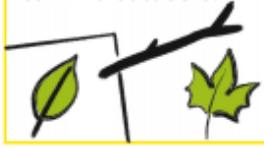

**10 Make some wild art using sticks, leaves, flowers and anything else you can find outdoors.**

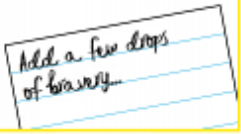

**6 Create a recipe for a superhero.** What do you need to mix together and how would you do it?

**7 Make a model of your favourite pizza.** Use bits you find around the house. What toppings will you include? Bottle top pepperoni perhaps?

**8 Write a song or rap about your favourite food OR about your least favourite food.**

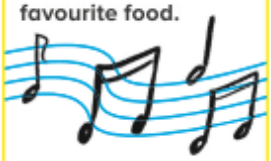

**9 Draw a picture of the best dessert you can possibly imagine!**

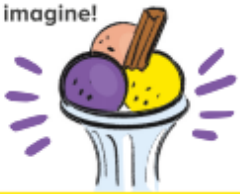

**10 What do you need to make a healthy human?** Draw a diagram to explain.

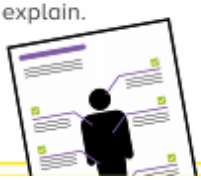

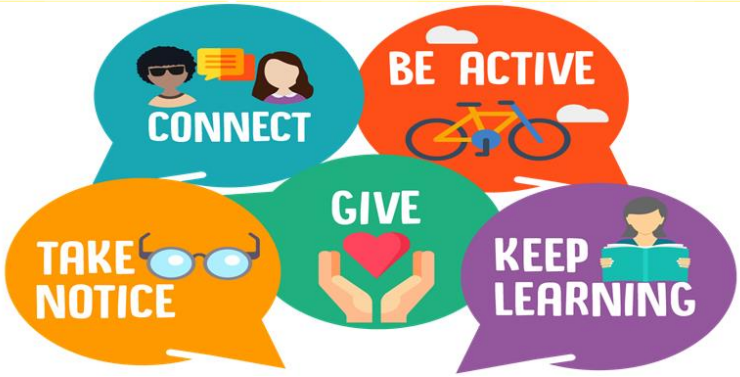

# R U Ok? Day

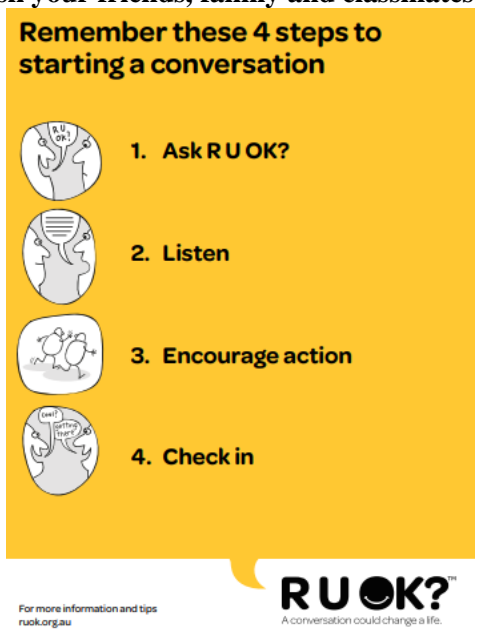

**is on Thursday 9th September (tomorrow)**

**It is a day to ask your friends, family and classmates if they are ok?**

## What makes a good friend?

Draw a picture of yourself being a good friend.

Appendix A

R U OK? at school

## "I'm not OK" worksheet

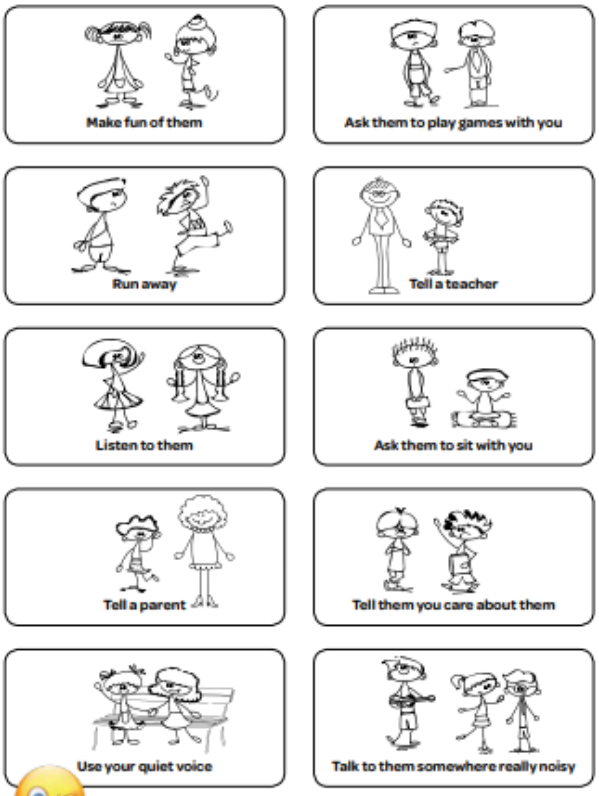

Circle what you would do if your friend was not OK.

Appendix H

R U OK? at school

# R U OK? Day

*A matrix to help students and families celebrate R U OK? Day on September 9th no matter where they are!*

*This an Empowering Learning Together Resource*

| | | | |
|---|---|---|---|
| **Create a FlipGrid Video** telling some jokes. Send it to a family member or friend to make them smile! | **Draw a mindmap** of your support network and people you can go to for support. | **Make a poster to promote R U OK? Day.** Put it up somewhere so others can see it. | **Draw a chalk drawing on your driveway or nearby foothpath** to brighten up someone else's day! |
| 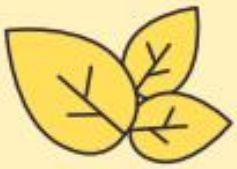 | **Make a Warm Fuzzies jar.** Decorate the jar and add pieces of paper with things you love about each family member or your class mates. | **Interview a grown up about R U OK? Day.** Ask them for some ideas of what you could say to a friend who was not feeling ok. | **Learn some breathing exercises** to help you relax when you are feeling upset or worried. |
| **Do some yoga** with Cosmic Kids. Create some of your own moves. | **Create a space** just for you. Add your favourite books, activities, colouring in or drawing materials you like to explore and create with. | **Create a 'happy dance'** to your favourite song. Video it and share it with your teacher or a family member who lives far away. | Make some **positive affirmation cards**. I am grateful for... I am proud of... I feel calm when... My smile is... |
| **Make a care package** with a card, craft and/or little gift to give to a friend or family member to show you are thinking of them. | **Take a walk** in nature and collect some items that make you happy. Create a sensory nature table at home and add to it each day. | **Cut out some pictures from a magazine** and create a collage showing different emotions you have experienced. | **Make a life size 'hug'** and send it to someone special. 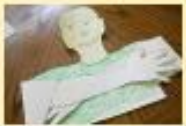 |

EMPOWERING LEARNING TOGETHER

***This activity can be freely used by educators or families.***
***Resource created by Empowering Learning Together***

# THURSDAY - English

## Spelling

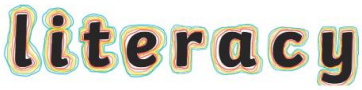

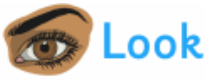

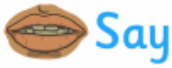

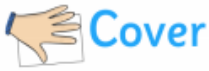

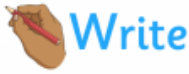

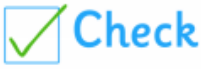

- Practise your spelling words and write them 5 times in different colours.

  Remember to look, say, cover, write, check and correct each word.

| My Words | Practise |
|---|---|
| | |
| | |
| | |
| | |
| | |
| | |
| | |
| | |
| | |
| | |
| | |
| | |
| | |
| | |
| | |

- **Optional:** Choose **one** activity to complete in the space below

| | |
|---|---|
| **Spelling Fitness**<br>Practise your spelling words whilst completing some physical activity e.g. bouncing a ball, hula hooping, skipping. | **Working Out Words**<br>Group your spelling words into noun, adjectives, verbs, adverbs. |
| **Rap Your Words**<br>Create a rap or song which includes as many words as possible. | **Spelling Addition**<br>Write a silly story using as many spelling words as you can. |

- Optional: In preparation for tomorrow's spelling test, ask a family member to test you.

## Reading

- **Read** one chapter of a book that you have at home. This activity can be completed at any time of the day.
- **Draw and describe**
    1. Close your eyes and draw 4 squiggles and/or shapes below.
    2. Then, open your eyes, and create a picture from what you have drawn.
    3. Afterwards, write a short paragraph/story that incorporates your picture.

teachstarter

# Writing

## This week we are learning about the key features and purpose of a podcast!

By the end of next week, you will have written and recorded your own podcast!

### Learning Objective

- We are learning to write a conclusion/ outro for my podcast

### Success Criteria

- I can write a conclusion/ outro for my podcast ☺ ☺ ☺

The **final minute of your podcasts is important** to create a lasting impression on your listener.

You might have done a great job with the podcast introduction and the main body, but if the show ends poorly people will be left feeling disappointed.

**The job of the outro/conclusion is to thank the listener for listening and remind them of any important points you spoke about.**

It's also the part where you can ask for something in return. If someone has stayed to the end, they've probably enjoyed the episode you've put together for them, so they might be willing to respond to your request for something like a rating or review.

**Example outro/conclusion:**

Thanks for listening to _____ with your hosts, _____ and _____! We hope you enjoyed _____.
Join us next week when we'll be _____!
As always you can head over to _____.com or like my podcast, as well as check out all the links and resources in the show notes. That's all for this episode folks, see you next time!

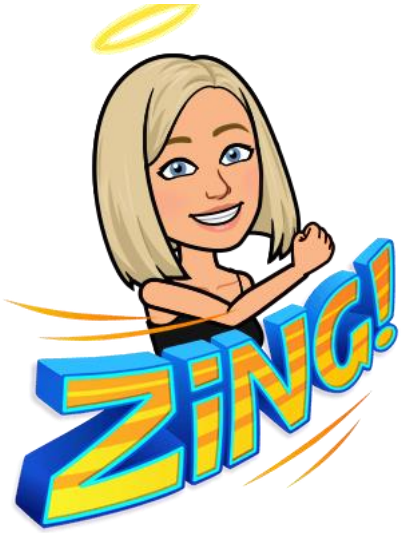


**Your task:**

1. Open your podcast planner and work through page 13.
2. Once you have written your conclusion/outro read through your podcast notes that you have written over the week.
3. Tomorrow you will be recording your podcast, so make sure you are happy with your content.

# THURSDAY - Mathematics

## Minute Maths

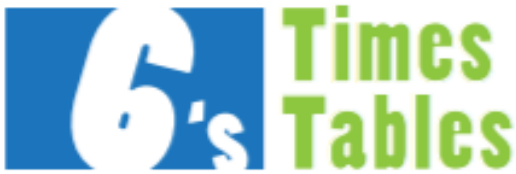


Solve the problems by filling in the empty boxes.

| | | | |
|---|---|---|---|
| 6 x 1 = 6 | 6 x 2 = | 6 x 3 = | 6 x 4 = |
| 6 x 5 = | 6 x 6 = | 6 x 7 = | 6 x 8 = |
| 6 x 9 = | 6 x 10 = | 6 x 11 = | 6 x 12 = |

# Revision: Patterns

## Level 1: Predicting Growing Patterns

This is a function machine.

Numbers go in, have the rule applied, and come out again.

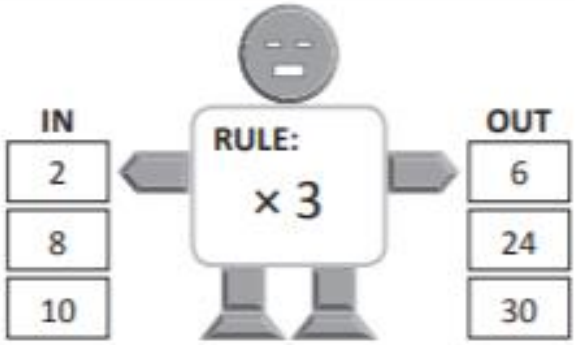


**1** **Look carefully at the numbers going *in* these function machines and the numbers coming out. What is the rule?**

a

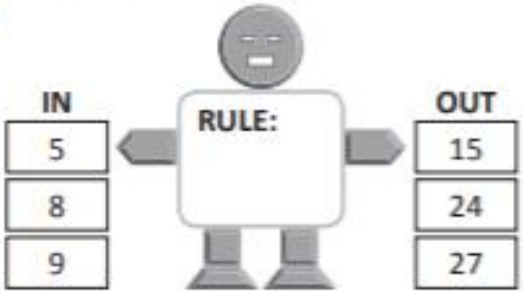


b

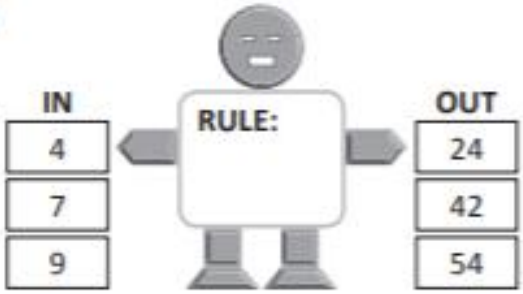


**2** **What numbers will come *out* of these function machines?**

a

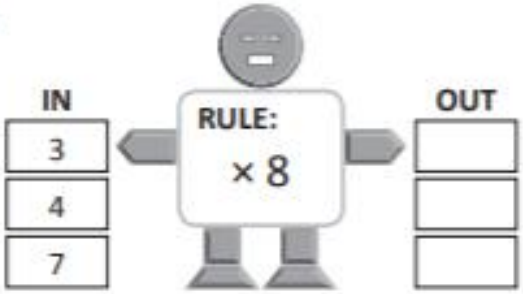


b

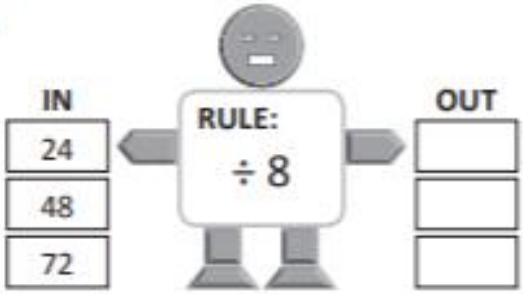


**3** **What numbers go *in* to these number function machines?**

a

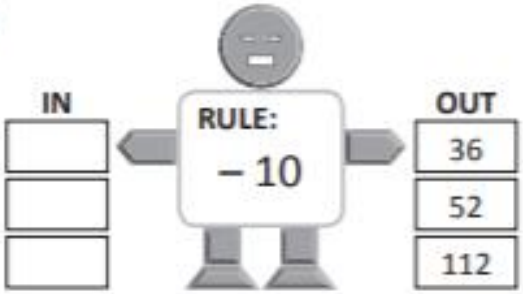


b

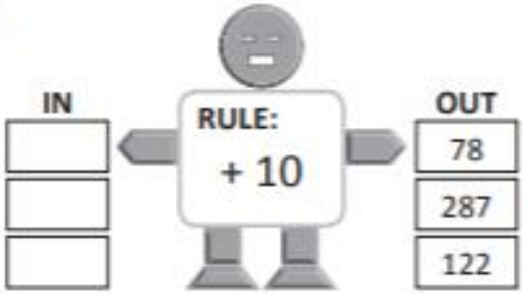

## Level 2: Predicting Growing Patterns

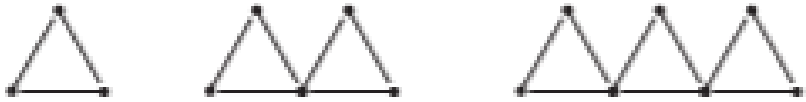

Number patterns in tables can help us with problems like this. Mia is making this sequence of shapes with matchsticks and wants to know how many she will need for 10 shapes.

**Shape 1** **Shape 2** **Shape 3**

| Shape number | 1 | 2 | 3 | 4 | 5 | 10 |
|---|---|---|---|---|---|---|
| Number of matchsticks | 3 | 6 | 9 | 12 | 15 | 30 |

× 3

To find out how many matchsticks are needed for 10 triangles, we don't need to extend the table, we can just apply the function rule:

Number of matchsticks = Shape number × 3

**1** **Complete the table for each sequence of matchstick shapes and find the number of matchsticks needed for the 10th shape.**

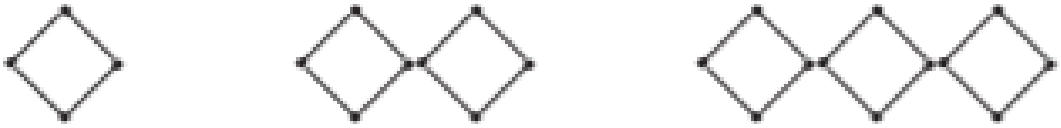

**a** Shape 1 Shape 2 Shape 3

| Shape number | 1 | 2 | 3 | 4 | 5 | 10 |
|---|---|---|---|---|---|---|
| Number of matchsticks | 4 | | | | | |

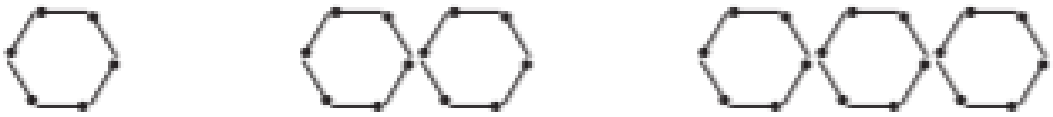

**b** Shape 1 Shape 2 Shape 3

| Shape number | 1 | 2 | 3 | 4 | 5 | 10 |
|---|---|---|---|---|---|---|
| Number of matchsticks | 6 | | | | | |

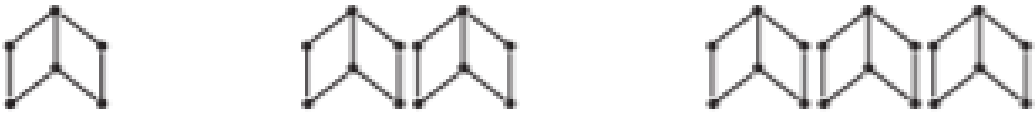

**c** Shape 1 Shape 2 Shape 3

| Shape number | 1 | 2 | 3 | 4 | 5 | 10 |
|---|---|---|---|---|---|---|
| Number of matchsticks | 7 | | | | | |

## Level 3:
## Prediction Growing Patterns with Multiple Rules

Function rules with 2 operations are easy to work out when we look at how they are linked to the multiplication tables.

| Position of number | 1 | 2 | 3 | 4 | 5 |
|---|---|---|---|---|---|
| **2 times table + 3** | **2 + 3** | **4 + 3** | **6 + 3** | **8 + 3** | **10 + 3** |
| Number pattern | 5 | 7 | 9 | 11 | 13 |
| Function rule | Multiply by 2 and then add 3 | | | | |

This table shows that the number pattern is the same as the 2 times table with 3 added to each answer.

**2** **Complete each table to show how function rules with 2 operations can be linked to multiplication tables.**

a

| Position of number | 1 | 2 | 3 | 4 | 5 |
|---|---|---|---|---|---|
| **3 times table + _____** | **3 + _____** | **6 + _____** | **9 + _____** | **12 + _____** | **15 + _____** |
| Number pattern | 7 | 10 | 13 | 16 | 19 |
| Function rule | Multiply by 3 and then add _____ | | | | |

b

| Position of number | 1 | 2 | 3 | 4 | 5 |
|---|---|---|---|---|---|
| **6 times table + _____** | **6 + _____** | **12 + _____** | **18 + _____** | **24 + _____** | **30 + _____** |
| Number pattern | 8 | 14 | 20 | 26 | 32 |
| Function rule | Multiply by 6 and then add _____ | | | | |

c

| Position of number | 1 | 2 | 3 | 4 | 5 |
|---|---|---|---|---|---|
| **____ times table + ____** | | | | | |
| Number pattern | 11 | 19 | 27 | 35 | 43 |
| Function rule | | | | | |

**3** **Complete this table to show the 4 times tables with 2 added.**

a

| Position of number | 1 | 2 | 3 | 4 | 5 |
|---|---|---|---|---|---|
| **4 times table + 2** | | | | | |
| Number pattern | | | | | |
| Function rule | | | | | |

b What would the number in the 20th position be? _____

# Patterns: Zoom Lesson 11:30am till 12pm

## Creating Patterns

### Success Criteria

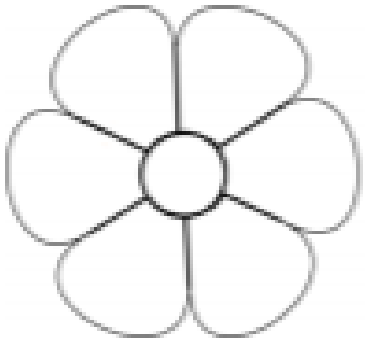

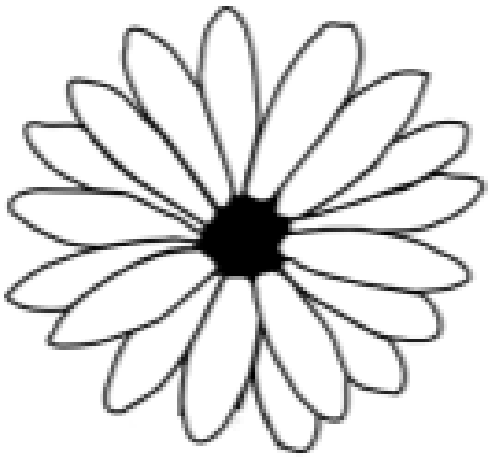

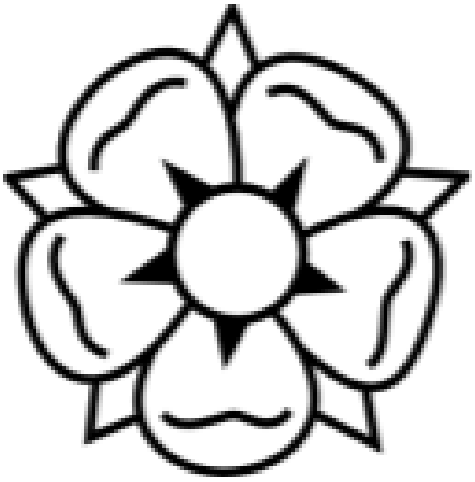

I can model, describe and then record number patterns using diagrams, or symbols

# THURSDAY – PDHPE

## Lesson 9 – All Systems Go!

Last week we learnt about the Musculoskeletal System. Remember it's made up of the bones of the skeleton, muscles, cartilage, tendons, ligaments, joints, and other connective tissue that supports and binds tissues and organs together.

**Today we are going to take a closer look at the skeleton.**

### Activity 1 – Making a moving Skeleton

Have a go at making a moving skeleton. See next page. Remember to cut very carefully around the shape. Overlap the circles of the limbs on top of each other and use split pins to secure the limbs to give them their bendability.

Fun Fact – One quarter of your bones are in your feet!!

### Activity 2 – Research the following questions

1. How many bones are in the human body?

_____

2. Which human bone is most often broken?

_____

### Activity 3 – Fill in the blanks

Use the words below to fill in the blank spaces.

femur ribs cranium phalanges pelvis

What Bone Am I?

1. There are 12 pairs of this type of bone. They form a cage to protect the heart and lungs. I am the _____.
2. This bone protects the brain from getting damaged. I am the _____.
3. This bone is large and is a frame protecting the kidneys. The bones in the legs are also attached to this bone. I am the _____.
4. I am made up of lots of smaller bones. I help you to pick things up.
   I am the _____ .
5.

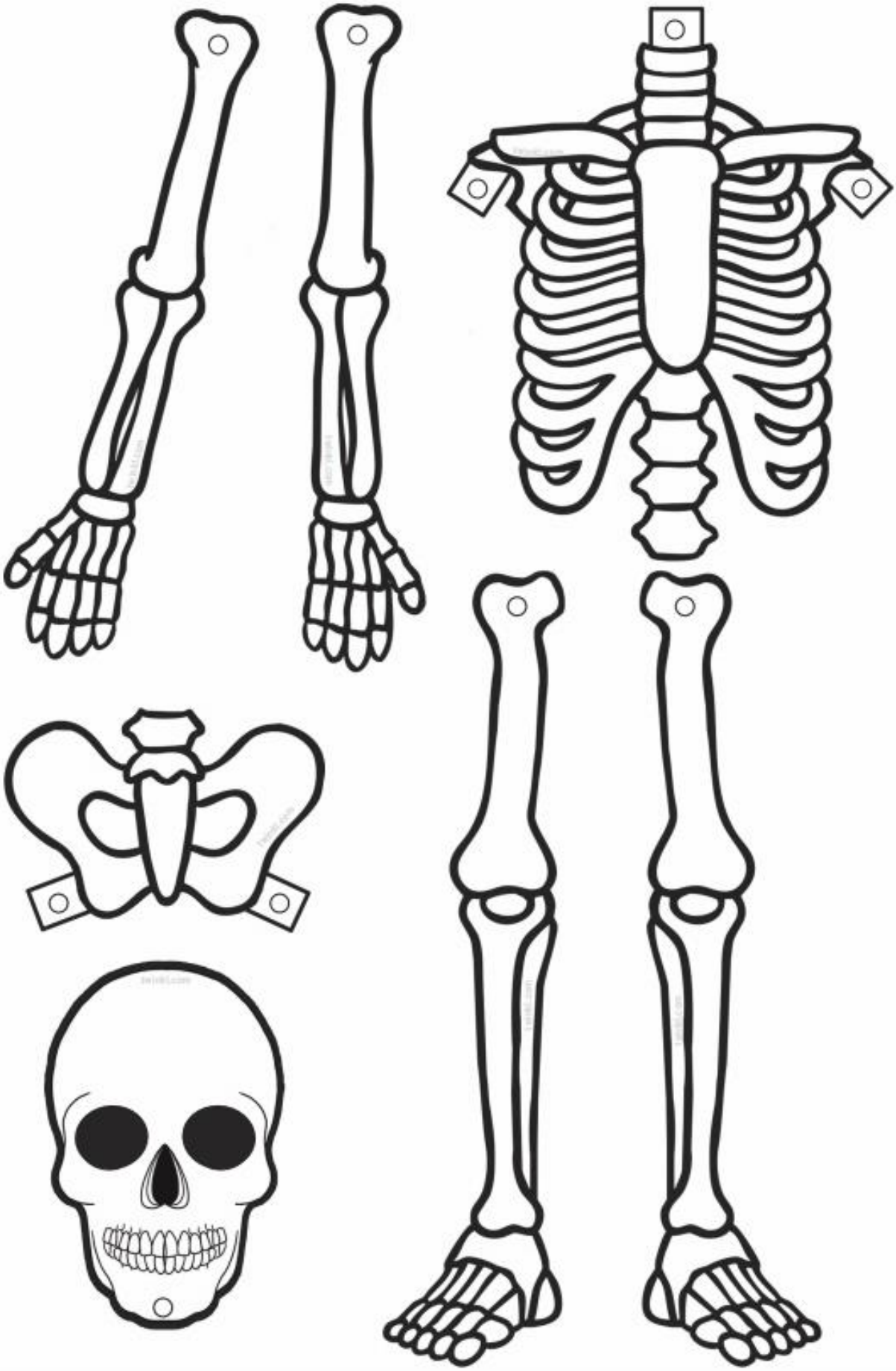

I am the largest bone in the body. I am in the leg. I am the _____ .

- This page has been left intentionally blank -

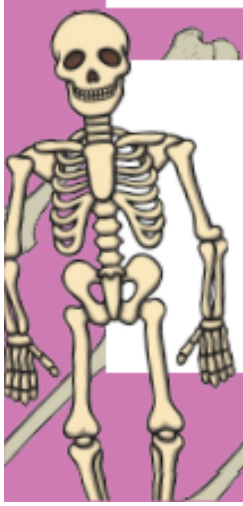

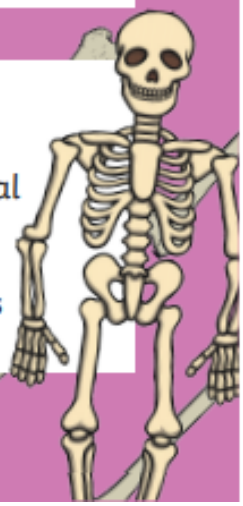

**Activity – 4 Complete the word search**

# Human Skeleton

| | | | | | | | | | | | |
|---|---|---|---|---|---|---|---|---|---|---|---|
| p | p | j | u | s | h | u | m | e | r | u | s |
| h | a | t | i | n | f | r | s | k | u | l | l |
| y | t | t | x | t | i | t | i | o | y | d | z |
| d | e | q | o | v | b | l | i | b | a | t | j |
| p | l | f | y | e | u | a | w | b | s | s | k |
| e | l | n | g | r | l | z | x | j | i | c | y |
| l | a | m | e | t | a | c | a | r | p | a | l |
| v | o | s | b | e | x | j | h | k | f | p | p |
| i | o | s | s | b | a | y | s | u | e | u | f |
| s | z | y | m | r | q | t | c | a | m | l | v |
| b | u | l | n | a | j | l | j | n | u | a | l |
| j | i | t | x | e | t | x | w | o | r | m | o |

| | | |
|---|---|---|
| Femur | Patella | Fibula |
| Tibia | Ribs | Metacarpal |
| Skull | Vertebrae | Ulna |
| Pelvis | Scapula | humerus |

**Answers for Activity 2 and 3 (in order)**

206 bones in the human body. The Clavicle or collarbone is the most often bone broken in the body. Ribs, Cranium, pelvis, phalanges, femur.

**Activity 5**

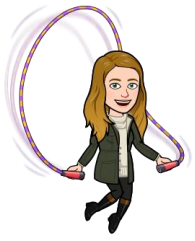

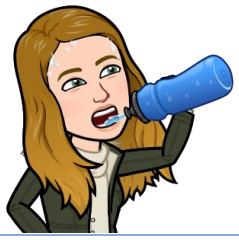

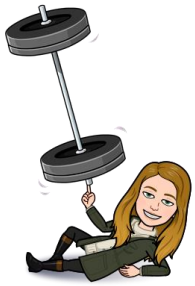

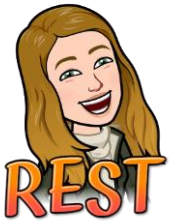

**– PE Session**

Design your own workout

Choose from the table of exercises below and put together your own workout.

| | | | |
|---|---|---|---|
| Star Jumps | Burpees | Mountain climbers | Lateral slides |
| High knees | Push ups / Push Downs | Wall sit hold | Plank |
| Squats | Forward Lunges | Sit-ups | Broad jumps |

Complete a circuit where you will do each exercise for 30 seconds with a 30 second rest between each exercise.

Round 1
Exercise 1 _____
Exercise 2 _____
Exercise 3 _____

Round 2
Exercise 1 _____
Exercise 2 _____
Exercise 3 _____

Round 3
Exercise 1 _____
Exercise 2 _____
Exercise 3 _____

You will need a safe spot to exercise, enclosed shoes a stopwatch and a drink bottle.

Make sure you spend time warming up doing each of the exercises you have chosen slowly and stretch before you start your own designer workout.

An example of a warm-up could include spiderman stretches, squats, lunges, slow push-downs, light jog or skipping on the spot.

# FRIDAY - English

## Spelling

- Ask a family member to test you on your spelling words. Don't forget to mark your attempts and work out your score.

| My Words | Mark |
|---|---|
| apear | x |
| keep | √ |
| | |
| | |
| | |
| | |
| | |
| | |
| | |
| | |
| | |
| | |
| | |
| | |
| | |
| Score: _____ / _____ | |

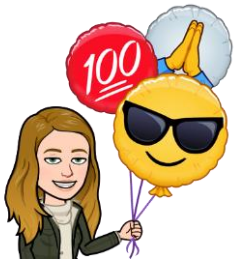


- Complete the Extension Word Find-a-Word. Words are taken from the Year 3 and Year 4 Extension Lists.

| | | | | | | | | | | | | | | | | | | | | | | |
|---|---|---|---|---|---|---|---|---|---|---|---|---|---|---|---|---|---|---|---|---|---|---|
| M | I | K | O | O | K | A | B | U | R | R | A | H | N | B | N | O | I | H | S | U | C | W |
| M | F | L | E | H | S | U | B | D | P | W | N | N | E | R | E | Z | O | D | L | L | U | B |
| H | E | I | K | O | O | R | U | U | U | D | E | O | D | O | O | T | E | S | R | I | W | L |
| C | L | O | O | W | S | B | M | A | L | R | I | I | O | O | S | Y | S | S | O | R | H | A |
| H | I | C | V | R | H | Y | Y | O | L | I | G | L | O | K | C | L | O | U | O | E | O | R |
| N | K | U | A | E | B | T | K | L | E | F | H | L | T | X | N | I | O | G | K | Z | O | R |
| I | C | S | S | I | U | N | C | I | Y | T | B | U | S | W | D | K | L | A | E | O | S | U |
| T | H | H | E | R | T | E | O | K | F | W | O | B | R | O | O | E | T | R | R | D | H | B |
| E | I | I | V | U | C | M | L | E | R | O | U | D | E | O | O | L | O | O | Y | L | H | A |
| L | L | O | L | O | H | L | L | L | E | O | R | G | D | L | T | I | O | O | A | L | T | K |
| L | D | N | O | C | E | I | U | I | H | D | H | N | N | L | S | H | F | K | M | U | A | O |
| U | H | F | W | K | R | F | B | H | C | R | O | I | U | E | R | O | J | C | B | B | P | O |
| B | O | F | L | O | W | L | P | O | T | A | O | D | W | N | E | O | I | U | U | K | T | K |
| J | O | R | O | Y | Q | U | M | O | U | G | D | D | D | I | D | D | F | C | S | E | O | I |
| E | D | U | X | Z | C | F | K | D | B | U | F | U | Q | M | N | I | U | J | H | D | O | D |
| Z | R | N | I | T | E | L | L | U | B | S | S | P | I | B | U | L | L | O | C | K | F | J |

Find the following words in the puzzle.
Words are hidden ↑ ↓ → ← and ↘ .

| | | | |
|---|---|---|---|
| AMBUSH | BUSHEL | FOOTPATH | ROOKERY |
| BROOK | BUTCHER | FULFILMENT | ROOKIE |
| BULLDOZER | CHILDHOOD | KOOKABURRA | SUGAR |
| BULLET | COURIER | LAMBSWOOL | UNDERSTOOD |
| BULLETIN | CUCKOO | LIKELIHOOD | WHOOSH |
| BULLION | CUSHION | NEIGHBOURHOOD | WOLF |
| BULLOCK | DRIFTWOOD | PUDDING | WOLVES |
| BULLOCKY | FOOTLOOSE | PULLEY | WOOLLEN |

## Reading

- **Read** one chapter of a book that you have at home. This activity can be completed at any time of the day.

### Choose your own adventure!

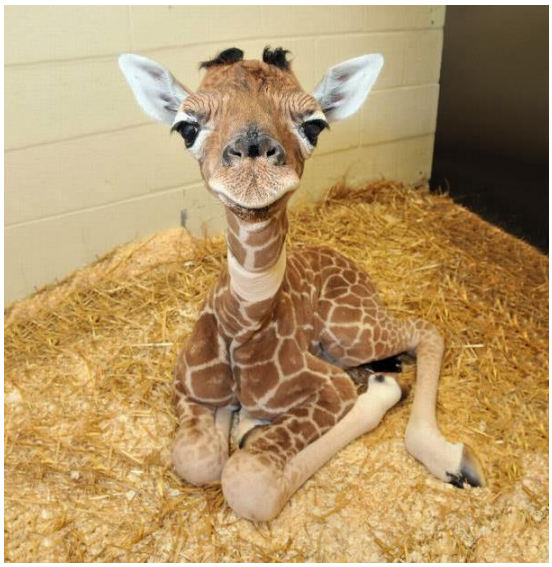

Using the book you are reading at the moment, choose an activity that you would like to complete! Have fun ☺

| | |
|---|---|
| **Design a bookmark** about the book you are reading. Include the title, author and some important information. Decorate it with pictures and drawings. | **Write a newspaper article** about a topic from the text. It could be funny or serious. |
| **Act out a section of the text** – do what the character would be doing or write a short script with the characters from the text. | **Design a new front cover for the book you are reading.** Make it visually appealing and related to the text. |

Use your own paper or the following page to complete your activity.

# Writing

## Now that you know the main elements of a podcast and have compared different types, it is time to start working on creating your own.

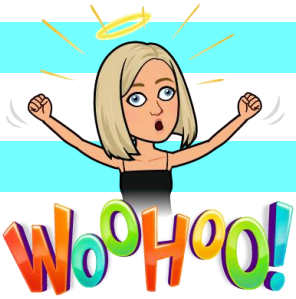


### Learning Objective

- We are learning to record and publish a podcast

### Success Criteria

- I have read over my podcast prior to recording ☺ ☺ ☺
- I have recoded my podcast using a clear voice and expression ☺ ☺ ☺
- I have ticked the review section and uploaded a copy along with my podcast to Seesaw ☺ ☺ ☺

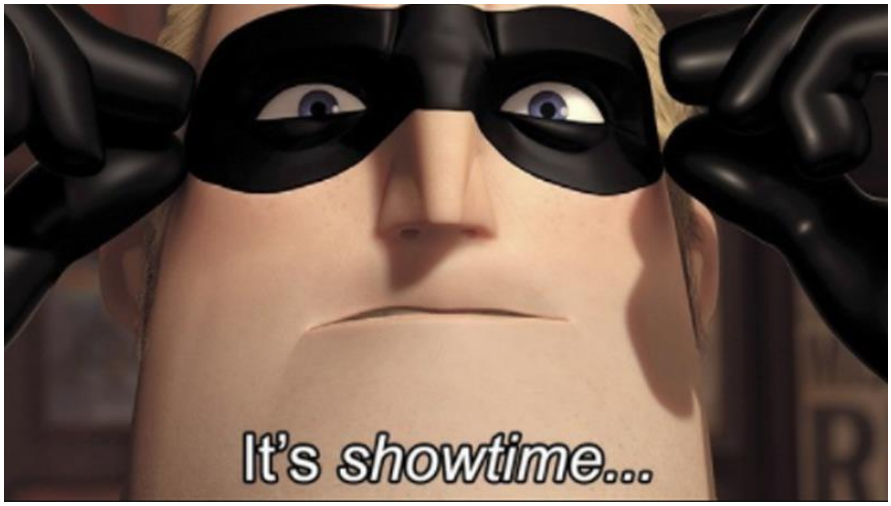


Today you will record your podcast episode using Seesaw and the script you have written this week!

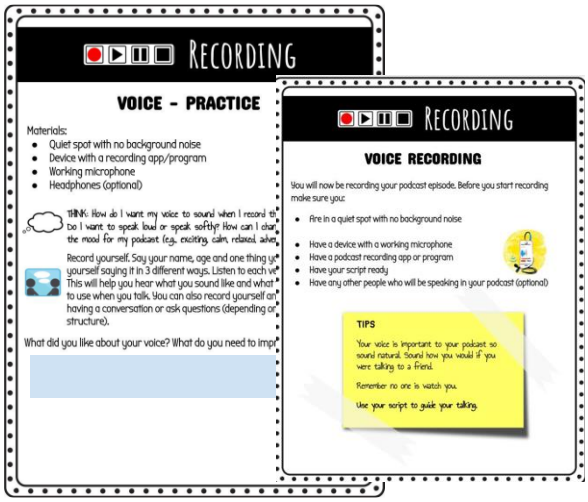

**Your task:**

RECORDING

VOICE - PRACTICE

Materials:
- Quiet spot with no background noise
- Device with a recording app/program
- Working microphone
- Headphones (optional)

THINK: How do I want my voice to sound when I record th
Do I want to speak loud or speak softly? How can I char
the mood for my podcast (e.g. exciting, calm, relaxed, adve

Record yourself. Say your name, age and one thing yo
yourself saying it in 3 different ways. Listen to each ve
This will help you hear what you sound like and what
to use when you talk. You can also record yourself on
having a conversation or ask questions (depending on
structure).

What did you like about your voice? What do you need to impr

RECORDING

VOICE RECORDING

You will now be recording your podcast episode. Before you start recording make sure you:

- Are in a quiet spot with no background noise
- Have a device with a working microphone
- Have a podcast recording app or program
- Have your script ready
- Have any other people who will be speaking in your podcast (optional)

TIPS

Your voice is important to your podcast so sound natural. Sound how you would if you were talking to a friend.

Remember no one is watch you.

Use your script to guide your talking.

1. First and most importantly, **read through your script**. Make sure you are happy with your content and that you are aware of what you have to say.
2. Complete the **Voice-Practice activities** on pages 14 and 15 of your **Podcast Planner**.
3. **Record your podcast episode on Seesaw using the microphone function.** It should be no longer than 5 minutes.
4. **Re listen to your podcast** to make sure you are happy.
5. **Review** your podcast using the review sheet and attach a photo to your Seesaw post.

# FRIDAY - Mathematics

**Minute Maths**

## Counting in 6s Spring Maze

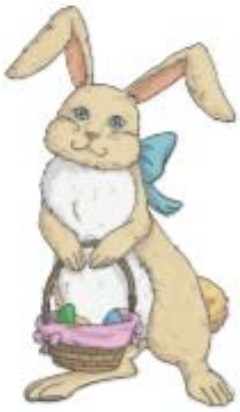

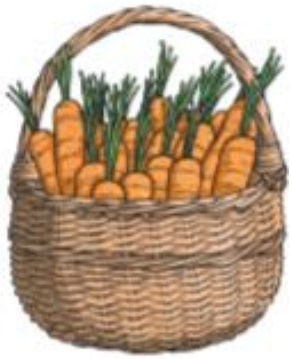

Help the rabbit find the path through the maze to the carrots by counting on in sixes from zero.

| | | | | | | |
|---|---|---|---|---|---|---|
| 0 | 12 | 18 | 24 | 30 | 18 | 12 |
| 6 | | 24 | | 24 | | 18 |
| 12 | 18 | 24 | 30 | 36 | 30 | 24 |
| 66 | | 42 | | 42 | | 36 |
| 90 | 84 | 72 | 66 | 60 | 54 | 48 | 36 | 42 |
| 96 | | 78 | | 78 | | 60 | | 48 |
| 102 | 96 | 84 | 90 | 96 | 78 | 66 | 60 | 54 |
| 108 | | 96 | | 102 | | 84 |
| 120 | 114 | 108 | 102 | 108 | 114 | 120 |
| 108 | | 114 | | 102 | | 126 |
| 114 | 126 | 120 | 126 | 120 | 114 | 108 |

# Problem Solving

## Level 1:

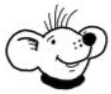

### Puzzle time

**Not three in a line!**

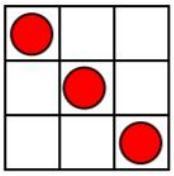

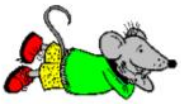

**This 3 x 3 square has three counters in it in a row.**

But what I want to know is how many counters you can place without getting three in a row! You can have one or two in a row but not three!

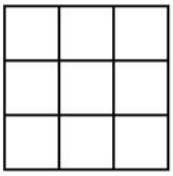

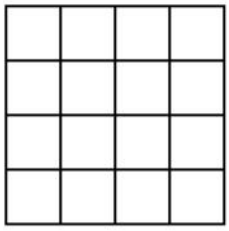

And then...how many counters can you put in a 4 x 4 square without getting three in a row!

## Level 2:

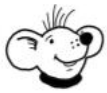

### Puzzle time

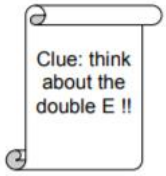

**Ten tents**

A little bit of logical thinking needed for this one, I think!

Each letter is worth a number of points. The points are added up to make the total for the word.

Try to work out the number of points for each letter and then find the value of the last word.

TEE = 4

TEN = 6

NEST = 10

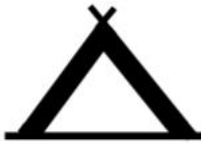

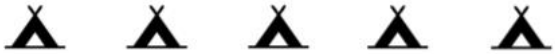

TENTS = ?

How many points would TENTS get?

## Level 3:



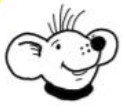

### Puzzle time

**20 Golden rings**



King Ratticus was coming up to his 20th birthday. He decided he wanted a special treat so he called for Goldie, his goldsmith, who could make anything out of gold.

"Goldie, I want you to make me 20 gold rings, one for each year of my life, to fit on my fingers and toes. Oh, and by the way, see Queen Ratticus for payment."

Goldie went away and made the 20 gold rings. He then went to see the Queen for payment.

"Well, Goldie, they are excellent, but how much will they cost?" asked the Queen.

"My dear Queen, they are not cheap!" said Goldie, "they are one million pounds in all….or you could pay £1 for the first ring, £2 for the second, £4 for the third, £8 for the fourth and so on, doubling the cost for each ring."

" I can't afford a million pounds," said the queen, "so I will pay by the second way, it will be much cheaper!"

**Was she right ?**

**Did she save money or not?**

**How much did it cost her?**

# Zoom Lesson 11:30am till 12pm

## Designing Patterns

**I can create my own repeating pattern**

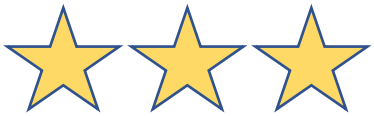

"A repeated form or design that is used to decorate something."

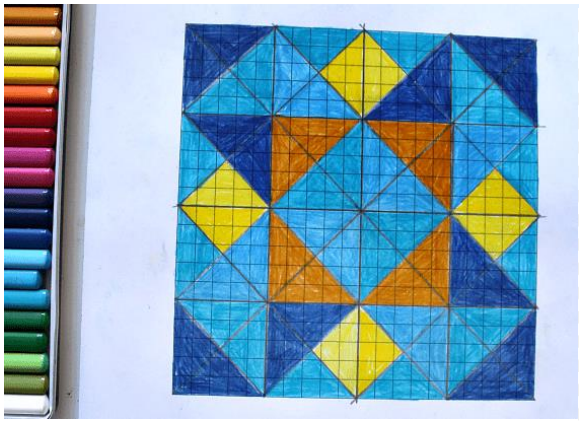

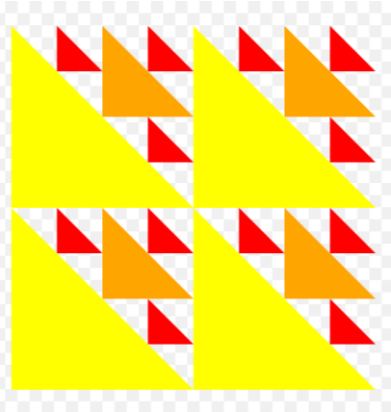

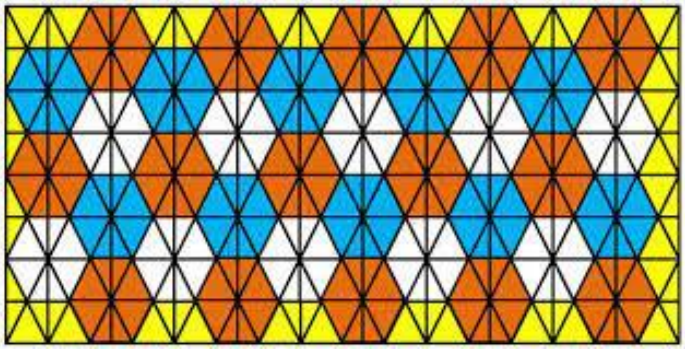

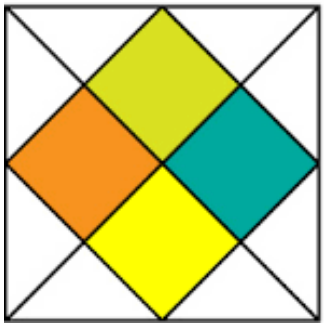

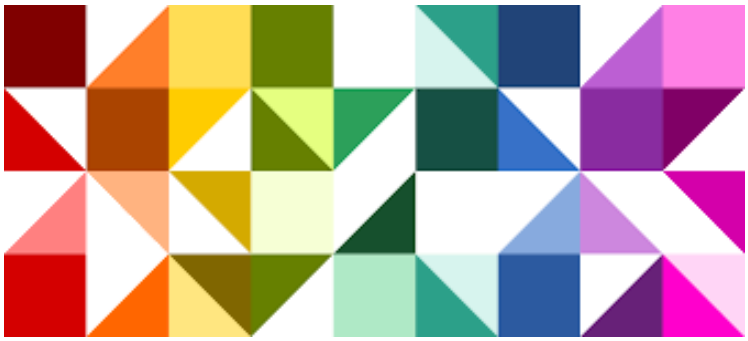

# FRIDAY – FUNDAY!

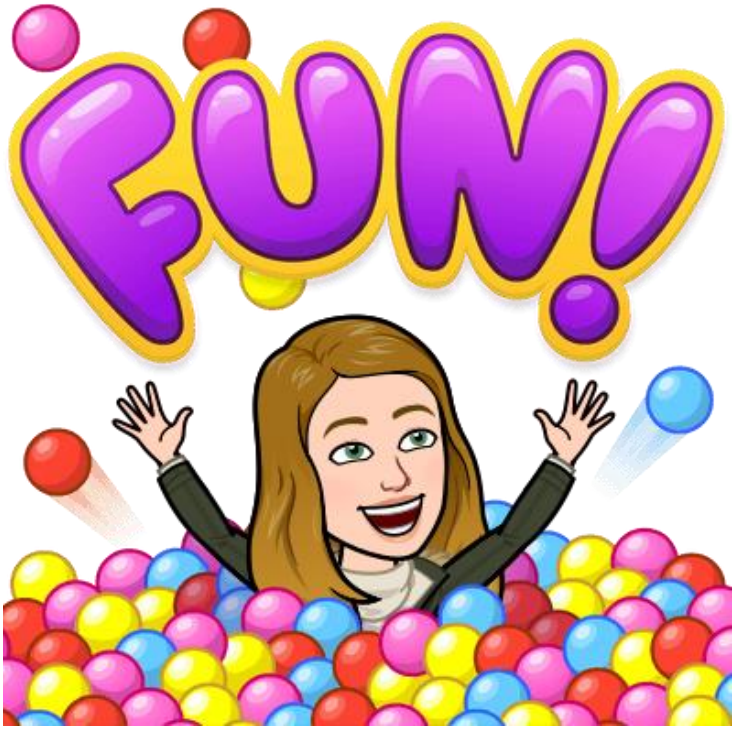


**Put on your favourite music and spend the afternoon completing some fun activities**

## Under the Lights Multiplication Mosaic

Solve the multiplication problems to reveal the hidden picture. Each answer has a special colour.

0 - 10 = black
11 - 20 = red
21 - 30 = orange
31 - 40 = yellow
41 - 60 = green
61 - 80 = blue
81 - 100 = purple
>100 = pink

| | | | | | | | | | | | |
|---|---|---|---|---|---|---|---|---|---|---|---|
| 3 × 6 | 2 × 6 | 4 × 7 | 2 × 11 | 5 × 6 | 4 × 9 | 1 × 9 | 9 × 4 | 10 × 6 | 5 × 11 | 7 × 7 |
| 2 × 7 | 11 × 2 | 3 × 9 | 3 × 8 | 5 × 8 | 6 × 1 | 6 × 6 | 1 × 7 | 8 × 6 | 5 × 9 | 9 × 8 |
| 3 × 8 | 4 × 7 | 4 × 10 | 3 × 12 | 6 × 6 | 3 × 2 | 6 × 7 | 4 × 1 | 8 × 8 | 6 × 11 | 11 × 6 |
| 2 × 11 | 8 × 4 | 6 × 6 | 4 × 9 | 7 × 7 | 5 × 1 | 5 × 2 | 10 × 7 | 7 × 9 | 12 × 6 | 9 × 9 |
| 6 × 6 | 4 × 10 | 7 × 5 | 11 × 4 | 9 × 1 | 2 × 2 | 8 × 8 | 9 × 7 | 7 × 11 | 8 × 12 | 12 × 7 |
| 5 × 7 | 6 × 6 | 7 × 7 | 1 × 10 | 12 × 4 | 3 × 3 | 10 × 7 | 7 × 9 | 11 × 9 | 9 × 11 | 12 × 8 |
| 4 × 9 | 5 × 9 | 1 × 7 | 5 × 12 | 8 × 8 | 1 × 6 | 3 × 1 | 12 × 8 | 7 × 12 | 9 × 10 | 10 × 12 |
| 5 × 12 | 10 × 6 | 2 × 4 | 9 × 7 | 1 × 6 | 3 × 3 | 12 × 8 | 1 × 7 | 10 × 10 | 11 × 12 | 9 × 12 |
| 12 × 4 | 11 × 5 | 1 × 4 | 10 × 7 | 8 × 9 | 5 × 2 | 10 × 10 | 2 × 4 | 11 × 11 | 12 × 11 | 12 × 9 |
| 9 × 5 | 10 × 7 | 8 × 8 | 4 × 2 | 7 × 1 | 1 × 6 | 10 × 1 | 9 × 12 | 12 × 9 | 12 × 10 | 2 × 6 |
| 7 × 11 | 8 × 8 | 6 × 11 | 10 × 10 | 9 × 9 | 5 × 2 | 11 × 12 | 11 × 11 | 10 × 11 | 7 × 2 | 2 × 7 |
| 10 × 7 | 9 × 8 | 12 × 7 | 4 × 2 | 12 × 8 | 1 × 5 | 12 × 9 | 12 × 9 | 5 × 3 | 3 × 6 | 2 × 6 |
| 12 × 6 | 10 × 10 | 1 × 6 | 1 × 1 | 3 × 2 | 2 × 5 | 9 × 12 | 5 × 3 | 2 × 10 | 5 × 3 | 4 × 6 |
| 8 × 12 | 11 × 9 | 8 × 12 | 3 × 2 | 1 × 9 | 11 × 11 | 3 × 6 | 2 × 6 | 5 × 3 | 5 × 6 | 5 × 5 |

# Healthy Eating Code Breaker

Solve the calculations using the code below and find answers to the questions about healthy eating.

| A | B | C | D | E | F | G | H | I | J | K | L | M |
|---|---|---|---|---|---|---|---|---|---|---|---|---|
| 1 | 2 | 3 | 4 | 5 | 6 | 7 | 8 | 9 | 10 | 11 | 12 | 13 |
| N | O | P | Q | R | S | T | U | V | W | X | Y | Z |
| 14 | 15 | 16 | 17 | 18 | 19 | 20 | 21 | 22 | 23 | 24 | 25 | 26 |

1. The food a person or animal eats is its...

| | Answer | Letter |
|---|---|---|
| $\frac{1}{2}$ of 8 | | |
| $\frac{1}{2}$ of 18 | | |
| $\frac{1}{2}$ of 10 | | |
| Double 10 | | |

2. Milk, cheese and yoghurts are in which food group?

| | Answer | Letter |
|---|---|---|
| 2 × 2 | | |
| 4 ÷ 4 | | |
| 18 ÷ 2 | | |
| 6 × 3 | | |
| 5 × 5 | | |

3. How many portions of fruit and vegetables should you eat every day, at least?

| | Answer | Letter |
|---|---|---|
| 24 - 18 | | |
| 20 - 11 | | |
| 30 - 8 | | |
| 17 - 12 | | |

4. Sweets, cakes and fizzy drinks can contain high levels of which ingredient?

| | Answer | Letter |
|---|---|---|
| 30 - 11 | | |
| 15 + 6 | | |
| 48 - 41 | | |
| 40 - 39 | | |
| 30 - 12 | | |

5. An animal that feeds mostly on meat is known as a ....

| | Answer | Letter |
|---|---|---|
| $\frac{1}{4}$ of 12 | | |
| $\frac{1}{2}$ of 2 | | |
| Double 9 | | |
| Double 7 | | |
| $\frac{1}{3}$ of 27 | | |
| Double 11 | | |
| $\frac{3}{4}$ of 20 | | |
| $\frac{3}{4}$ of 24 | | |
| $\frac{1}{5}$ of 25 | | |




**Other ideas….**

create a scavenger hunt for someone in your family to complete

create your own code breaker

invent a new game









create an obstacle course and time yourself completing it

help someone with a job around the house

create a word search or crossword based on a topic that you lots about

free choice! – find an activity away from a screen to enjoy

# EXQUISITE CORPSE – DRAWING GAME

Exquisite Corpse is a drawing game that was first played in the palours of Paris by Surrealist artists including Marcel Duchamp, Yves Tanguy and Andre Breton almost 100 years ago.

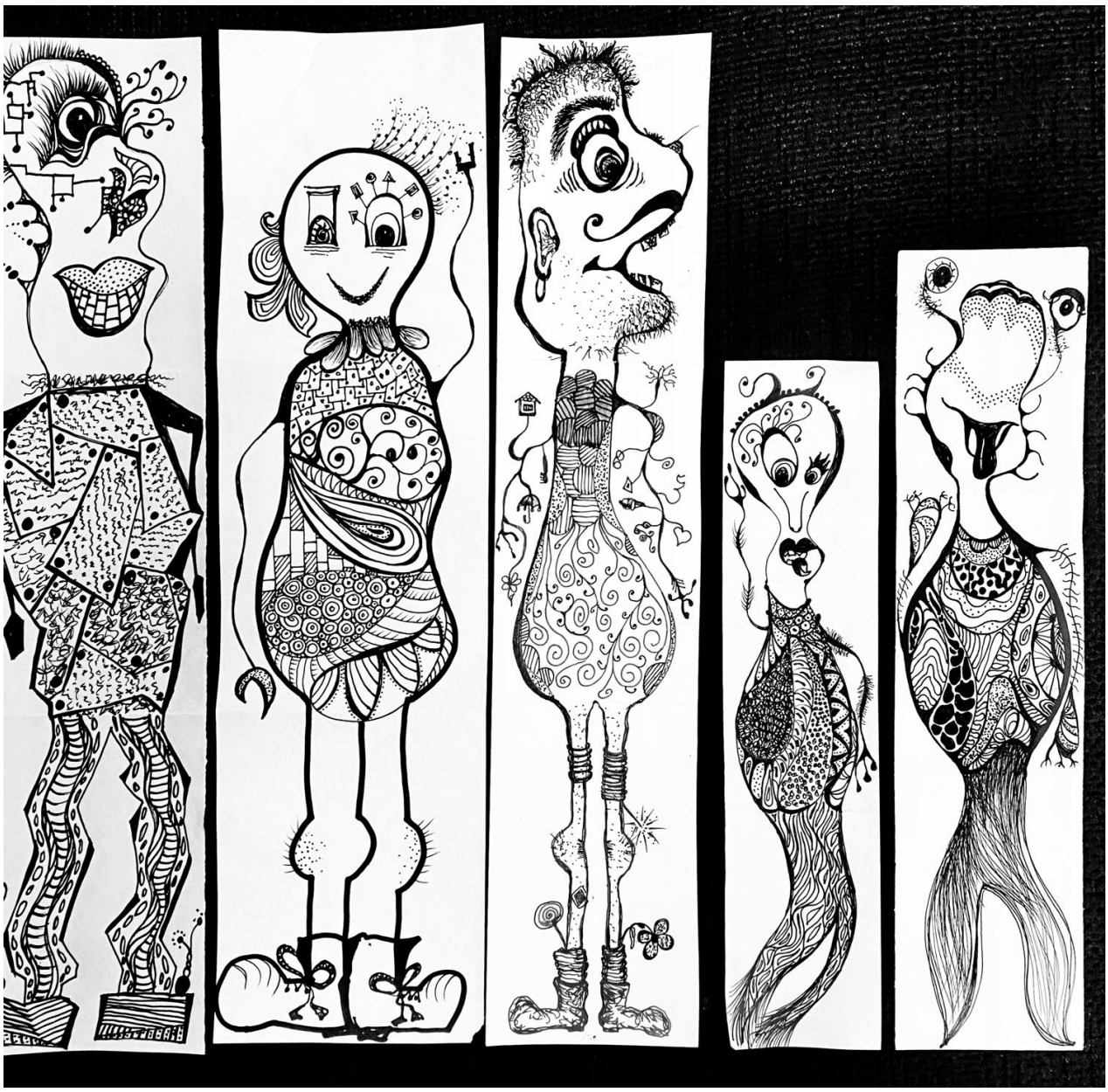

Here are some of my Exquisite Corpses, I can't wait to see yours.

I have created a YouTube clip to give you some instruction on how to begin.

https://www.youtube.com/watch?v=oEMEe_alZsw

## The Wacky Professor's Treasure – Riddle

Greetings friends, I'm sad to say, you won't get to my treasure,
It's locked away behind a code for safety and good measure.

But if you crack the clues below, perhaps you'll have some luck,
So read each very carefully, and try not to get stuck.

The word search hides word number one, and I hope you have concluded,
That the word you'll need to start the code is the one that's been excluded.

A doing word comes next in line, like 'walk', or 'run' or 'play',
The verb you need is one we do at least three times a day.

The third word had been scrambled up, but now it's nice and neat.
You'll need to pick the noun from there that's something you can eat.

The homophones are next in line, so work without delay,
It's time to find the number 'four', written a new way.

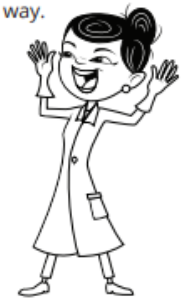

The set of keypad digits are protecting the last word,
If you think you can crack this code, that's utterly absurd!

teachstarter



## Find the words below, in their contraction form, in the word search table.

| | | | | | | | | | |
|---|---|---|---|---|---|---|---|---|---|
| k | n | i | j | e | y | f | o | d | ' |
| z | s | h | e | ' | l | l | a | i | ' |
| t | w | ' | g | h | f | ' | q | d | p |
| ' | m | e | ' | d | p | n | g | n | a |
| n | s | h | o | u | l | d | n | ' | t |
| o | x | d | w | a | s | n | ' | t | i |
| d | j | c | o | v | r | u | m | o | h |
| l | ' | q | n | w | e | ' | l | l | b |
| ' | h | e | ' | s | b | r | ' | c | ' |
| k | s | ' | t | h | a | t | ' | s | t |

was not
did not
will not
should not
we are

do not
she will
that is
we will
he is

teachstarter



## Fill in the missing words on the table below.

| **Past** (already done) | **Present** (doing now) | **Future** (will do) |
|---|---|---|
| walked | | |
| | | will look |
| | | will eat |
| | sleeping | |
| ran | | |
| | | will sit |
| | driving | |

teachstarter



## Unscramble the nouns below. The first letter of each word is in bold.

oub**a**cpdr - _____

eoctr**s**o - _____

piegt**s**aht - _____

lbea**u**rml - _____

eoprt**c**mu - _____

teachstarter

## The Wacky Professor's Treasure – Homophones

**Write a homophone for each of the words below.**

cent - _____

write - _____

flower - _____

four - _____

sail - _____

mail - _____

pear - _____

see - _____

teachstarter

## The Wacky Professor's Treasure – Keypad Code

| | | |
|---|---|---|
| 1 | ABC 2 | DEF 3 |
| GHI 4 | JKL 5 | MNO 6 |
| PQRS 7 | TUV 8 | WXYZ 9 |
| * | 0 | # |

Work out what word is being used as the security code by using the letters associated with the numbers on the keyboard.

**Clue: meal**

| | | | | | |
|---|---|---|---|---|---|
| _____ | _____ | _____ | _____ | _____ | _____ |
| 3 | 4 | 6 | 6 | 3 | 7 |

teachstarter

## The Wacky Professor's Treasure – Answers

**Answers**

| Past (already done) | Present (doing now) | Future (will do) |
|---|---|---|
| walked | ***walking*** | ***will walk*** |
| ***looked*** | ***looking*** | will look |
| ***ate*** | ***eating*** | will eat |
| ***slept*** | sleeping | ***will sleep*** |
| ran | ***running*** | ***will run*** |
| ***sat*** | ***sitting*** | will sit |
| ***drove*** | driving | ***will drive*** |

oubacpdr - ***cupboard***
eoctrso - ***scooter***
piegtsaht - ***spaghetti***
lbeaurmll - ***umbrella***
eoprtcmu - ***computer***

cent - ***scent/sent***
write - ***right/rite***
flower - ***flour***
four - ***for***
sail - ***sale***
mail - ***male***
pear - ***pair***
see - ***sea***

| d | i | n | n | e | r |
|---|---|---|---|---|---|
| 3 | 4 | 6 | 6 | 3 | 7 |

teachstarter

## The Wacky Professor's Treasure – Answers

**Riddle Answer - *We're eating spaghetti for dinner.***

**Answers**

| | | | | | | | | | | | |
|---|---|---|---|---|---|---|---|---|---|---|---|
| k | n | i | j | e | y | f | o | d | ' | | |
| z | s | h | e | ' | l | l | a | i | ' | | |
| t | w | ' | g | h | f | ' | q | d | p | | |
| ' | m | e | ' | d | p | n | g | n | a | | |
| n | s | h | o | u | l | d | n | ' | t | | |
| o | x | d | w | a | s | n | ' | t | i | | |
| d | j | c | o | v | r | u | m | o | h | | |
| l | ' | q | n | w | e | ' | l | l | b | | |
| ' | h | e | ' | s | b | r | ' | c | ' | | |
| k | s | ' | t | h | a | t | ' | s | t | | |

~~was not~~ ~~did not~~ ~~will not~~ ~~should not~~ ~~we are~~

~~do not~~ ~~she will~~ ~~that is~~ ~~we will~~ ~~he is~~

teachstarter

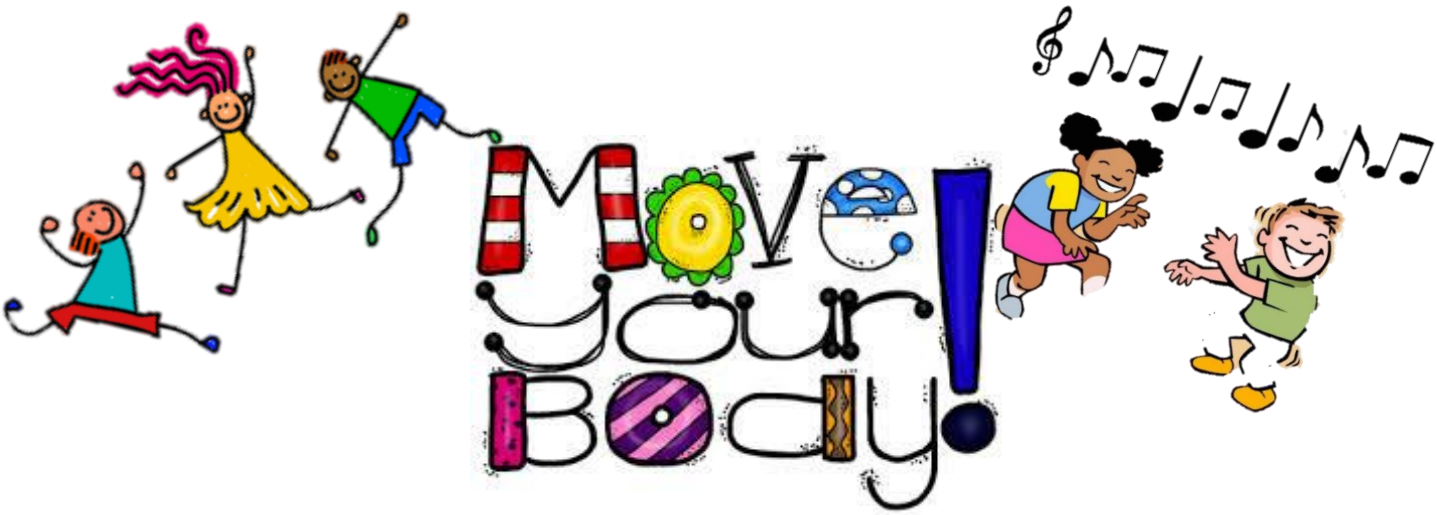


**Here are some links to activities to give your brain a break and move your body!**

https://www.youtube.com/watch?v=LaB9c3kQkfU

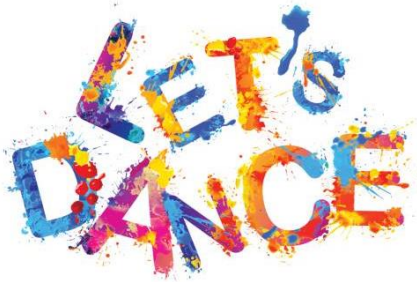


SCAN ME

https://youtu.be/zM3GZ9RjumU

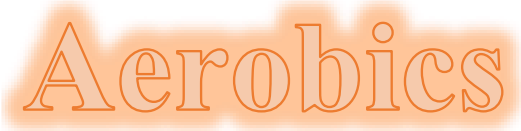


SCAN ME

https://www.youtube.com/watch?v=-uKEuikMrRo

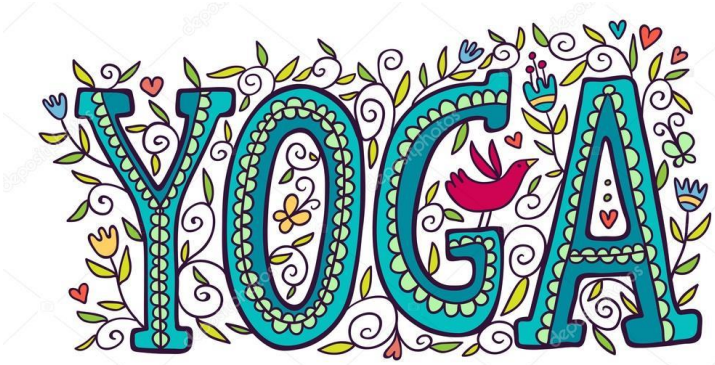


SCAN ME

# Mathematics Answers

## Monday

### Level 1:

**Number Patterns**

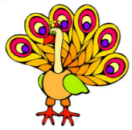

Write the numbers that come next.

1. 1, 3, 5, 7, 9, 11, 13, 15 ...
2. 2, 4, 6, 8, 10, 12, 14, 16 ...
3. 24, 34, 44, 54, 64, 74, 84 ...
4. 3, 6, 9, 12, 15, 18, 21, 24 ...
5. 35, 40, 45, 50, 55, 60, 65 ...
6. 11, 22, 33, 44, 55, 66, 77 ...
7. 9, 19, 29, 39, 49, 59, 69 ...

### Level 2:

**Repeating Patterns**

Look at the patterns in each row. Fill in the blanks by drawing the shapes that continue the pattern.

a. □○○□□○□○○□ □ ○ □

b. ⇧⇧⇩⇩⇧⇩⇧⇩⇧⇧⇩⇩⇧⇩ ⇧ ⇩ ⇧

c. ABACADAEAFA G A H

d. ◇⬡○◇◇⬡⬡○○◇◇◇ ⬡ ⬡ ⬡

e. 123321123211 2

### Level 3:

**Picture Patterns**

Continue the patterns and answer the questions.

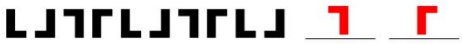

What will the 13th shape in this pattern be? L

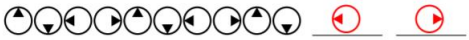

What will the 17th shape in this pattern be?

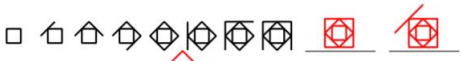

What will the 12th shape in this pattern be?

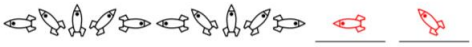

What will the 15th shape in this pattern be?

## Tuesday

### Level 1:

1.

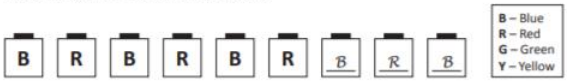

Look at this colour pattern made with cubes. What comes next? Write the letters on the blank cubes then colour them in.

2.

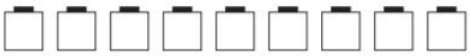

Make your own colour pattern with these cubes using colours from the box above. You can colour them or just write the letter.

*Answers will vary.*

3.

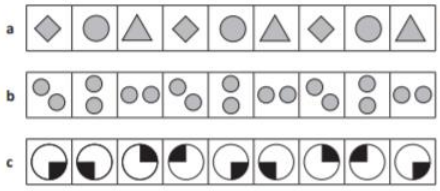

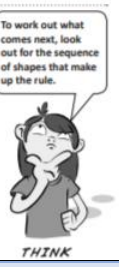

In these shape patterns, draw the missing shapes.

## Tuesday

### Level 2:

1. **Try these number pattern tables.**

At a party, one child receives 3 chocolates. Complete the table to show how many chocolates different numbers of students receive. Show how many 20 receive.

| Number of children | 1 | 2 | 3 | 4 | 5 | 20 |
|---|---|---|---|---|---|---|
| Number of chocolates | 3 | 6 | 9 | 12 | 15 | 60 |

2.

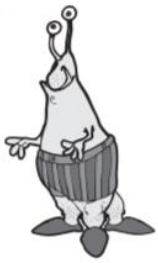

**Alfred is a type of alien from the Planet Trampolon. The surface of Planet Trampolon is like walking on a trampoline. That is why Alfred and all his race of aliens need 3 legs – for extra balance. They also have 2 antennae and 4 fingers on each hand.**

Complete the number pattern tables to show the number of different body parts for different amounts of aliens.

a

| Number of aliens | 1 | 2 | 3 | 4 | 20 |
|---|---|---|---|---|---|
| Number of antennae | 2 | 4 | 6 | 8 | 40 |

b

| Number of aliens | 1 | 2 | 3 | 4 | 20 |
|---|---|---|---|---|---|
| Number of fingers on each hand | 4 | 8 | 12 | 16 | 80 |

c

| Number of aliens | 1 | 2 | 3 | 4 | 20 |
|---|---|---|---|---|---|
| Number of legs | 3 | 6 | 9 | 12 | 60 |

### Level 3:

**View answer**

Answer : 10

Difference of numbers in first two pentagons is in third pentagon at same location.

difference of

2,5 = 3

4,5 = 1

7,9 = 2

6,11 = 5

1,10 = 9

So, answer is 10.

### Level Brain melt:

Will be posted on Seesaw in the afternoon

## Wednesday

# Challenge Question:

**Each of these kids wrote the first 3 numbers of a skip counting pattern of 6, starting at different numbers. Each kid's sequence goes down the column. Imagine the sequence continues.**

| Mel | Brianna | Brad | Gen | Jo | Kate |
|---|---|---|---|---|---|
| 1 | 2 | 3 | 4 | 5 | 6 |
| 7 | 8 | 9 | 10 | 11 | 12 |
| 13 | 14 | 15 | 16 | 17 | 18 |

**a** Who had the number 42 in their column? *Kate*

**b** Who had the number 50 in their column? *Brianna*

## Thursday

### Level 1:

**1** **Look carefully at the numbers going *in* these function machines and the numbers coming out. What is the rule?**

**a**

| IN | RULE: | OUT |
|---|---|---|
| 5 | × 3 | 15 |
| 8 | | 24 |
| 9 | | 27 |

**b**

| IN | RULE: | OUT |
|---|---|---|
| 4 | × 6 | 24 |
| 7 | | 42 |
| 9 | | 54 |

**2** **What numbers will come *out* of these function machines?**

**a**

| IN | RULE: | OUT |
|---|---|---|
| 3 | × 8 | 24 |
| 4 | | 32 |
| 7 | | 56 |

**b**

| IN | RULE: | OUT |
|---|---|---|
| 24 | ÷ 8 | 3 |
| 48 | | 6 |
| 72 | | 9 |

**3** **What numbers go *in* to these number function machines?**

**a**

| IN | RULE: | OUT |
|---|---|---|
| 46 | – 10 | 36 |
| 62 | | 52 |
| 122 | | 112 |

**b**

| IN | RULE: | OUT |
|---|---|---|
| 68 | + 10 | 78 |
| 277 | | 287 |
| 112 | | 122 |

### Level 2:

**a**

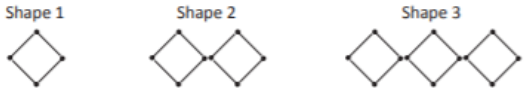


| Shape number | 1 | 2 | 3 | 4 | 5 | **10** |
|---|---|---|---|---|---|---|
| Number of matchsticks | 4 | 8 | 12 | 16 | 20 | 40 |

**b**

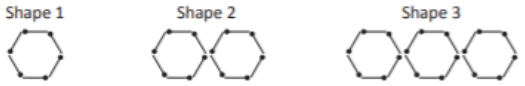


| Shape number | 1 | 2 | 3 | 4 | 5 | **10** |
|---|---|---|---|---|---|---|
| Number of matchsticks | 6 | 12 | 18 | 24 | 30 | 60 |

**c**

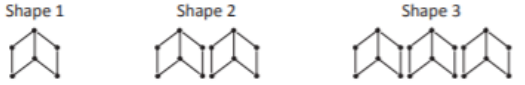


| Shape number | 1 | 2 | 3 | 4 | 5 | **10** |
|---|---|---|---|---|---|---|
| Number of matchsticks | 7 | 14 | 21 | 28 | 35 | 70 |

### Level 3:

**2** **Complete each table to show how function rules with 2 operations can be linked to multiplication tables.**

**a**

| Position of number | 1 | 2 | 3 | 4 | 5 |
|---|---|---|---|---|---|
| **3 times table + 4** | **3 + 4** | **6 + 4** | **9 + 4** | **12 + 4** | **15 + 4** |
| Number pattern | 7 | 10 | 13 | 16 | 19 |
| Function rule | Multiply by 3 and then add 4 | | | | |

**b**

| Position of number | 1 | 2 | 3 | 4 | 5 |
|---|---|---|---|---|---|
| **6 times table + 2** | **6 + 2** | **12 + 2** | **18 + 2** | **24 + 2** | **30 + 2** |
| Number pattern | 8 | 14 | 20 | 26 | 32 |
| Function rule | Multiply by 6 and then add 2 | | | | |

**c**

| Position of number | 1 | 2 | 3 | 4 | 5 |
|---|---|---|---|---|---|
| **8 times table + 3** | **8 + 3** | **16 + 3** | **24 + 3** | **32 + 3** | **40 + 3** |
| Number pattern | 11 | 19 | 27 | 35 | 43 |
| Function rule | Multiply by 8 then add 3 | | | | |

**3** **Complete this table to show the 4 times tables with 2 added.**

**a**

| Position of number | 1 | 2 | 3 | 4 | 5 |
|---|---|---|---|---|---|
| **4 times table + 2** | **4 + 2** | **8 + 2** | **12 + 2** | **16 + 2** | **20 + 2** |
| Number pattern | 6 | 10 | 14 | 18 | 22 |
| Function rule | Multiply by 4 then add 2 | | | | |

**b** What would the number in the 20th position be? $4 \times 20 + 2 = 82$

## Friday

### Level 1:

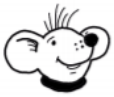

**Puzzle time**

Not three in a line - answers

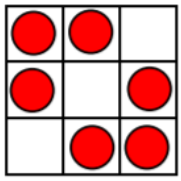

You can place a maximum of six counters in a 3 x 3 grid without getting three in a row.

There is more than one way of arranging these 6.

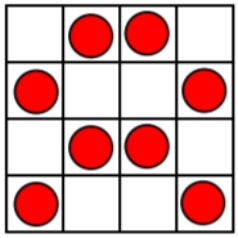

You can place a maximum of eight counters in a 4 x 4 grid without getting three in a row.

### Level 2:

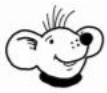

**Puzzle time**

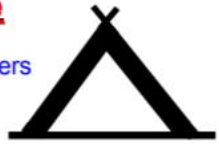

Ten tents - answers

Remember the clue: think about the double E !!

Get this and you will crack the answer!

TEE = 4

TEN = 6

NEST = 10

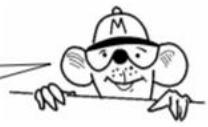

Well the clue should have helped. Let's take a look:

TEE = 4

T can not be 1 because EE can not add up to 3.

T can not be three because EE can not add up to 1. So T must be 2.

If T is 2 then E must be 1 to make TEE add up to 4.

If T is 2 and E is 1, then N must be 3. (ten = 6)

This means S must be 4 to make NEST add up to 10.

So TENTS = 2 + 1 + 3 + 2 + 4 = 12

Well done everyone who got the correct answer!

### Level 3:

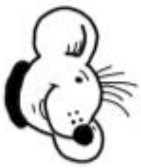

**Puzzle time**

**20 Golden rings - answers**

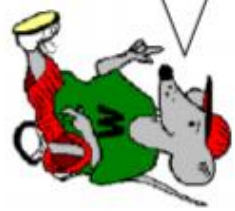

Queen Ratticus can really cause some confusion - even if you use a calculator. Remember, the queen could have paid one million pounds or £1 for the first, doubling each time. The second method works out like this:

Cost of each ring:

1. £1
2. £2
3. £4
4. £8
5. £16
6. £32
7. £64
8. £128
9. £256
10. £512
11. £1 024
12. £2 048
13. £4 096
14. £8 192
15. £16 384
16. £32 768
17. £65 536
18. £131 072
19. £262 144
20. £524 288

Not the answer!!

Now, the trick here is to add up the total for 20 rings - quite a challenge and it is also easy to forget to do!! But there is a quick way of finding the total .....

Helpful hint: to add up the total, take the last number, double it and then subtract 1.
eg to add 1 + 2 + 4 + 8, double 8 which is 16, subtract 1 which leaves 15.
So.... the total for 20 rings is £525288 doubled which is £1 048 576, subtract 1, which is:

**£1 048 575.** ← the answer

So.... Queen Ratticus paid £48 575 more by paying the second way!

# Reading Answers

## Comprehension

Sheet A

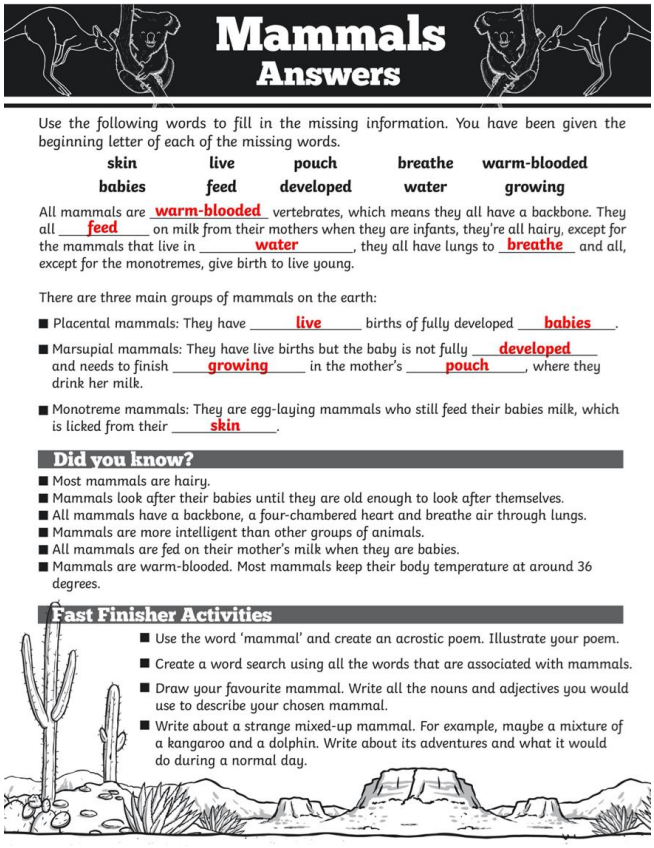

**Mammals**
**Answers**

Use the following words to fill in the missing information. You have been given the beginning letter of each of the missing words.

**skin** **live** **pouch** **breathe** **warm-blooded**
**babies** **feed** **developed** **water** **growing**

All mammals are **warm-blooded** vertebrates, which means they all have a backbone. They all **feed** on milk from their mothers when they are infants, they're all hairy, except for the mammals that live in **water**, they all have lungs to **breathe** and all, except for the monotremes, give birth to live young.

There are three main groups of mammals on the earth:

- Placental mammals: They have **live** births of fully developed **babies**.
- Marsupial mammals: They have live births but the baby is not fully **developed** and needs to finish **growing** in the mother's **pouch**, where they drink her milk.
- Monotreme mammals: They are egg-laying mammals who still feed their babies milk, which is licked from their **skin**.

**Did you know?**

- Most mammals are hairy.
- Mammals look after their babies until they are old enough to look after themselves.
- All mammals have a backbone, a four-chambered heart and breathe air through lungs.
- Mammals are more intelligent than other groups of animals.
- All mammals are fed on their mother's milk when they are babies.
- Mammals are warm-blooded. Most mammals keep their body temperature at around 36 degrees.

**Fast Finisher Activities**

- Use the word 'mammal' and create an acrostic poem. Illustrate your poem.
- Create a word search using all the words that are associated with mammals.
- Draw your favourite mammal. Write all the nouns and adjectives you would use to describe your chosen mammal.
- Write about a strange mixed-up mammal. For example, maybe a mixture of a kangaroo and a dolphin. Write about its adventures and what it would do during a normal day.

Sheet B

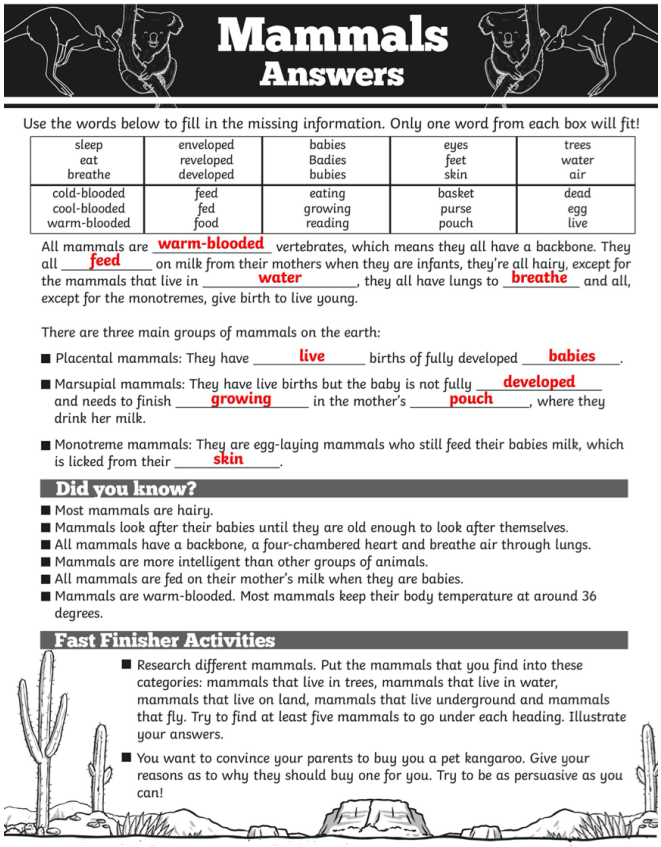

**Mammals**
**Answers**

Use the words below to fill in the missing information. Only one word from each box will fit!

| | | | | |
|---|---|---|---|---|
| sleep<br>eat<br>breathe | enveloped<br>reveloped<br>developed | babies<br>Badies<br>bubies | eyes<br>feet<br>skin | trees<br>water<br>air |
| cold-blooded<br>cool-blooded<br>warm-blooded | feed<br>fed<br>food | eating<br>growing<br>reading | basket<br>purse<br>pouch | dead<br>egg<br>live |

All mammals are **warm-blooded** vertebrates, which means they all have a backbone. They all **feed** on milk from their mothers when they are infants, they're all hairy, except for the mammals that live in **water**, they all have lungs to **breathe** and all, except for the monotremes, give birth to live young.

There are three main groups of mammals on the earth:

- Placental mammals: They have **live** births of fully developed **babies**.
- Marsupial mammals: They have live births but the baby is not fully **developed** and needs to finish **growing** in the mother's **pouch**, where they drink her milk.
- Monotreme mammals: They are egg-laying mammals who still feed their babies milk, which is licked from their **skin**.

**Did you know?**

- Most mammals are hairy.
- Mammals look after their babies until they are old enough to look after themselves.
- All mammals have a backbone, a four-chambered heart and breathe air through lungs.
- Mammals are more intelligent than other groups of animals.
- All mammals are fed on their mother's milk when they are babies.
- Mammals are warm-blooded. Most mammals keep their body temperature at around 36 degrees.

**Fast Finisher Activities**

- Research different mammals. Put the mammals that you find into these categories: mammals that live in trees, mammals that live in water, mammals that live on land, mammals that live underground and mammals that fly. Try to find at least five mammals to go under each heading. Illustrate your answers.
- You want to convince your parents to buy you a pet kangaroo. Give your reasons as to why they should buy one for you. Try to be as persuasive as you can!

## Epic Editing

### Sheet A

**Text 15 – More Screen Time**

My family has **rules** about how much time we can spend on our devices. I think children should get more screen time. The home would be more peaceful **because** everyone would be busy doing **their** own thing. Don't you agree?

### Sheet B

**Text 15 – Owning a Pet**

There are so many advantages to owning a pet.

Owning a pet **teaches** children to be more **responsible**. All pets need to be fed. Many pets need to be bathed and groomed. Some need regular exercise.

Sometimes it can be hard for **families** to find a **common** hobby or an activity that **they** can do together. Caring for a pet can bring families **closer** together.

Pets bring joy **and** laughter into **people's** lives.